Division

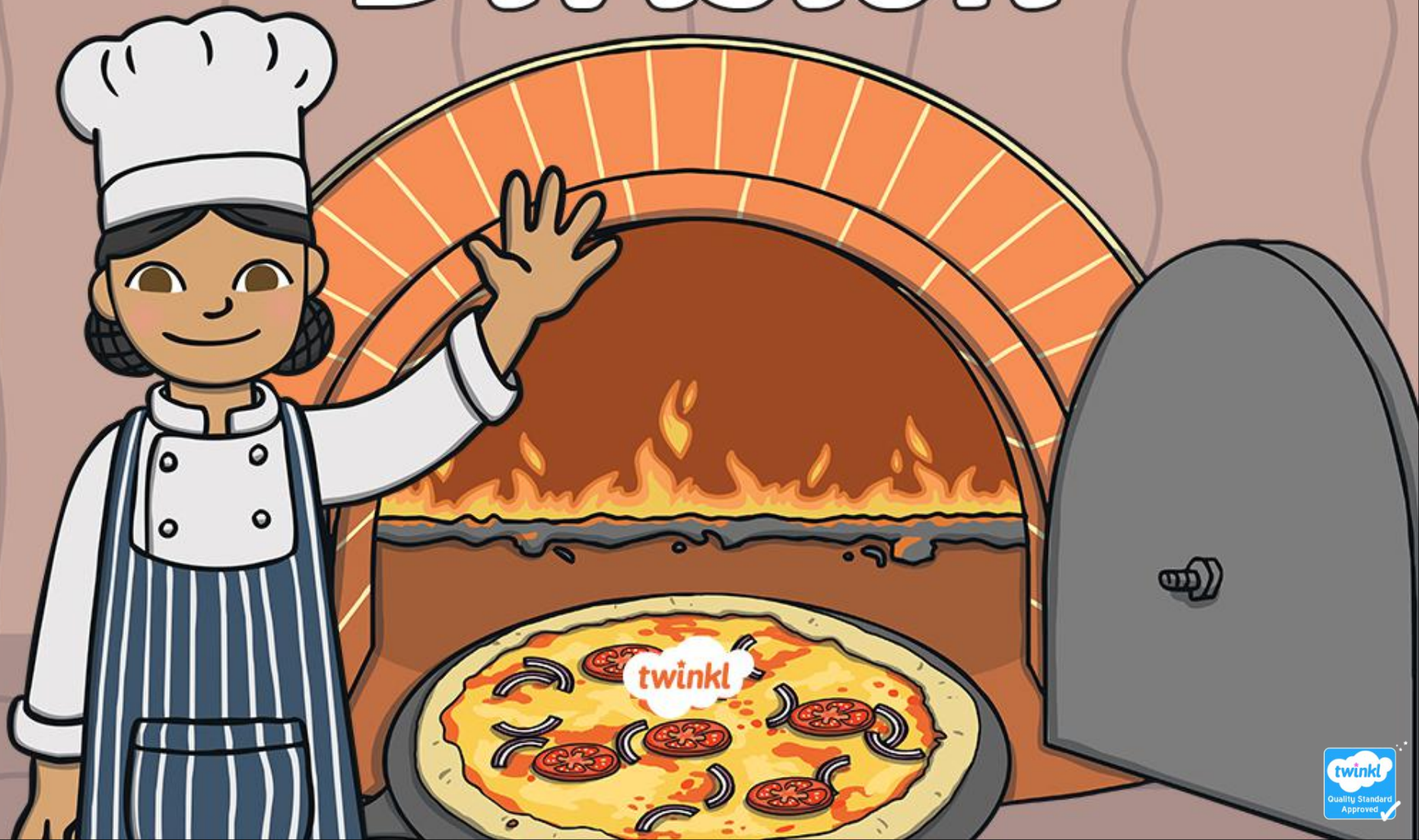

twinkl
Quality Standard
Approved

Division

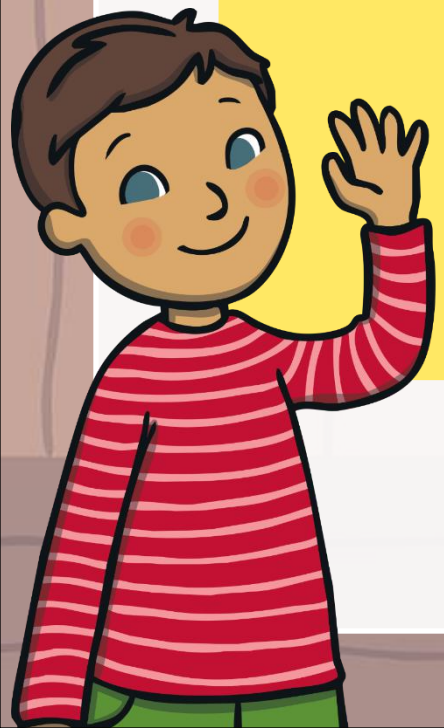

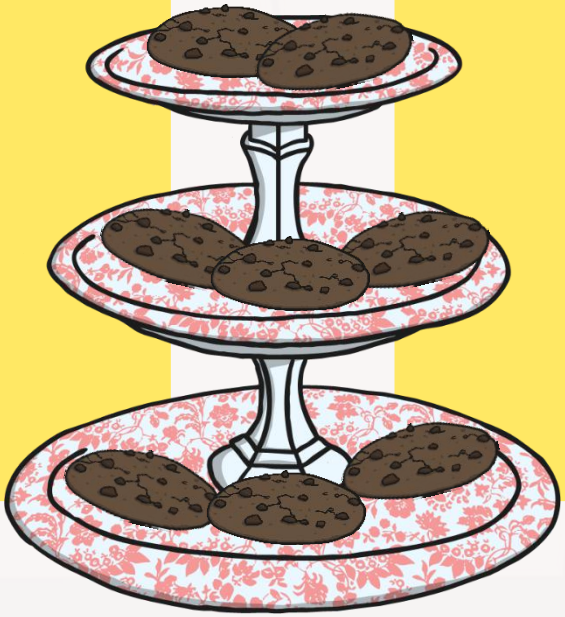

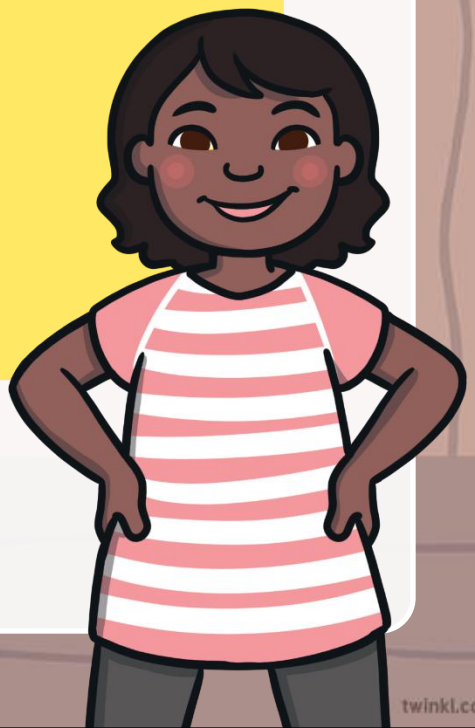

Share the cookies equally between the children.

?

How many cookies do Bobby and Serena get each?

Bobby

Serena

twinkl.com

Division

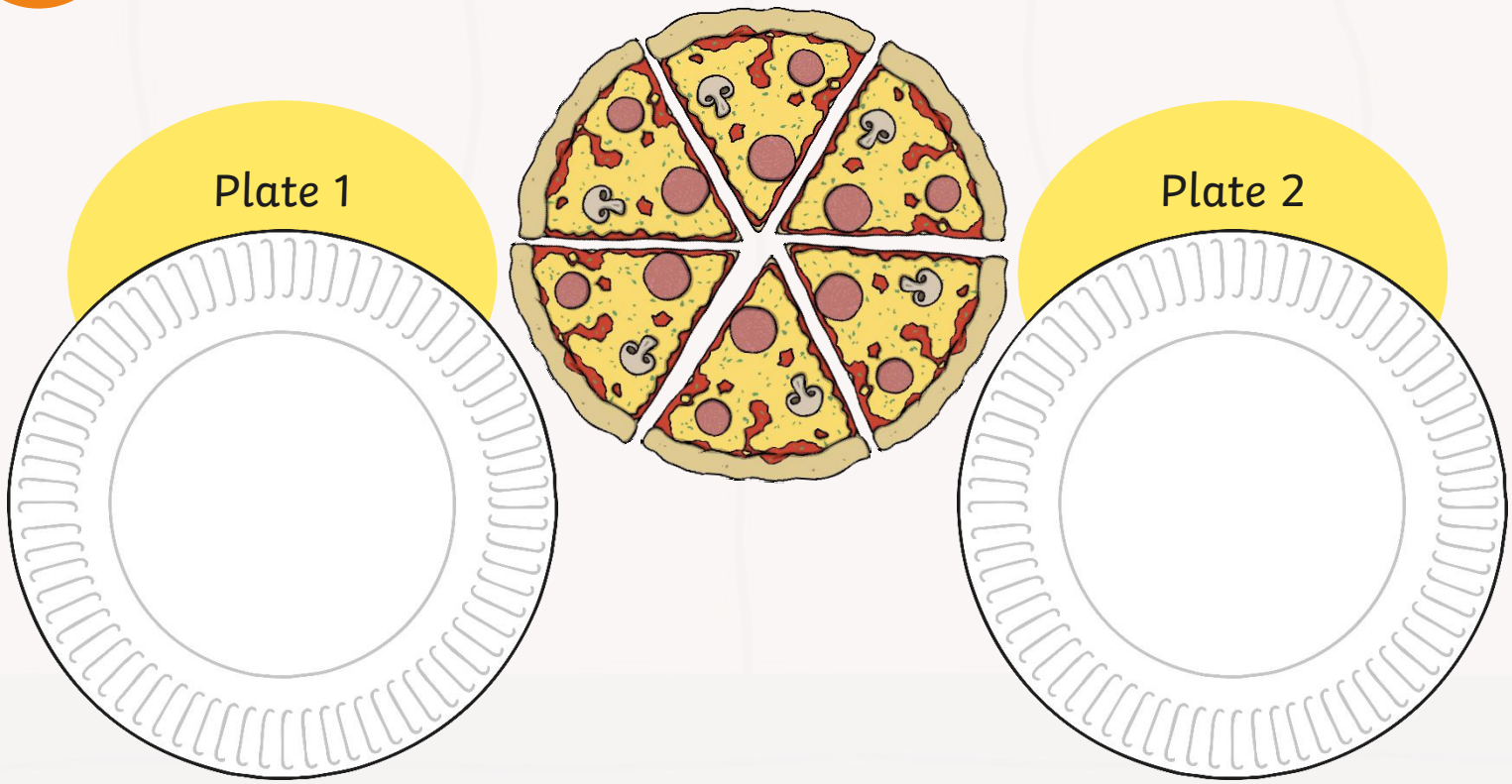

Share the slices of pizza equally between the plates.

?

How many slices of pizza per plate?

twinkl.com

Division

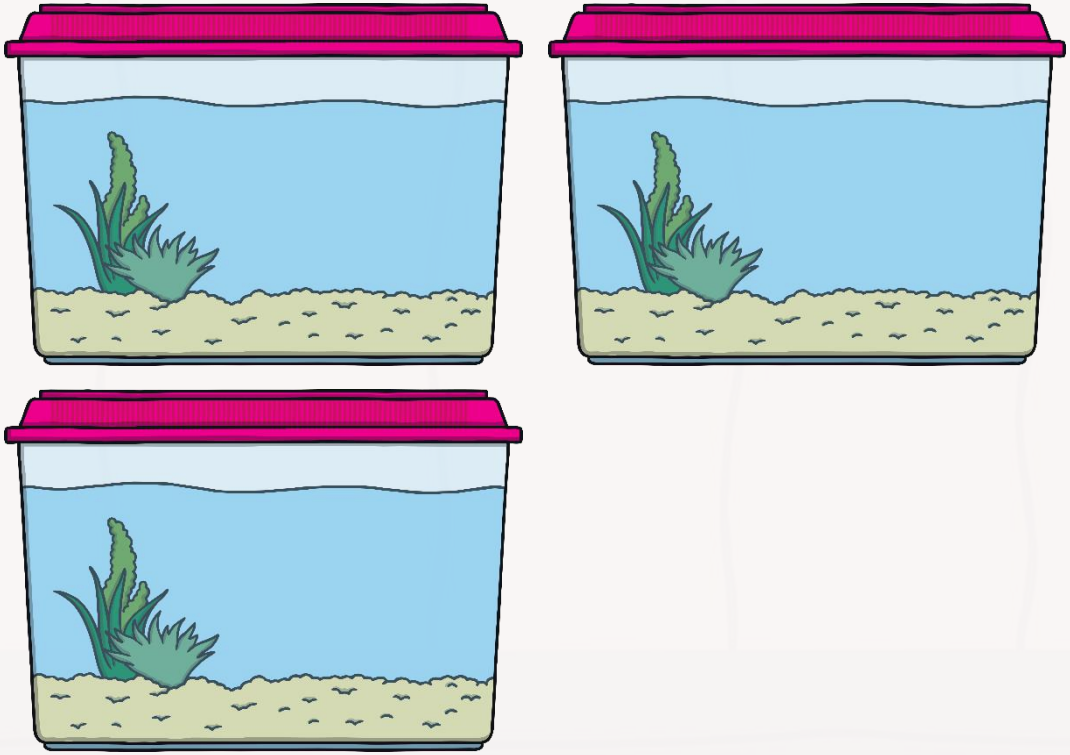

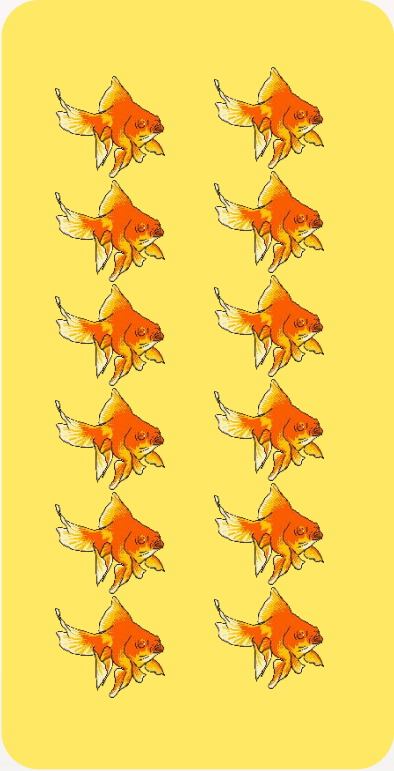

Share the fish equally between the tanks.

?

How many fish per tank?

twinkl.com

Division

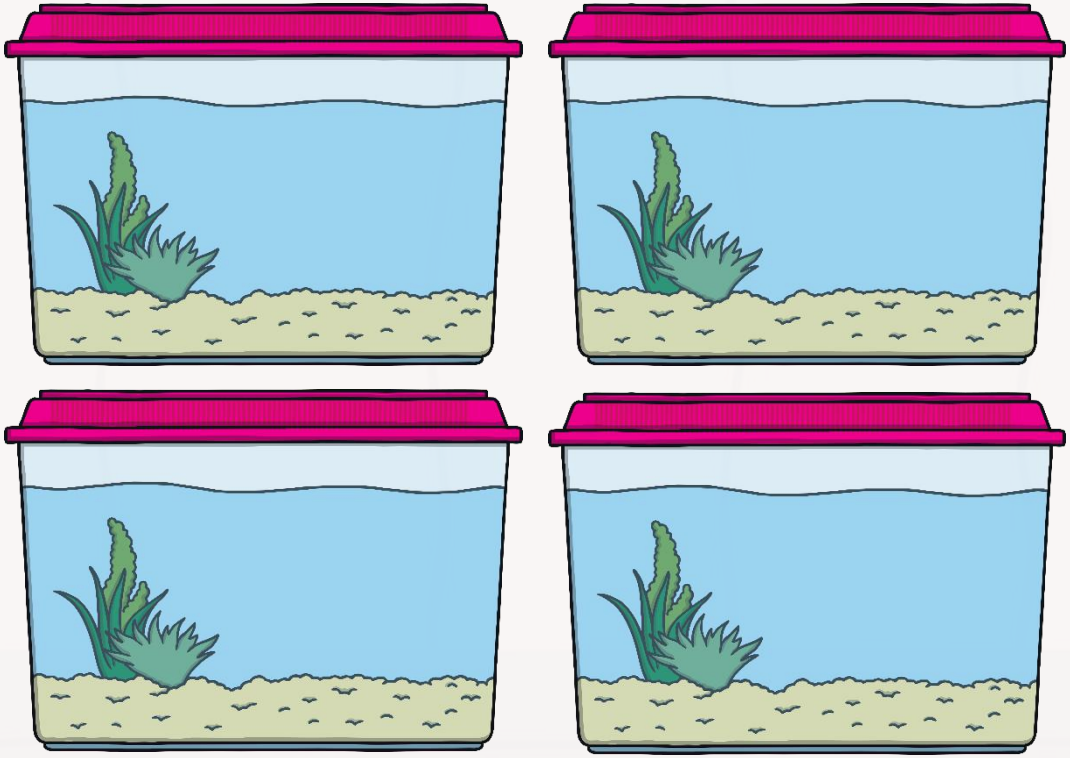

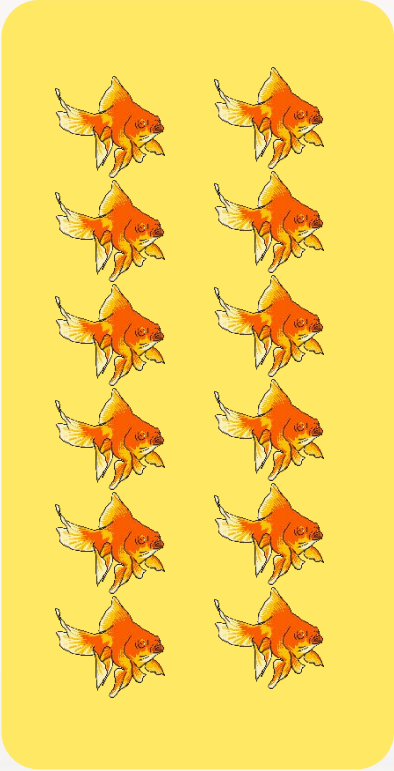

Share the fish equally between the tanks.

?

How many fish per tank now?

twinkl.com

Division

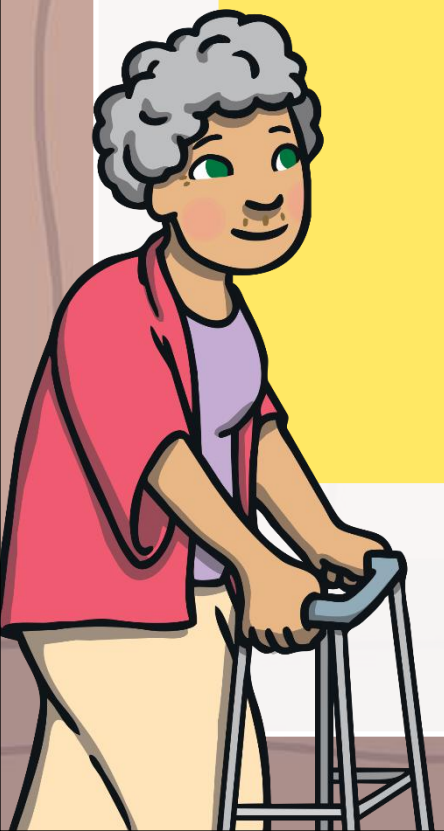

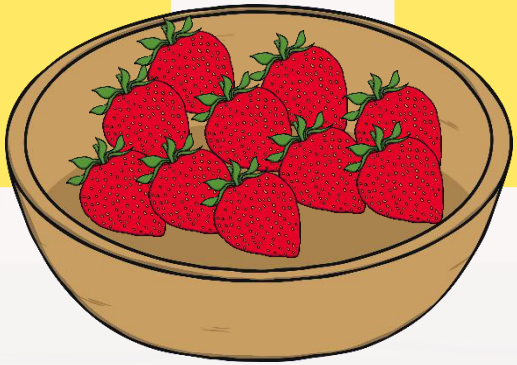

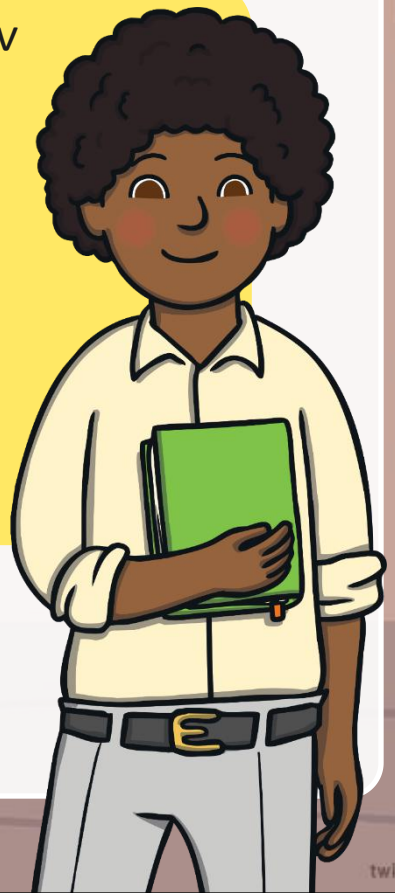

Share the strawberries equally between Anne and Sanjeev.

?

How many strawberries per person?

Anne

Sanjeev

twinkl.com

Division

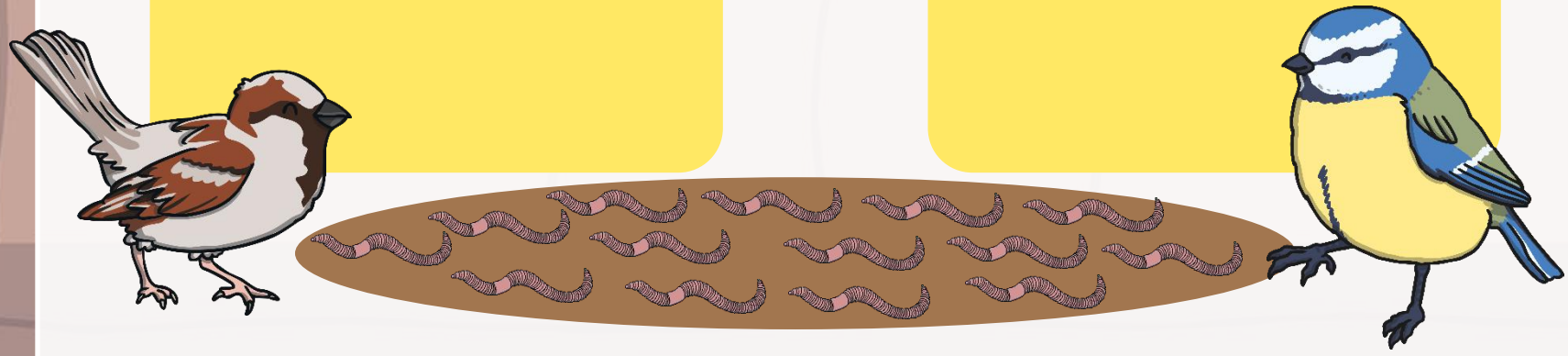

Share the worms between the birds.

?

How many worms does each bird get?

Bird 1

Bird 2

twinkl.com

Division

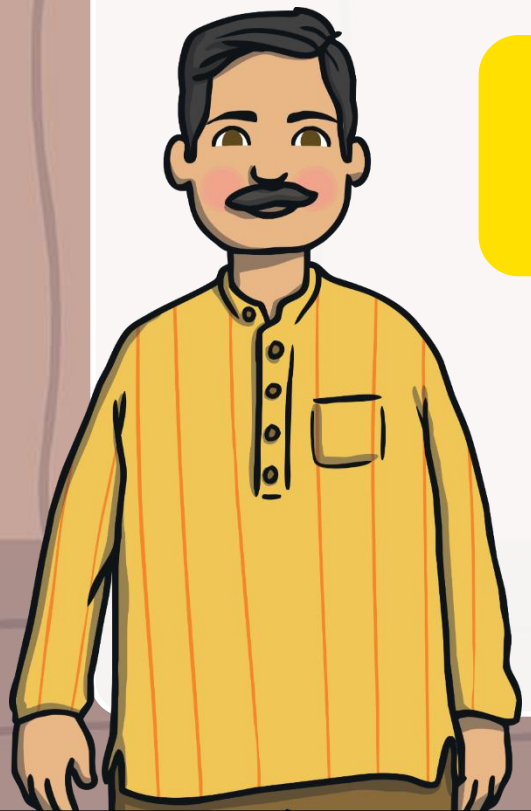

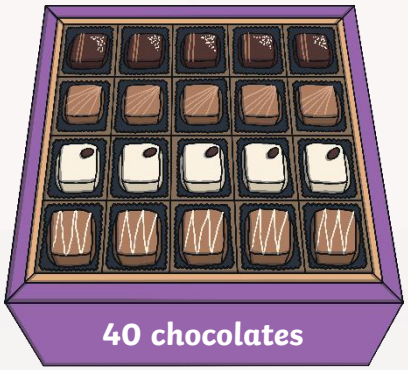

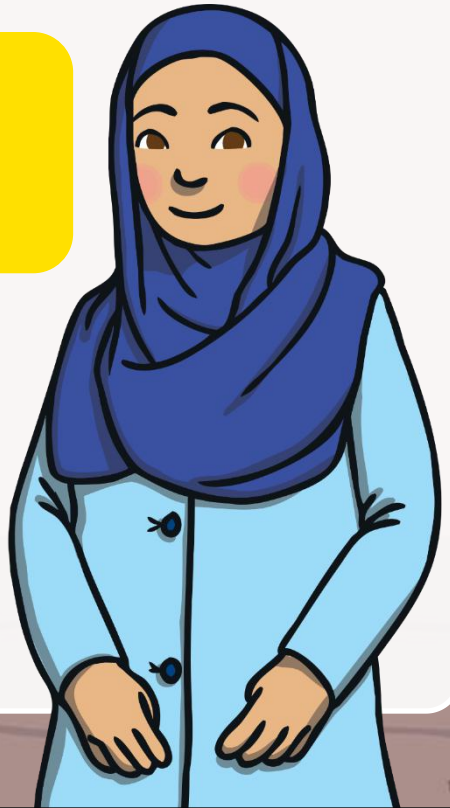

There are 40 chocolates in the box.

? How many chocolates would Mr and Mrs Gadhi each get if they are shared out equally?

Can you write the calculation?

÷

=

twinkl.com

Sharing Equally

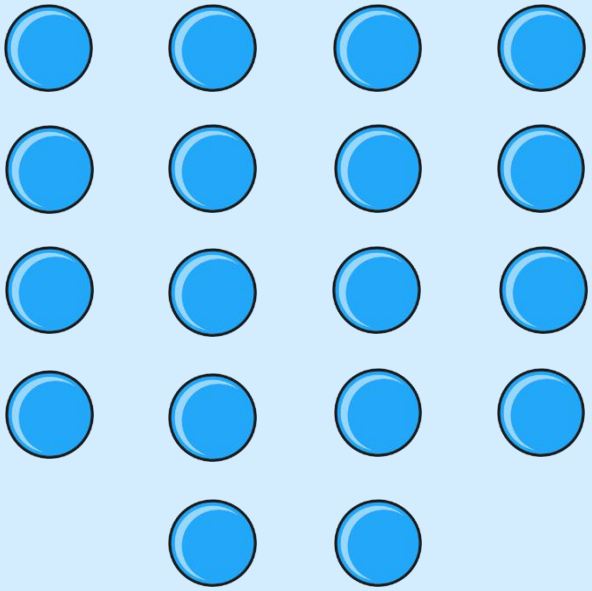

Share the counters equally into two groups.

twinkl.com

Sharing Equally

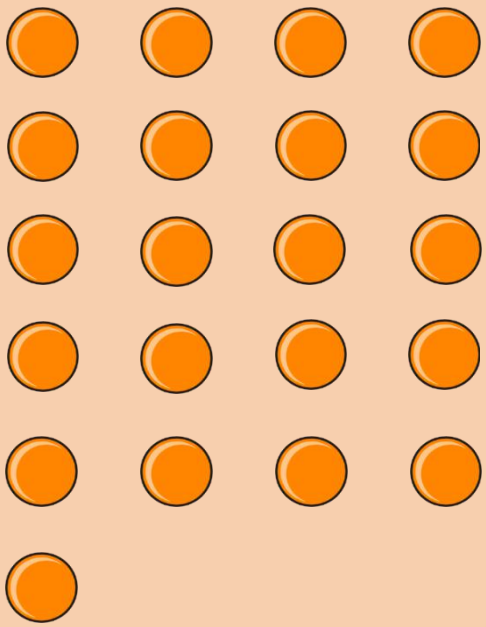

Share the counters equally into three groups.

÷ =

twinkl.com

Sharing Equally

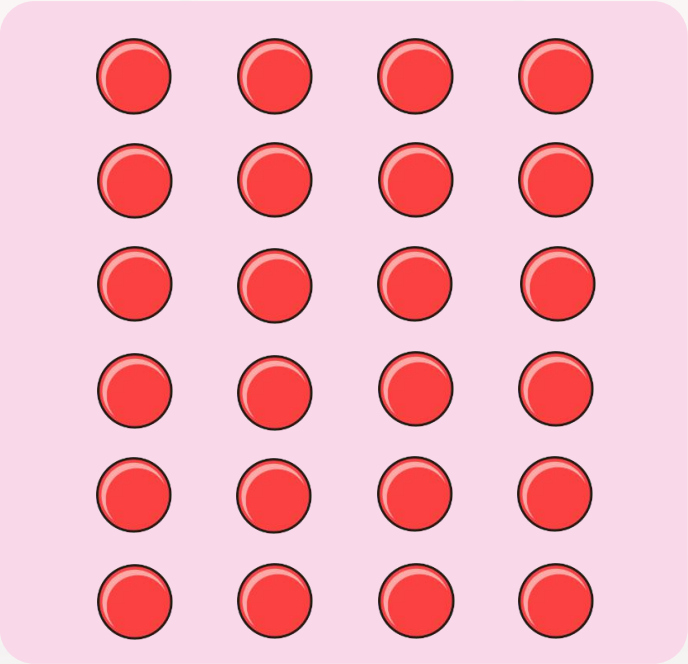

Share the counters equally into four groups.

÷ =

twinkl.com

Sharing Equally

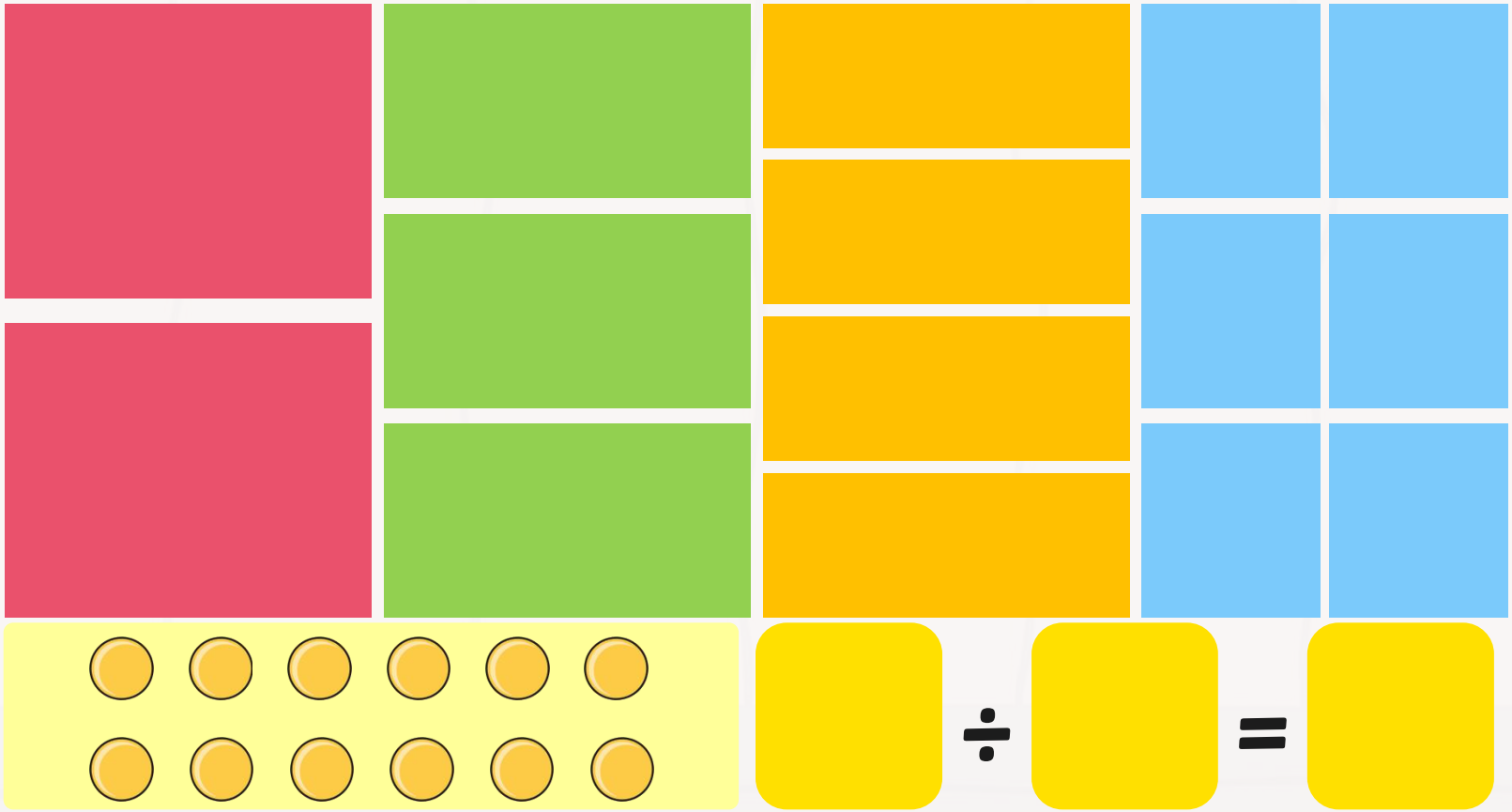

Share 12 counters into equal amounts.

2 Equal Amounts: **3 Equal Amounts:** **4 Equal Amounts:** **6 Equal Amounts:**

twinkl.com

Sharing Equally

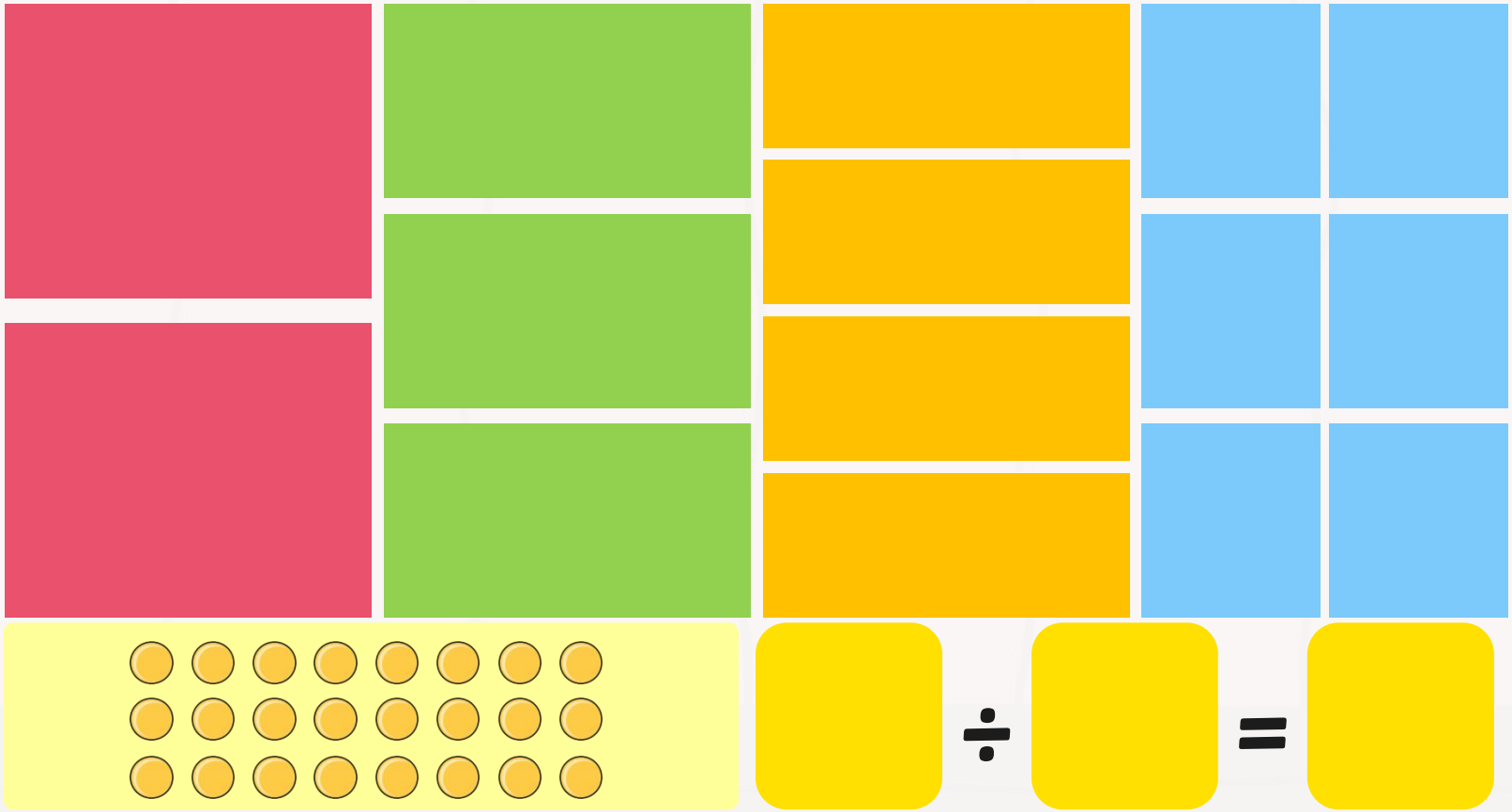

Share 24 counters into equal amounts.

2 Equal Amounts: **3 Equal Amounts:** **4 Equal Amounts:** **6 Equal Amounts:**

twinkl.com

Grouping for Division

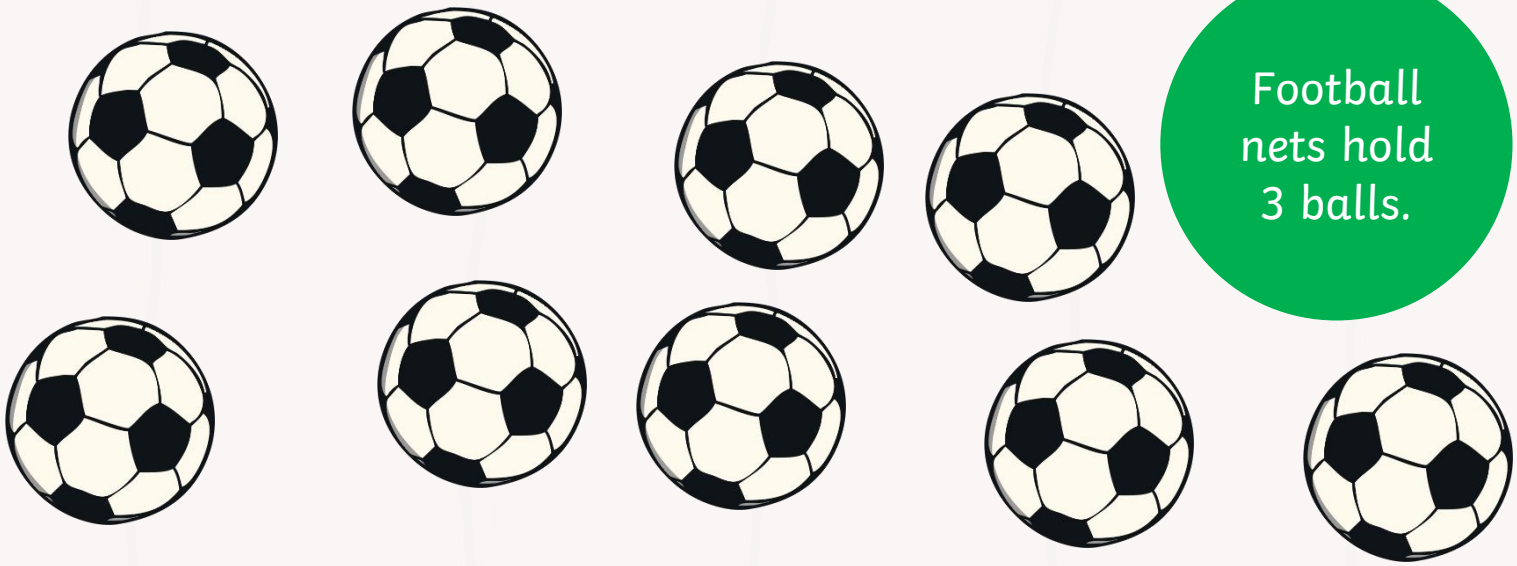

Group the balls in 3s to find out how many nets are needed.
(9 groups into 3s).

Football nets hold 3 balls.

☐ ÷ ☐ = ☐

twinkl.com

Grouping for Division

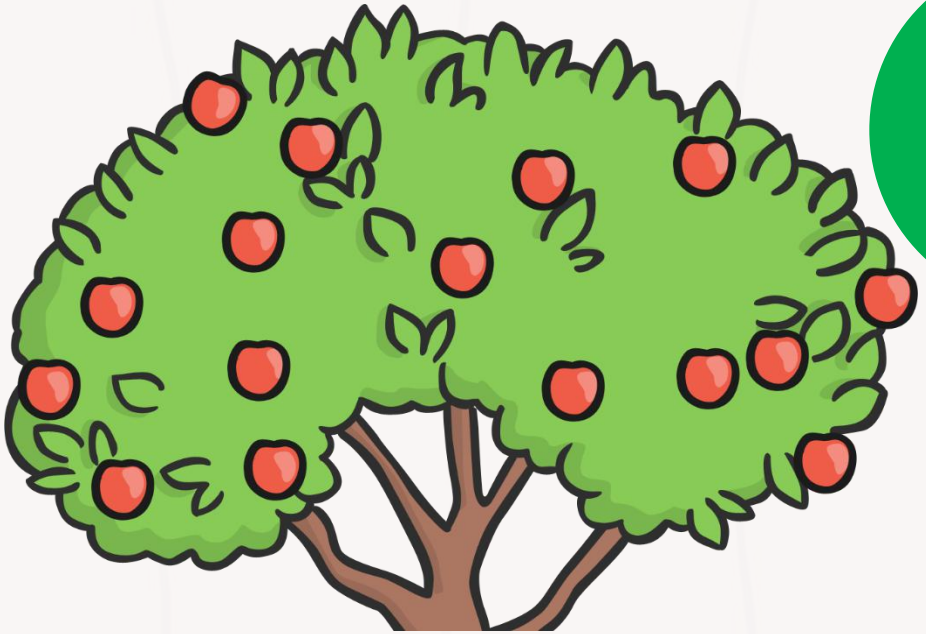

How many baskets can be filled using the apples from the tree?
(16 grouped into 4s).

Each basket can hold 4 apples.

☐ ÷ ☐ = ☐

twinkl.com

Grouping for Division

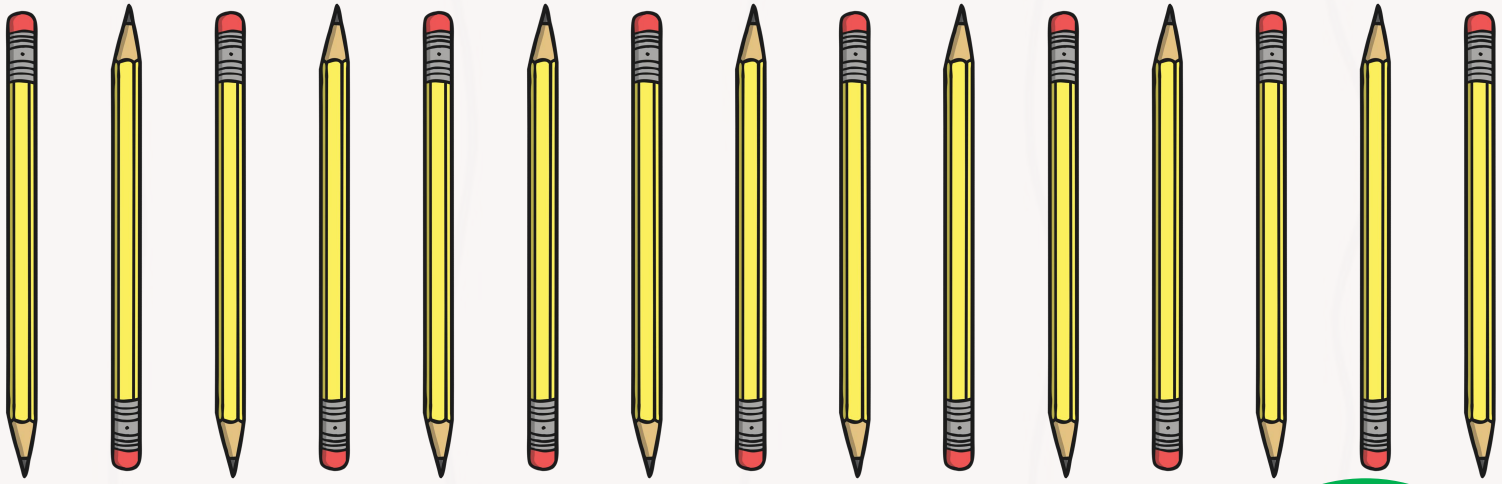

How many packs of pencils would these pencils fill?
(15 grouped into 5s).

Pencils are sold in packs of 5.

$\square \div \square = \square$

twinkl.com

Grouping for Division

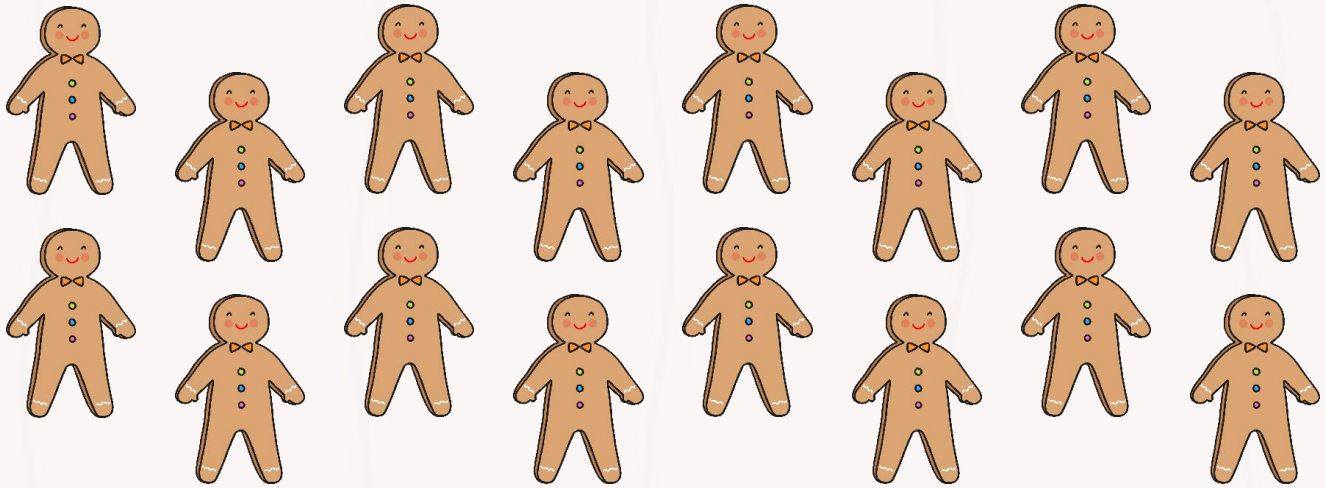

The bakery sells gingerbread people in packs of 2.

? How many packs can be made from these gingerbread people?

÷ =

twinkl.com

Grouping for Division

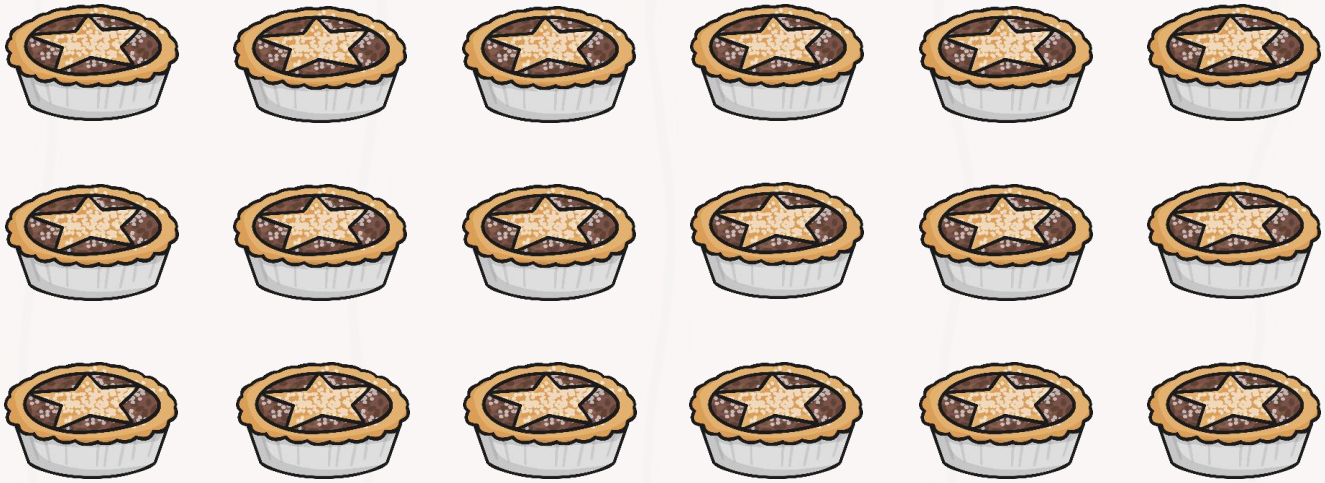

Mince pies are sold in boxes of 6.

?

How many boxes can be filled using these mince pies?

$\square \div \square = \square$

twinkl.com

Grouping for Division

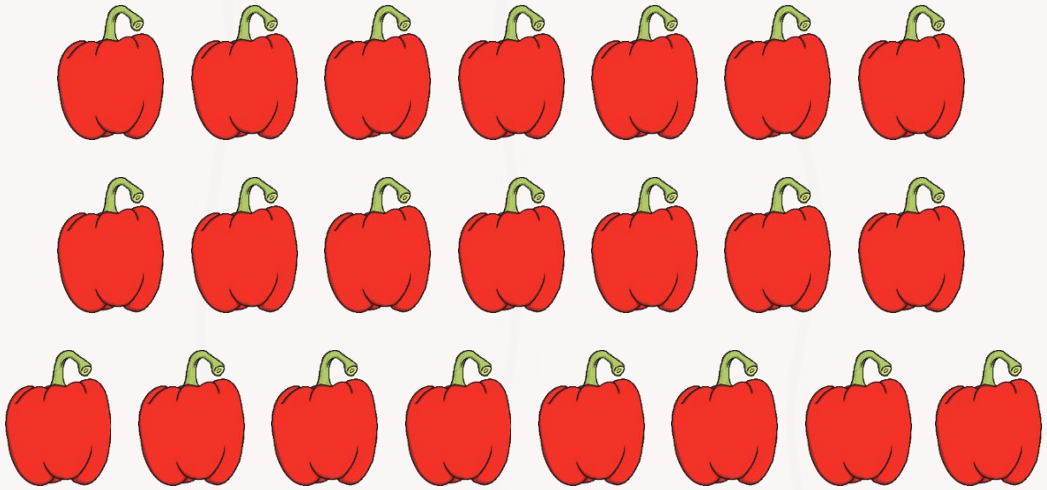

Peppers are sold in packs of 2.

?

How many packs can be filled using these peppers?

$\square \div \square = \square$

twinkl.com

Grouping for Division

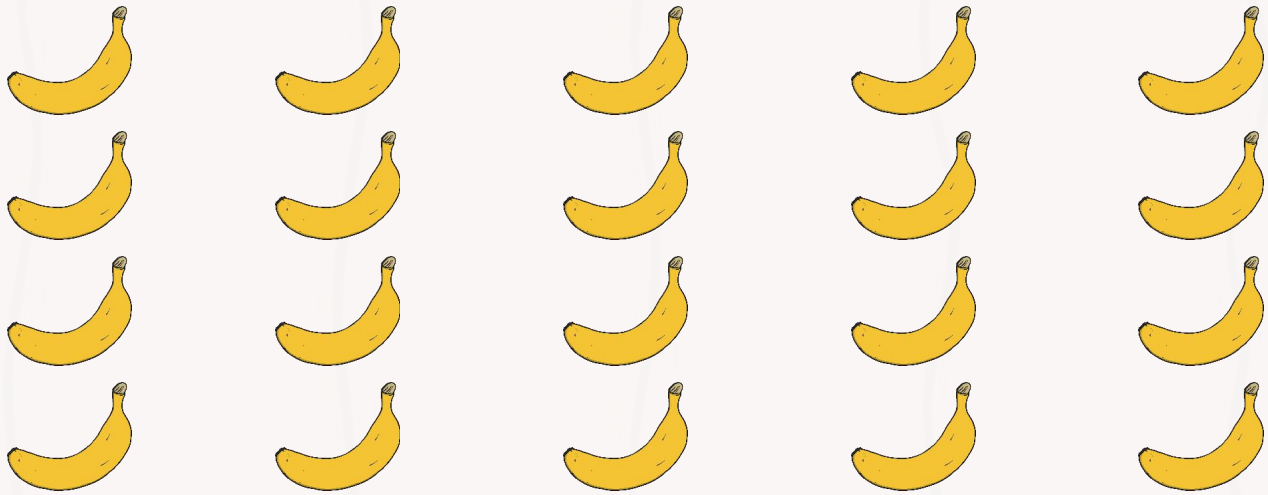

Bananas are sold in packs of 5.

?

How many packs can be filled using these bananas?

$\square \div \square = \square$

twinkl.com

Grouping for Division

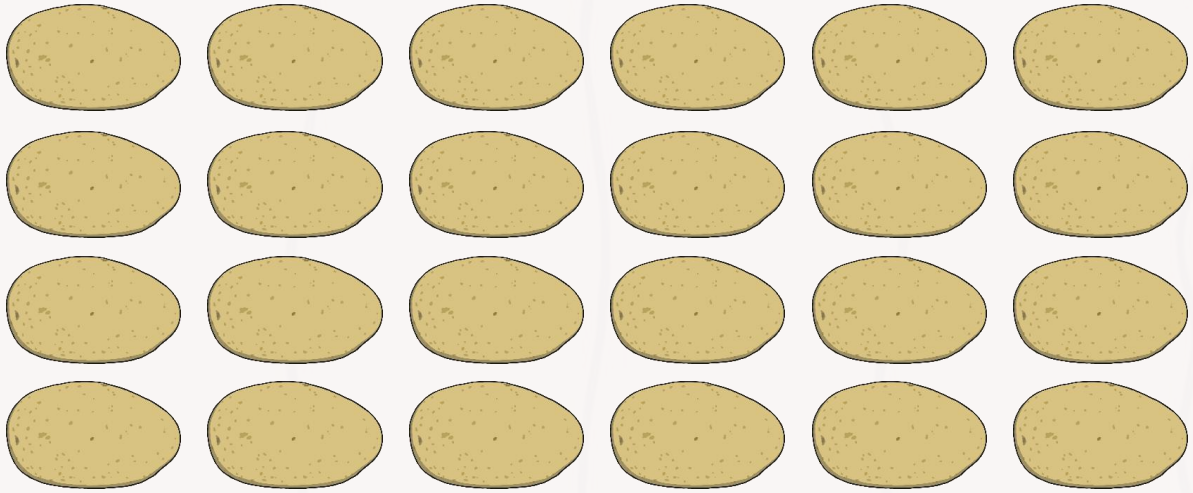

Potatoes are sold in sacks of 8.

?

How many sacks can we fill using these potatoes?

$\square \div \square = \square$

twinkl.com

Grouping for Division

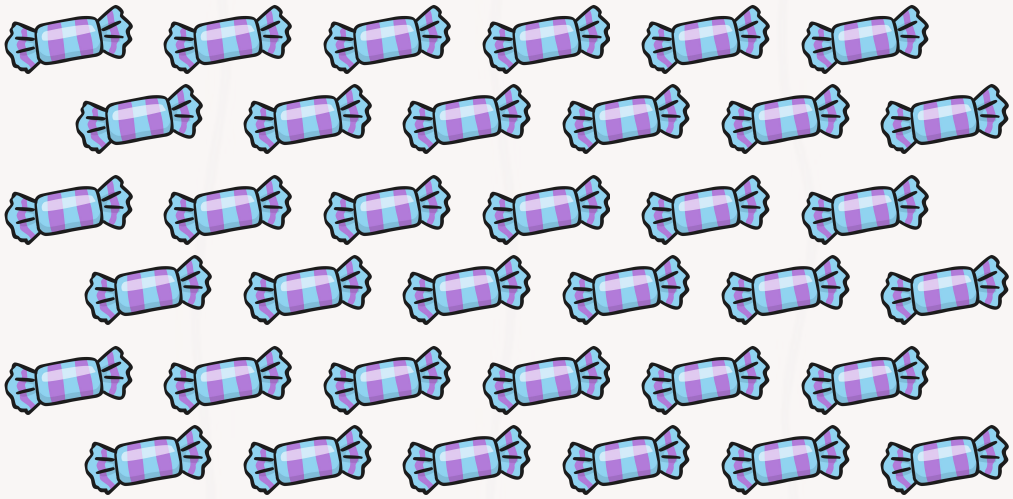

Sweets are sold in packs of 9.

?

How many packs can be filled using these sweets?

÷ =

twinkl.com

Grouping for Division

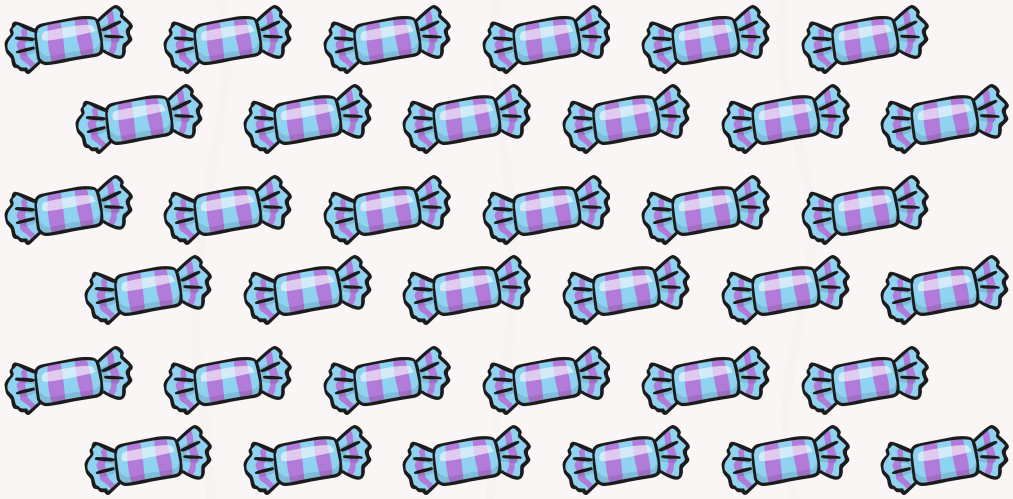

Sweets are sold in packs of 9.

?

How many packs can be filled using these sweets?

÷ =

twinkl.com

Grouping for Division

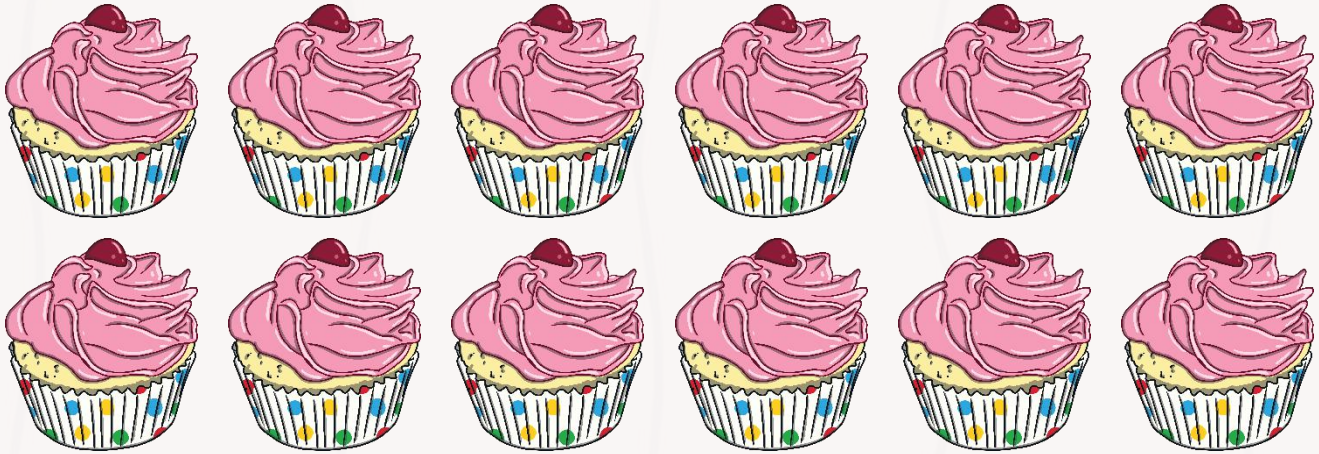

Circle in twos and count the groups.

How many buns?

How many groups?

$\square \div 2 = \square$

twinkl.com

Grouping for Division

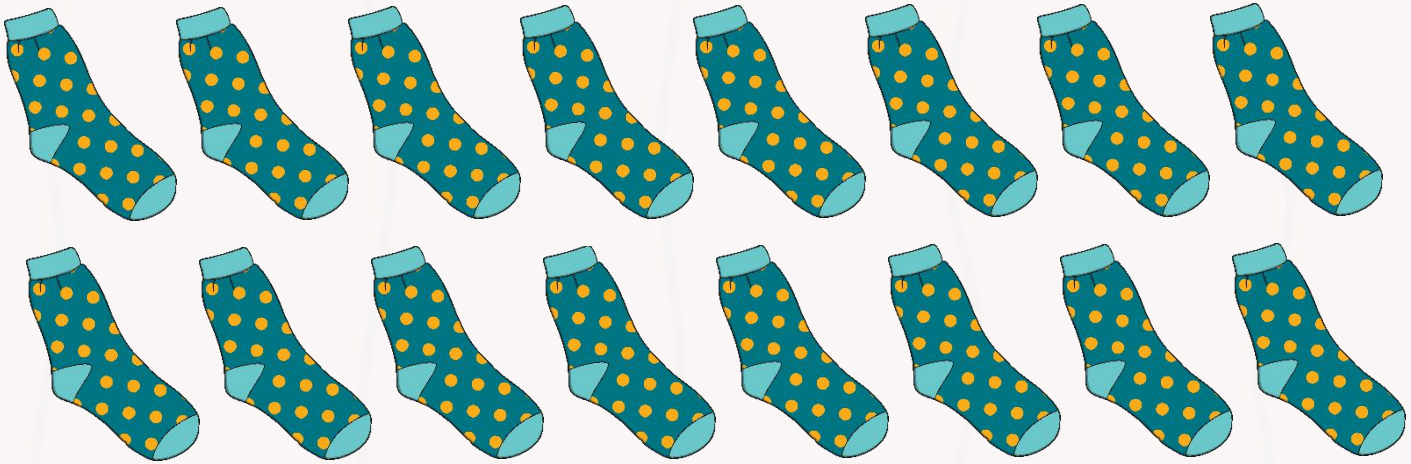

Circle in twos and count the groups.

How many socks?

How many groups?

$\square \div 2 = \square$

twinkl.com

Grouping for Division

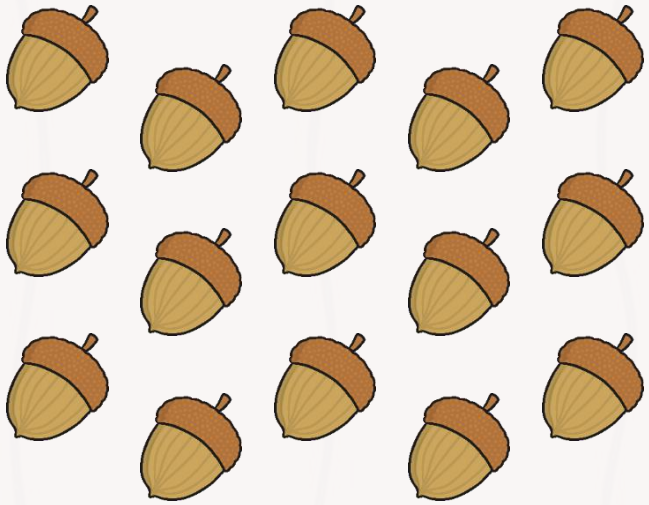

Circle in threes and count the groups.

How many acorns?

How many groups?

$$\square \div 3 = \square$$

twinkl.com

Grouping for Division

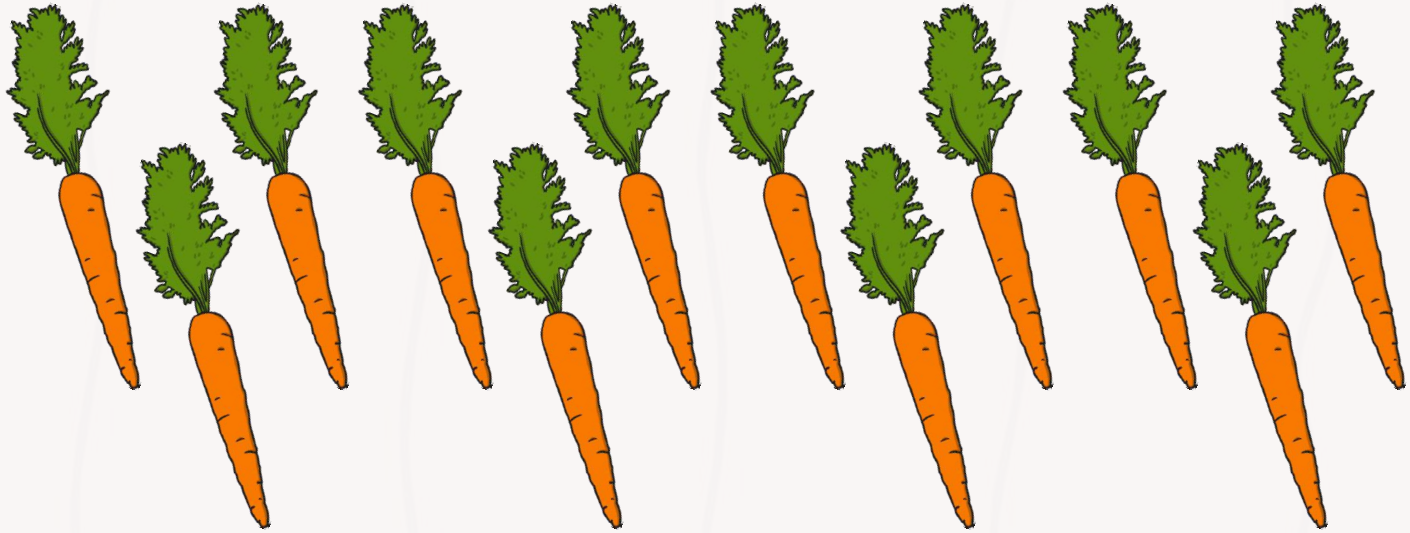

Circle in threes and count the groups.

How many acorns?

How many groups?

$\square \div 3 = \square$

twinkl.com

Grouping for Division

Mrs Robertson has 30 glue sticks.
She groups them into fives.

?

How many groups of glue sticks can be made?

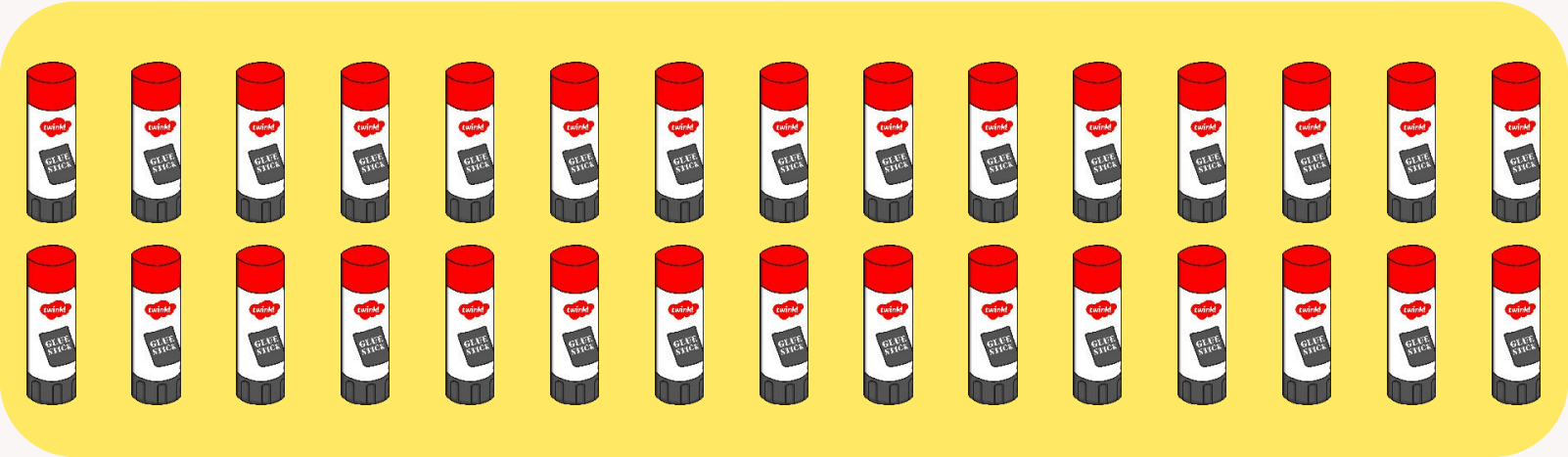

twinkl.com

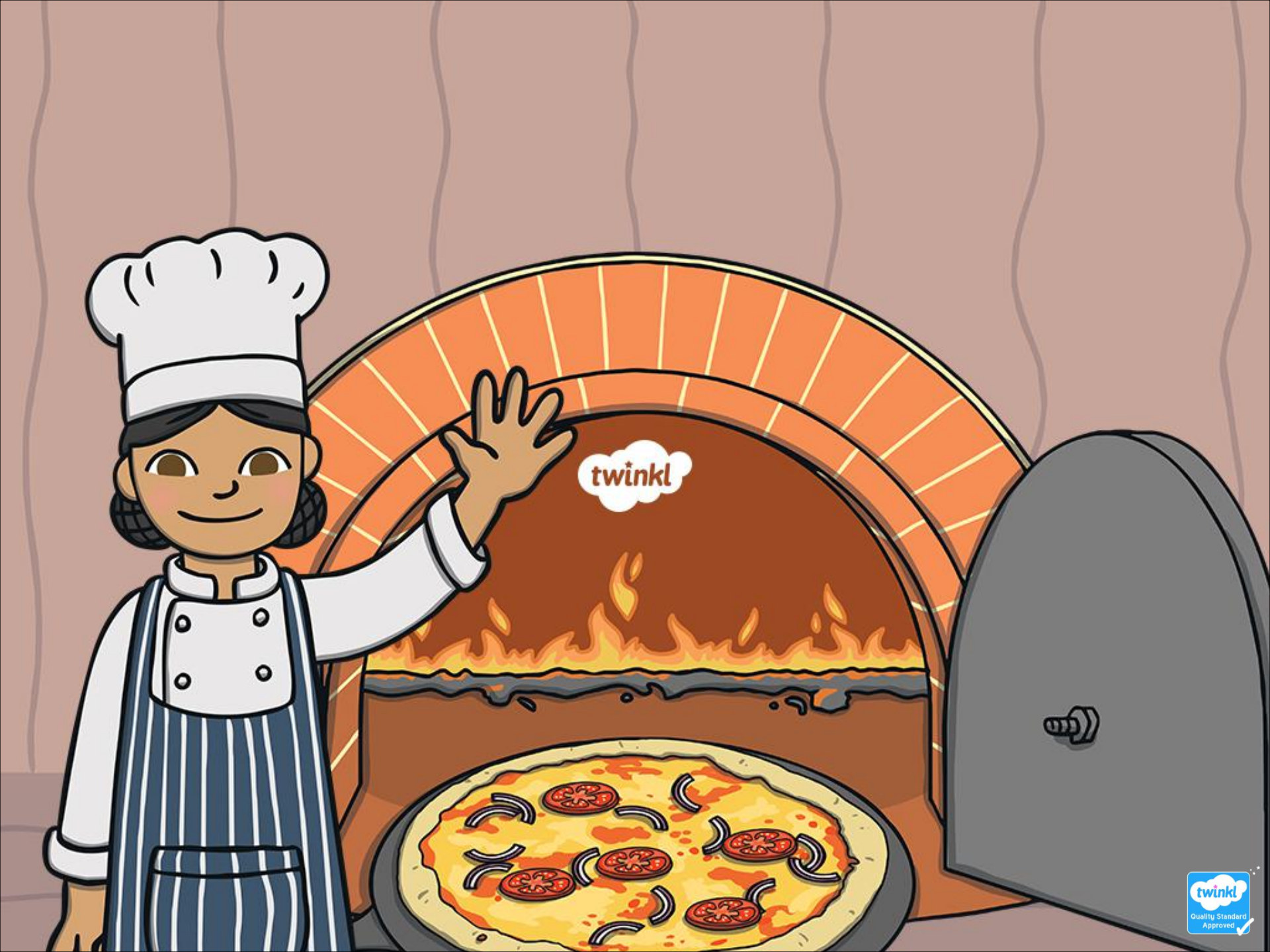
twinkl
twinkl
Quality Standard
Approved