Maths

Measurement

Rock around the Clock

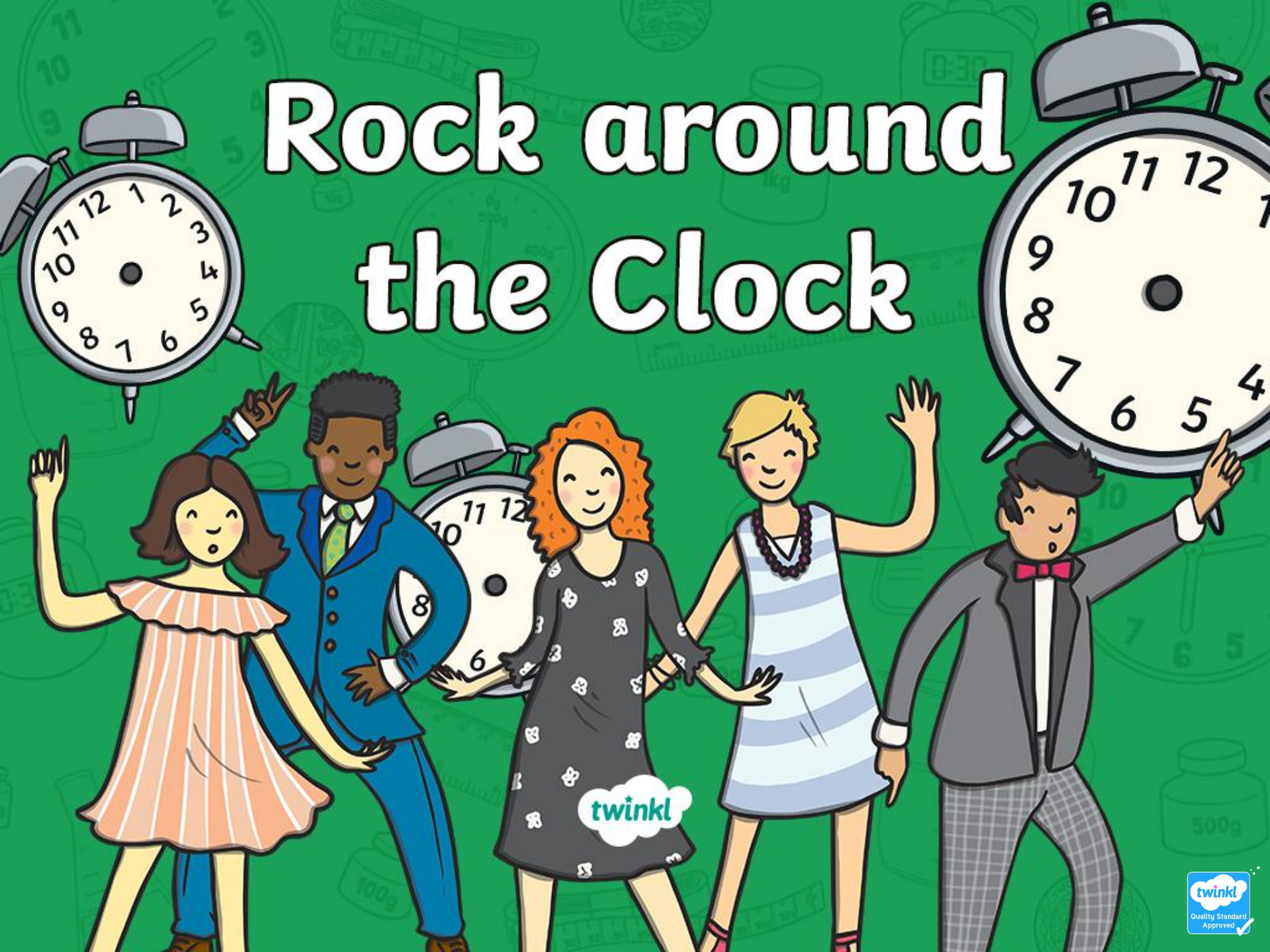

twinkl
Quality Standard Approved

Aim

- To tell and show the time to five minutes.

Success Criteria

- I can count clockwise in 5s to find ‘minutes past’.
- I can count anticlockwise in 5s to find ‘minutes to’.
- I can say how many minutes past or to the hour it is.
- I can use the minute hand to show five minute intervals.

twinkl.com

Hand Jive

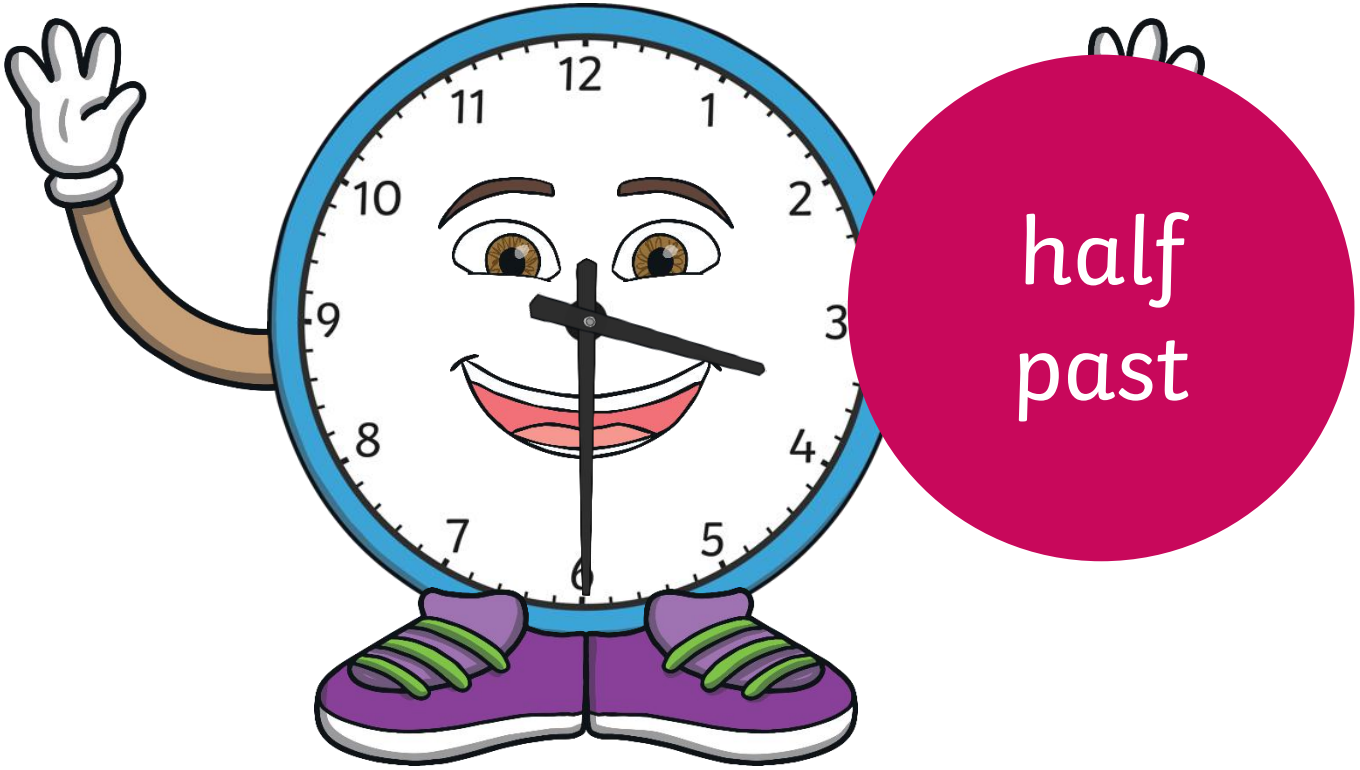

Meet the dancing clock!

Click the clock to spin a time and say whether it would be an o'clock, half past, quarter past or quarter to time.

twinkl.com

Hand Jive

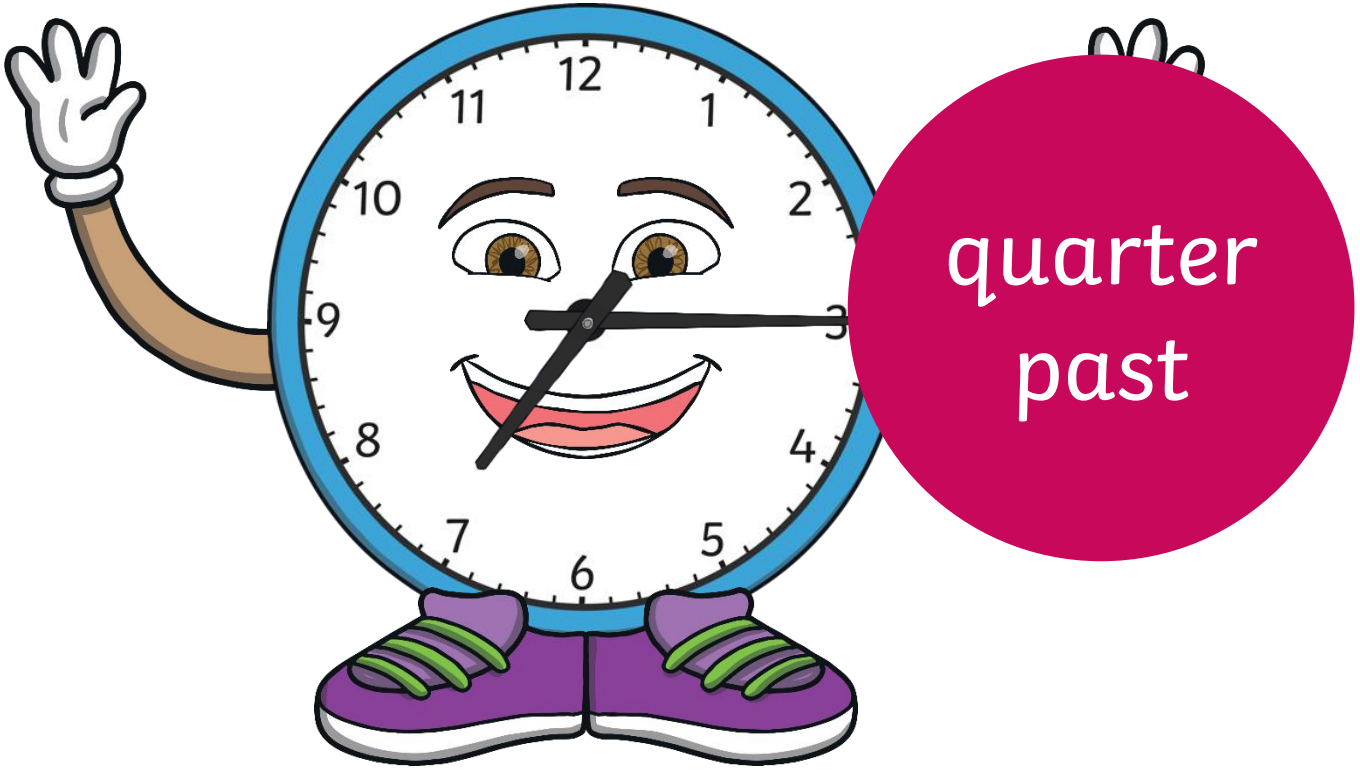

Meet the dancing clock!

Click the clock to spin a time and say whether it would be an o'clock, half past, quarter past or quarter to time.

twinkl.com

Hand Jive

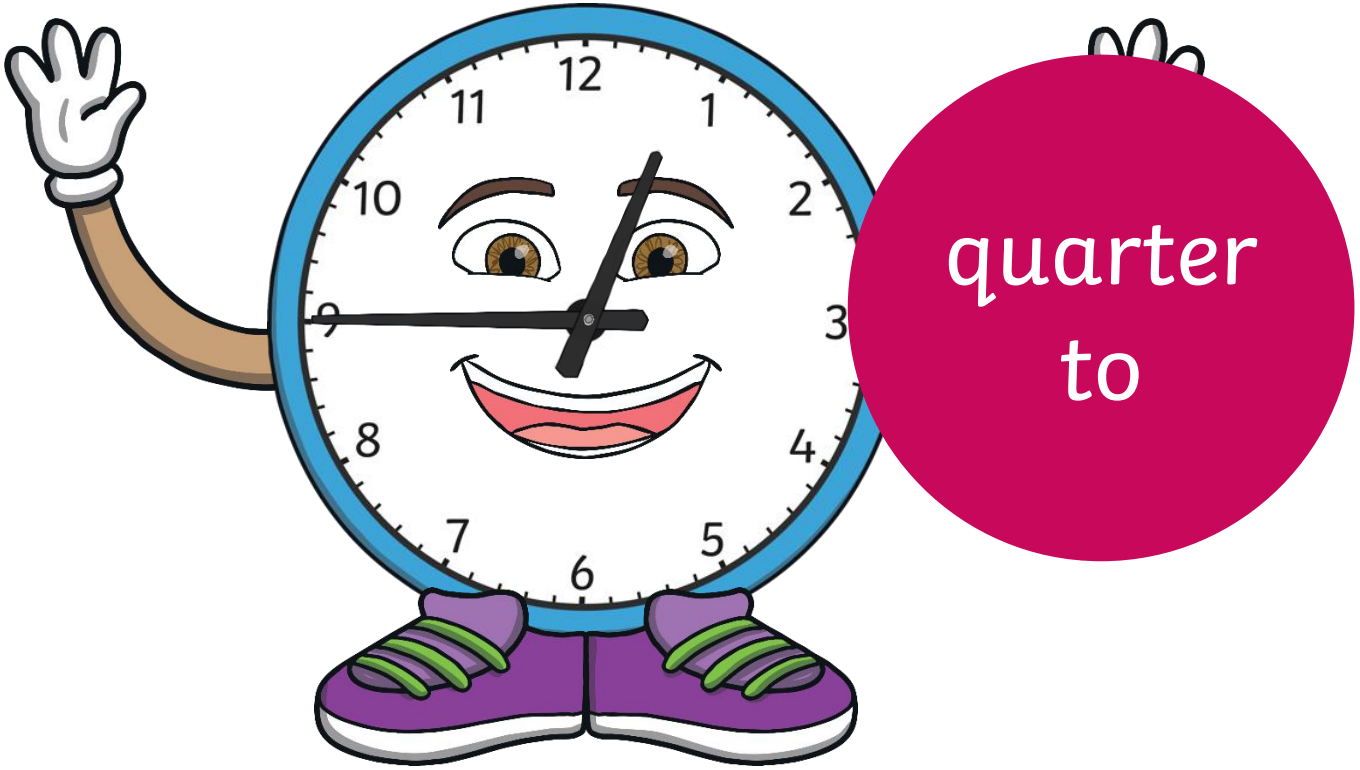

Meet the dancing clock!

Click the clock to spin a time and say whether it would be an o'clock, half past, quarter past or quarter to time.

twinkl.com

Hand Jive

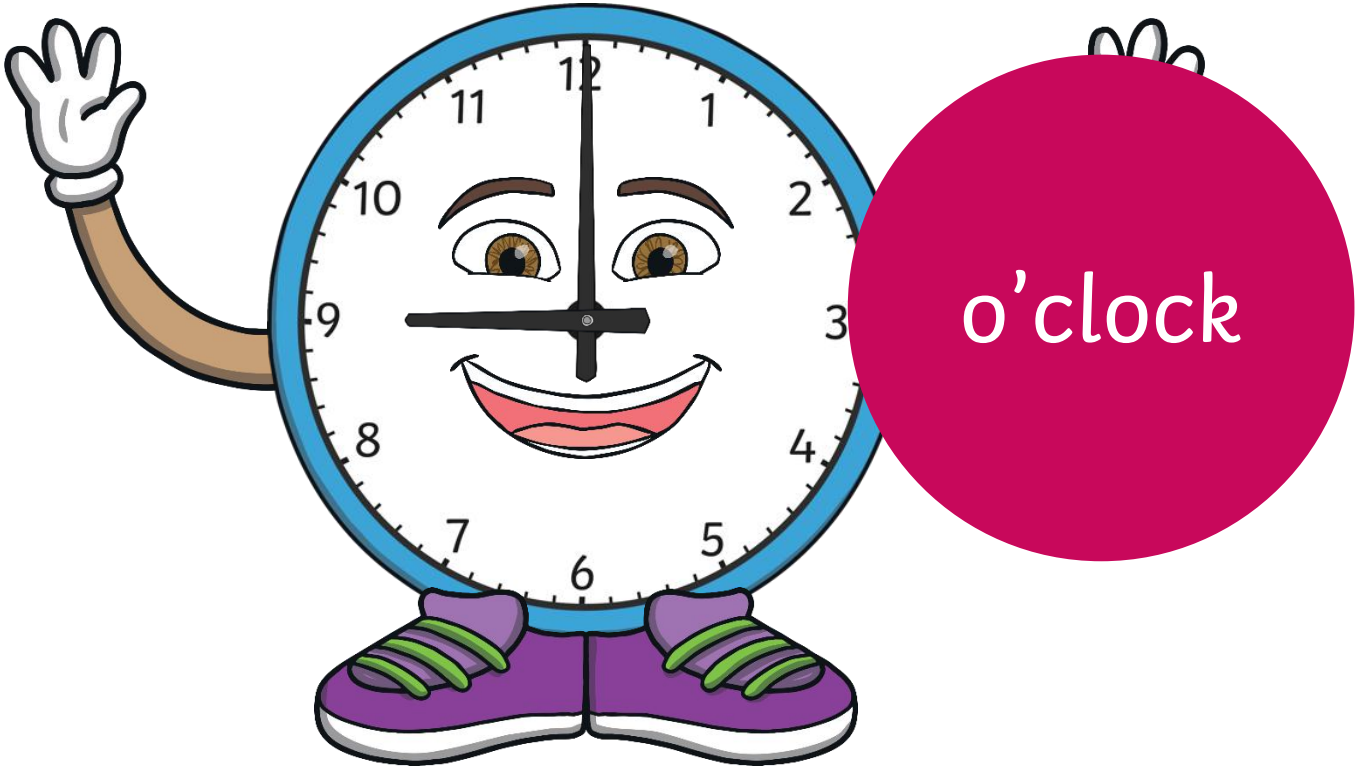

Meet the dancing clock!

Click the clock to spin a time and say whether it would be an o'clock, half past, quarter past or quarter to time.

twinkl.com

To and Past

Whole Class

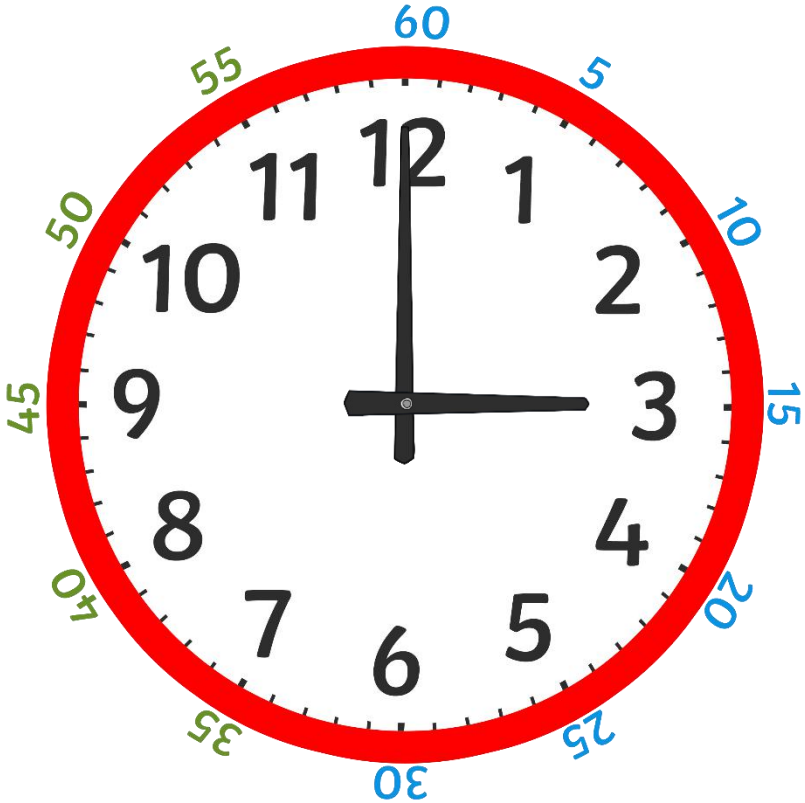

This clock shows the hours in black on the inside and the minutes in blue and green around the outside.

twinkl.com

To and Past

Whole Class

?

Can you see a pattern between the hours on the inside and the minutes on the outside?

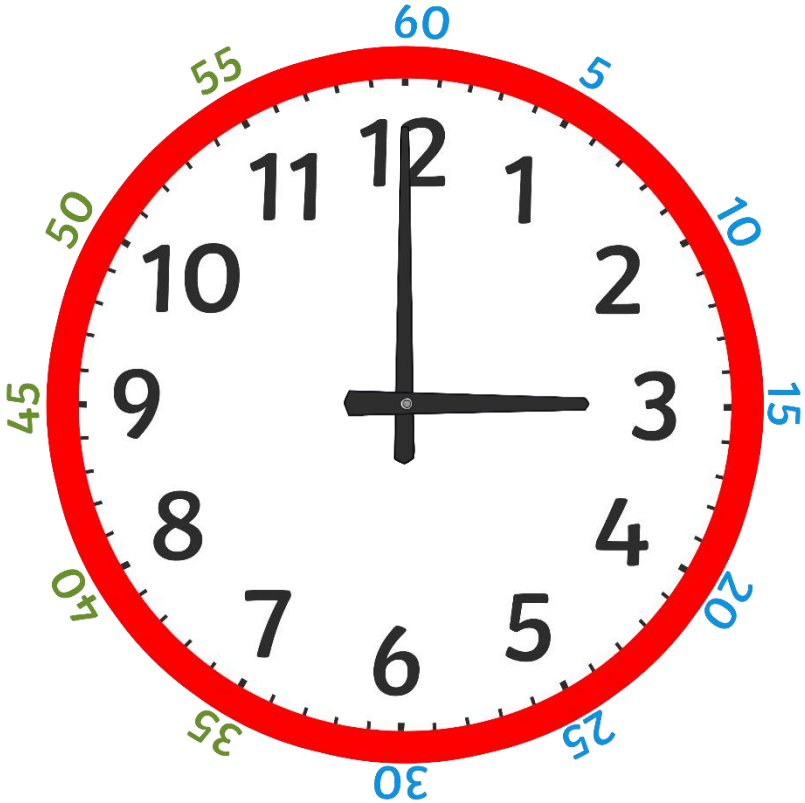

twinkl.com

To and Past

Whole Class

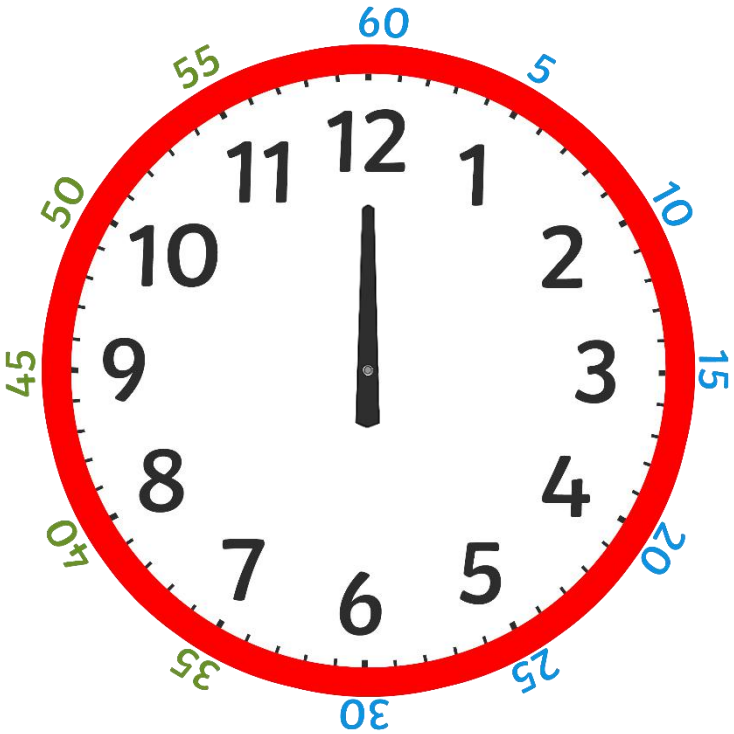

We read the time as minutes **past** or **to** the hour.

We can count **clockwise** around a clock to find how many minutes past the hour it is.

twinkl.com

To and Past

Whole Class

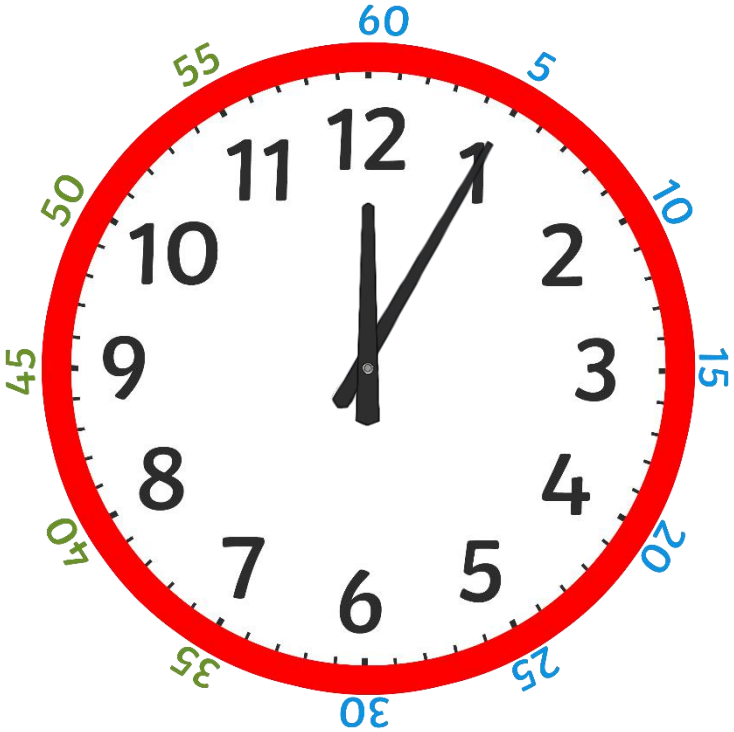

?

What time does the clock show?

five past 12

twinkl.com

To and Past

Whole Class

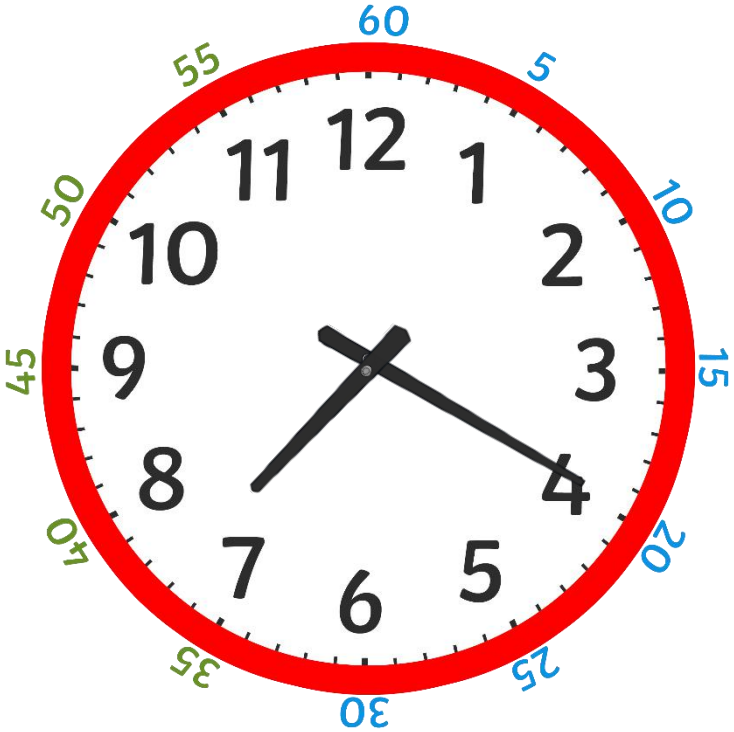

?

What time does the clock show?

twenty past 7

twinkl.com

To and Past

Whole Class

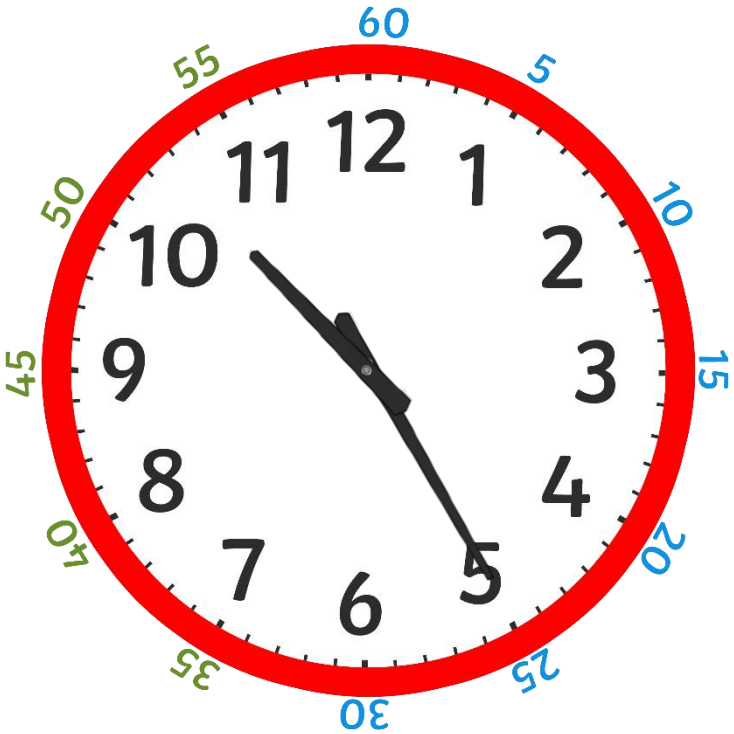

?

What time does the clock show?

twenty-five past 10

twinkl.com

To and Past

Whole Class

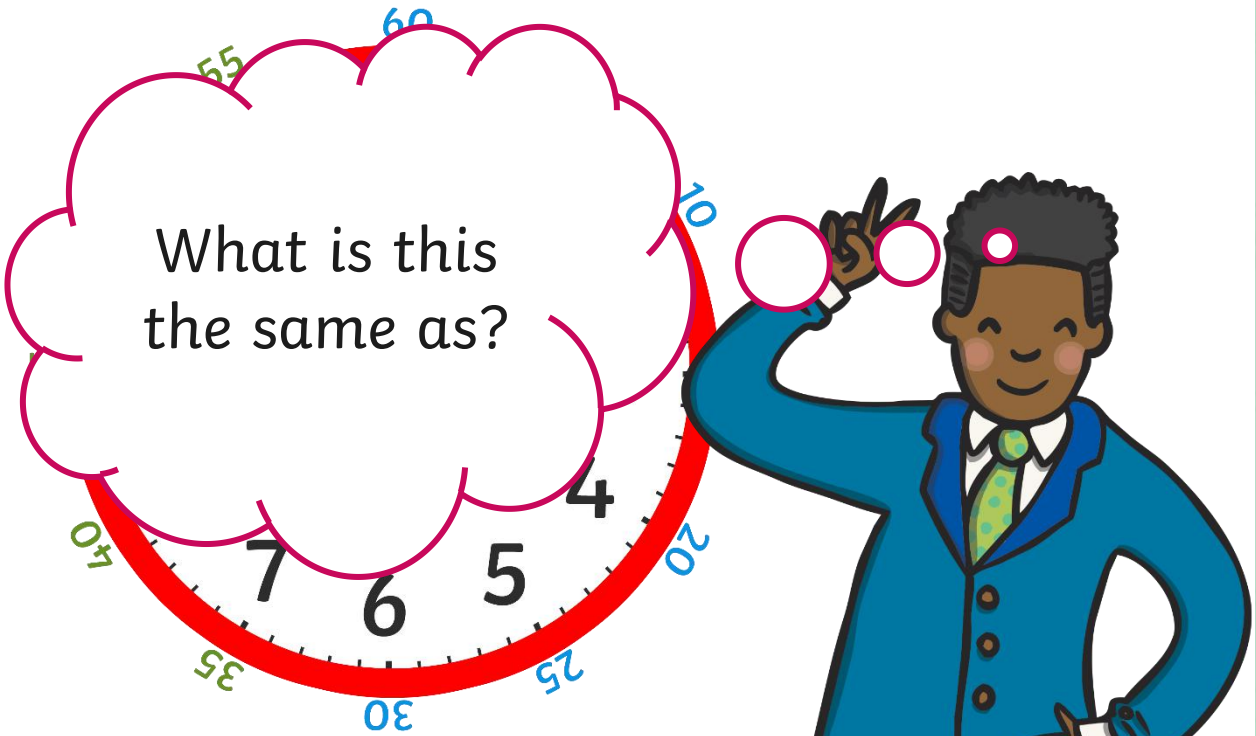

?

What time does the clock show?

15 minutes past 6

To and Past

Whole Class

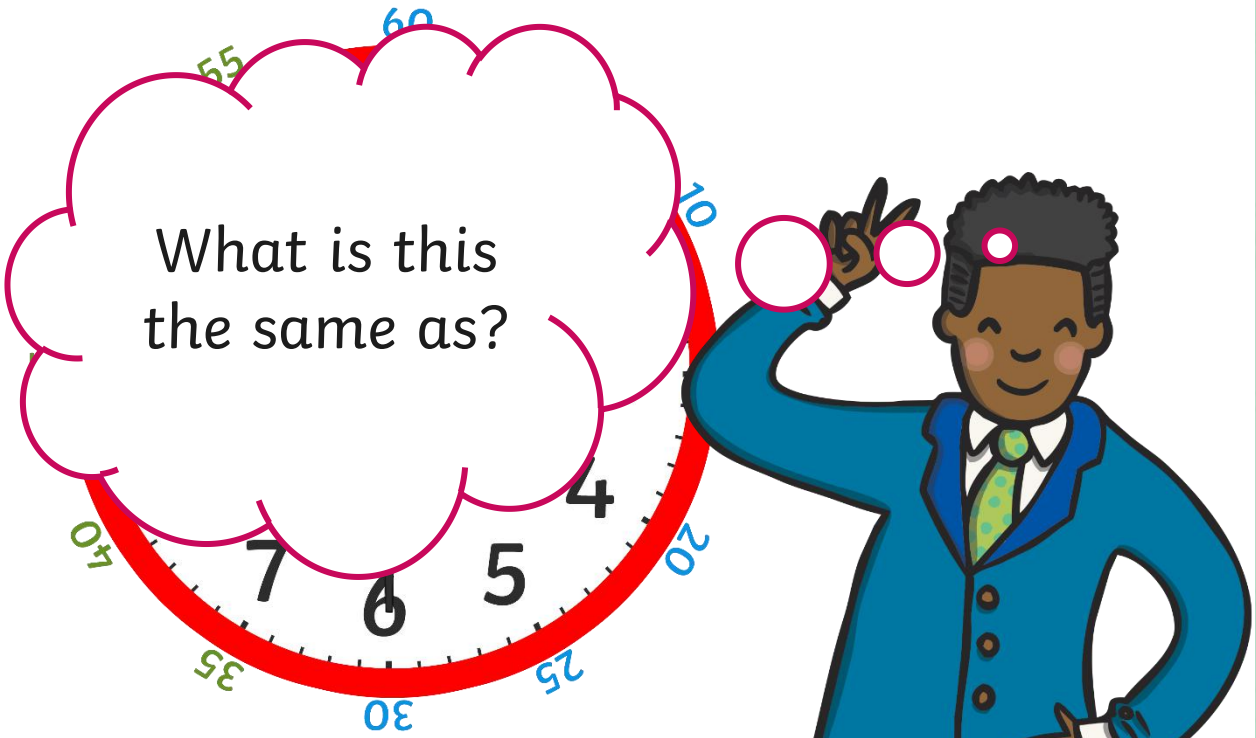

?

What time does the clock show?

half past 4

30 minutes past 4

twinkl.com

To and Past

Whole Class

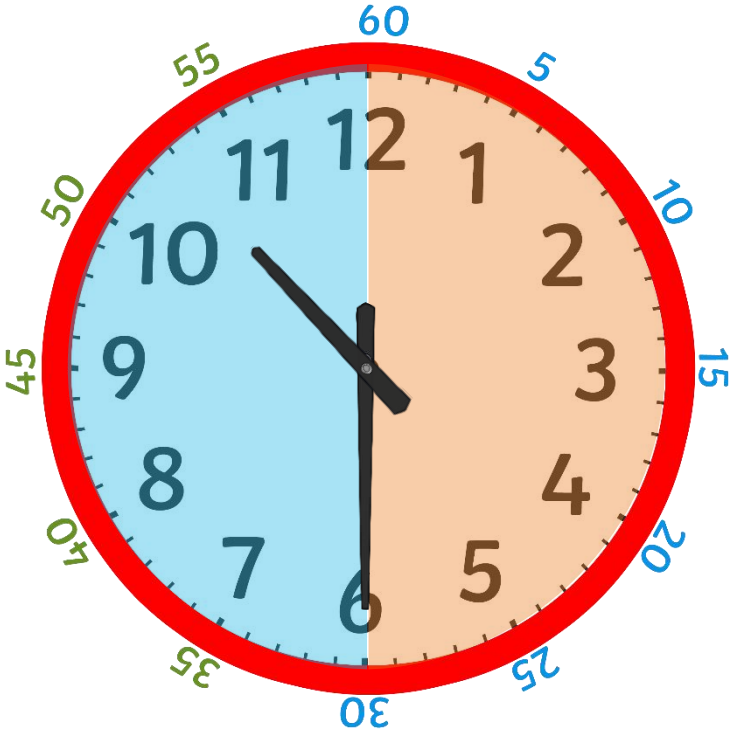

After the minute hand passes **half past**, the time stops being 'minutes past' and becomes 'minutes to'.

This is slightly trickier because the minutes on the outside of the clock are still counting past the hour.

twinkl.com

To and Past

Whole Class

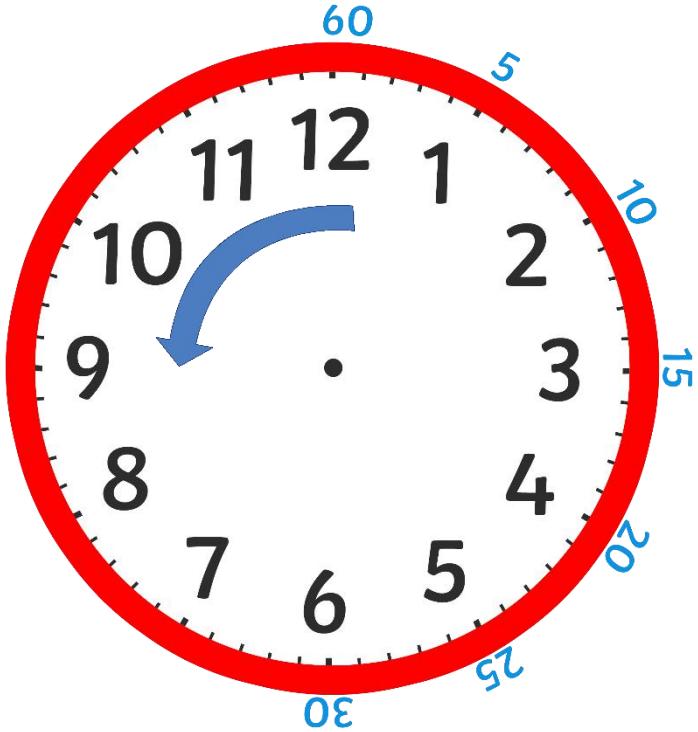

When we find ‘minutes to’, we have to count back from the 12.
This is called ‘**anticlockwise**’.

Can you help count anticlockwise around the clock in 5s to half past?

twinkl.com

To and Past

Whole Class

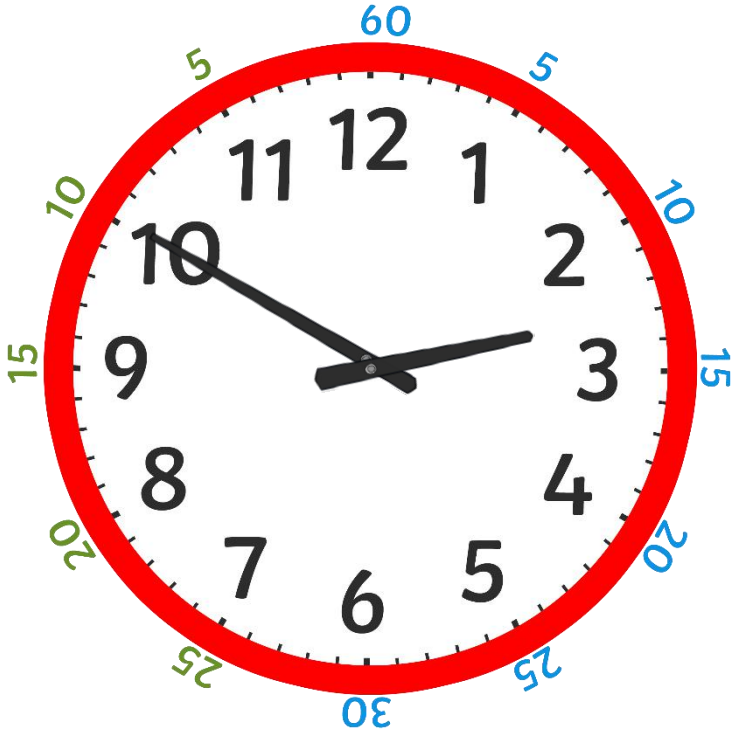

?

What time is this clock showing us?

ten to 3

twinkl.com

To and Past

Whole Class

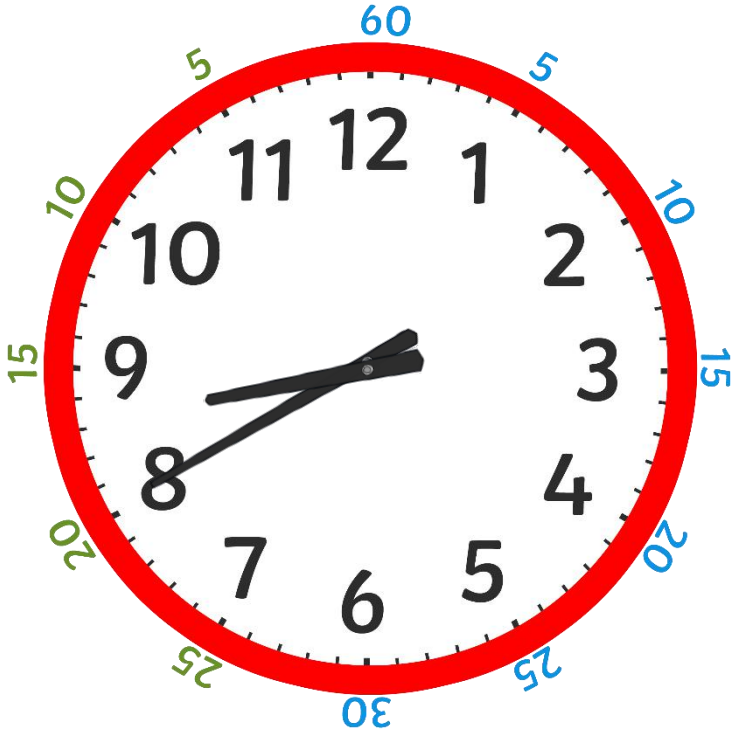

?

What time is this clock showing us?

twenty to 9

twinkl.com

To and Past

Whole Class

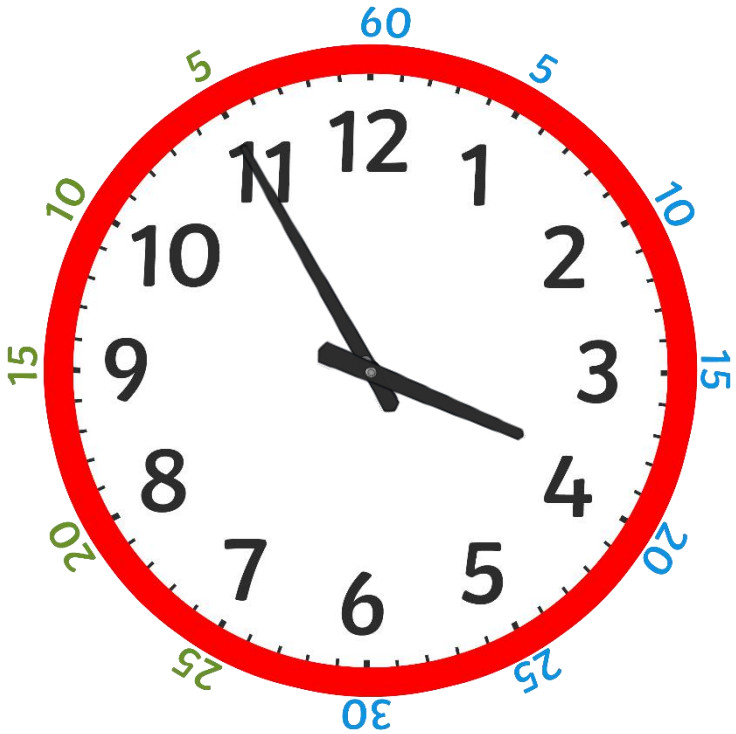

?

What time is this clock showing us?

five to 4

twinkl.com

To and Past

Whole Class

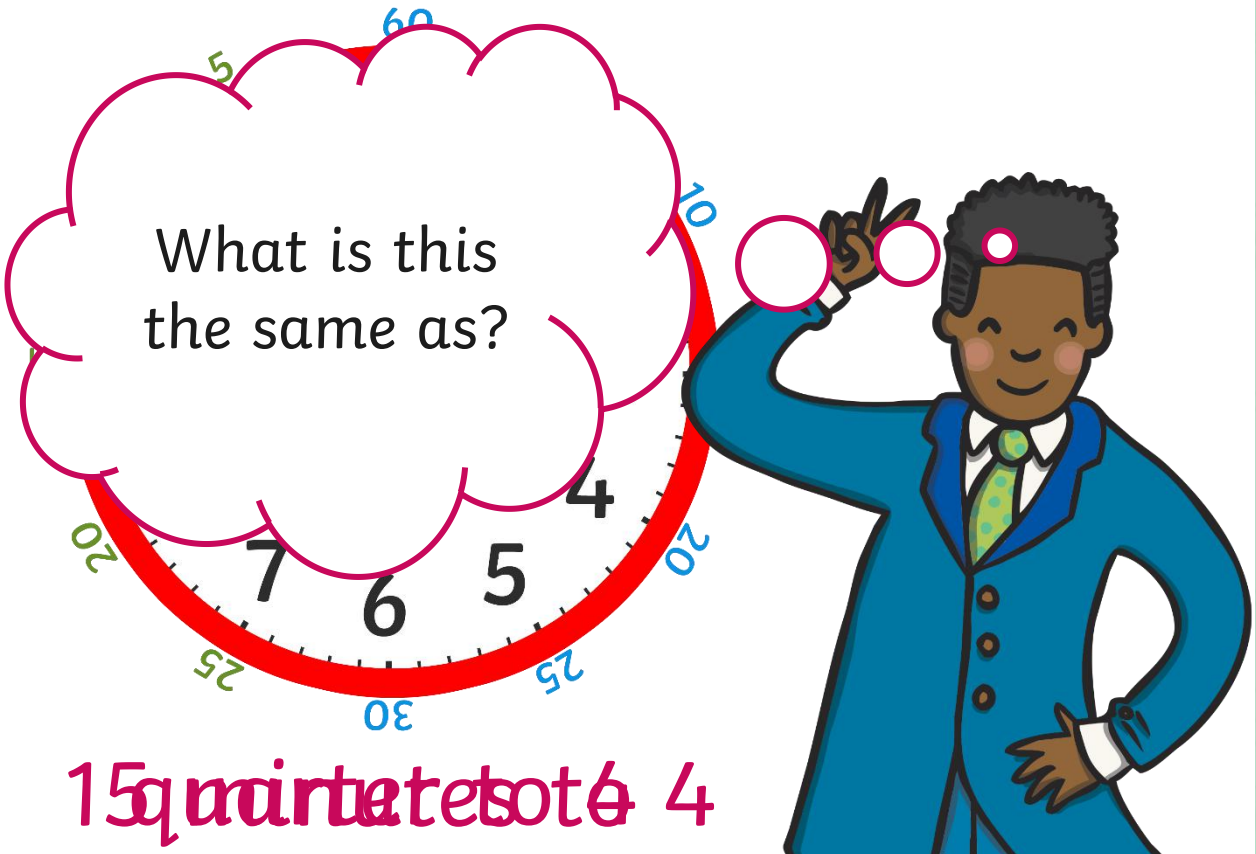

?

What time is this clock showing us?

15 minutes to 4

twinkl.com

Rock around the Clock

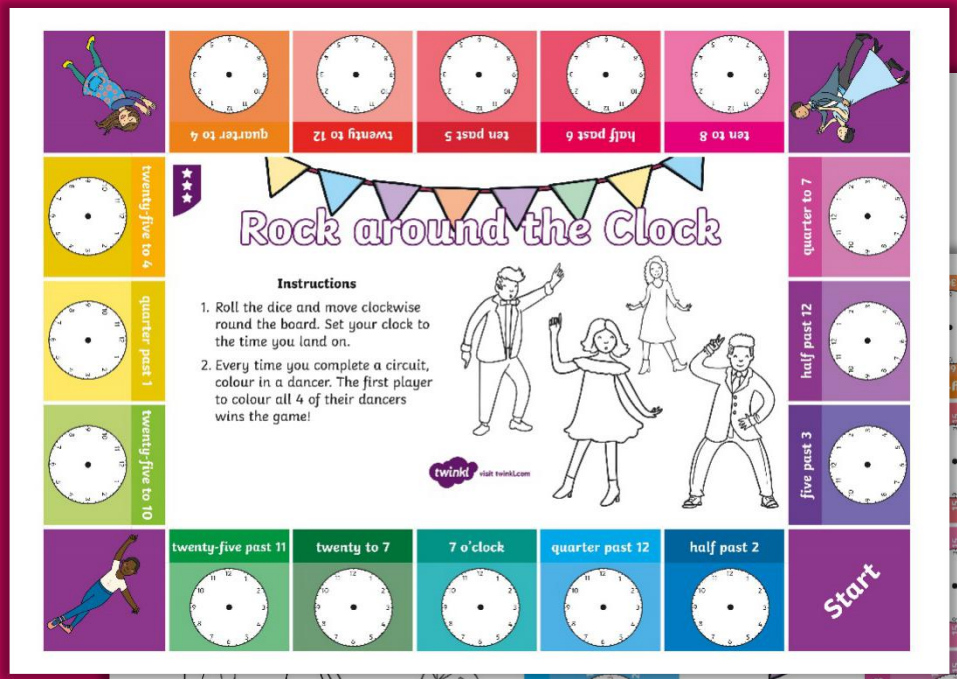

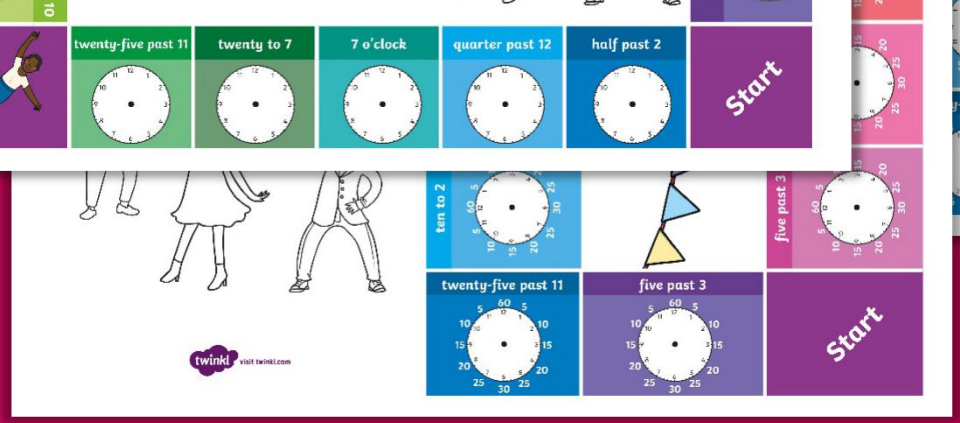

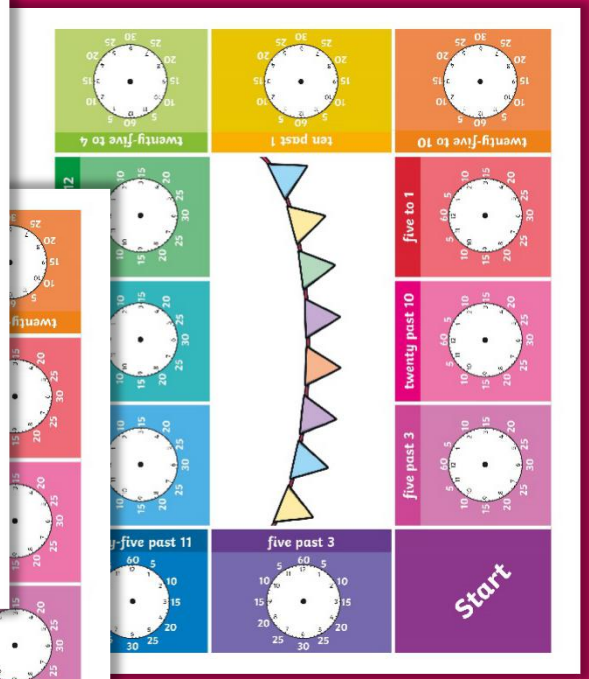

twinkl.com

Diving into Mastery

Dive in by completing your own activity!

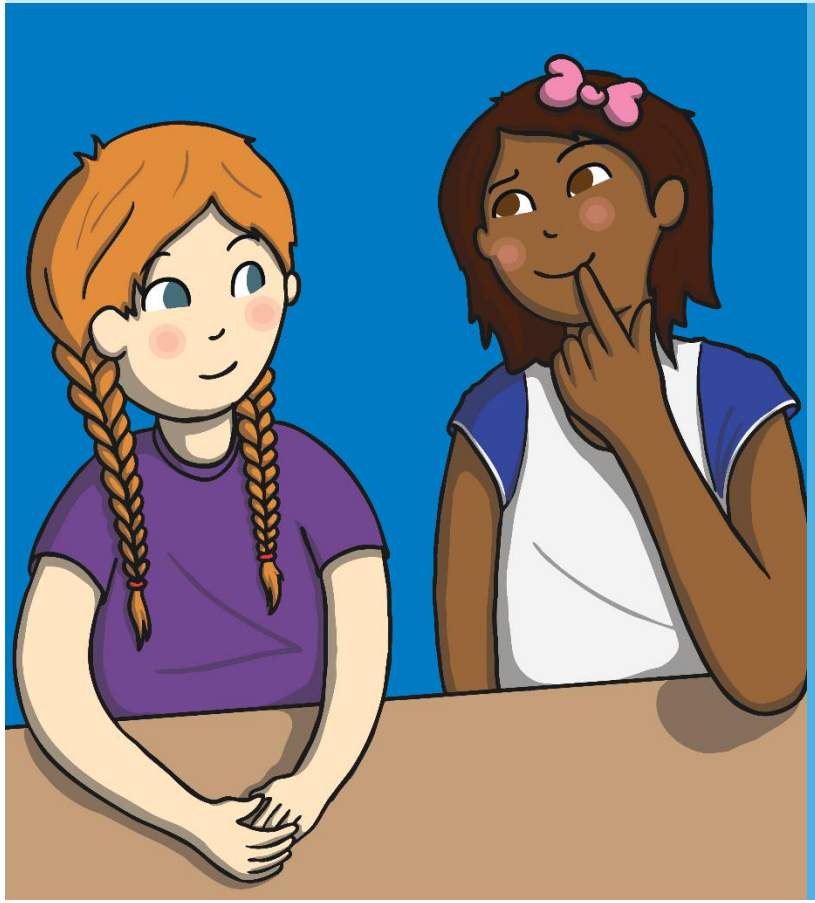

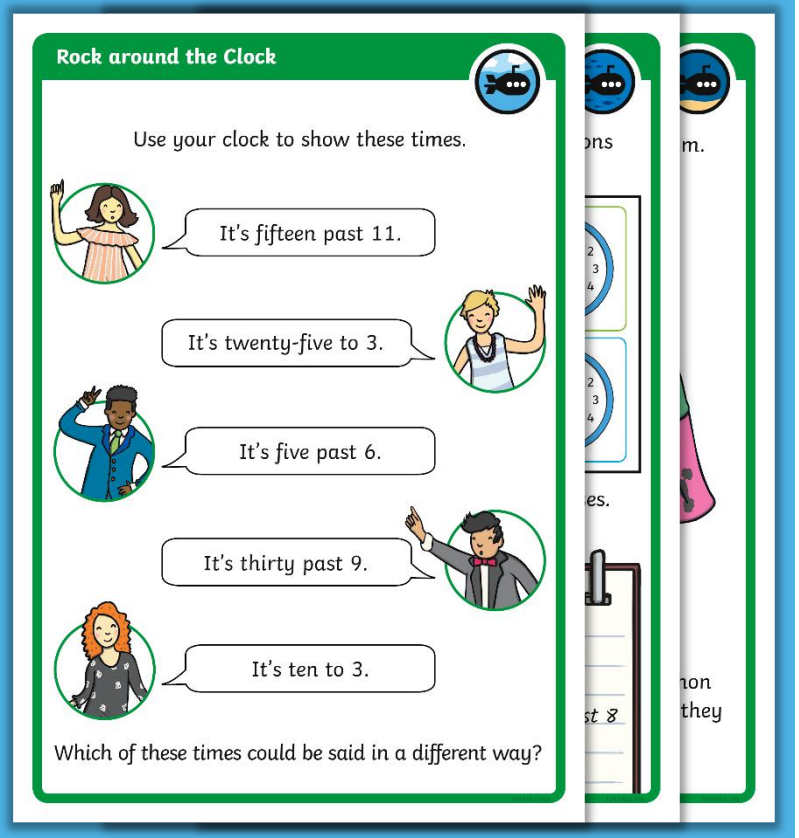

Rock around the Clock

Use your clock to show these times.

It's fifteen past 11.

It's twenty-five to 3.

It's five past 6.

It's thirty past 9.

It's ten to 3.

Which of these times could be said in a different way?

twinkl.com

Time on Your Hands

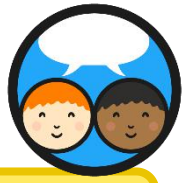

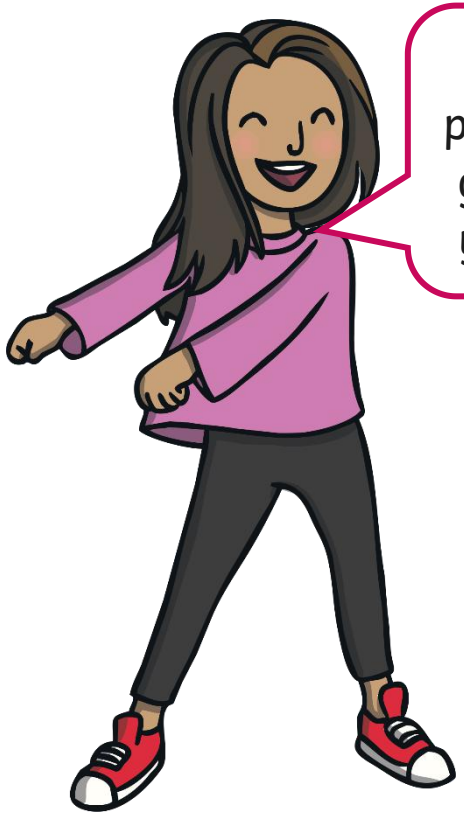

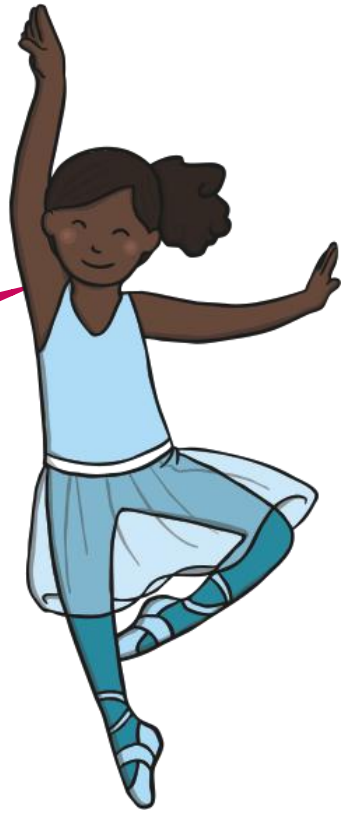

?

Can you use your arms to make the hands of a clock?

Sit next to your partner. Can they guess what time you have made?

Take turns to make different times.

twinkl.com

Aim

- To tell and show the time to five minutes.

Success Criteria

- I can count clockwise in 5s to find ‘minutes past’.
- I can count anticlockwise in 5s to find ‘minutes to’.
- I can say how many minutes past or to the hour it is.
- I can use the minute hand to show five minute intervals.

twinkl.com

twinkl

twinkl
Quality Standard
Approved