Mathematics

Measurement and Geometry

Clock Hands

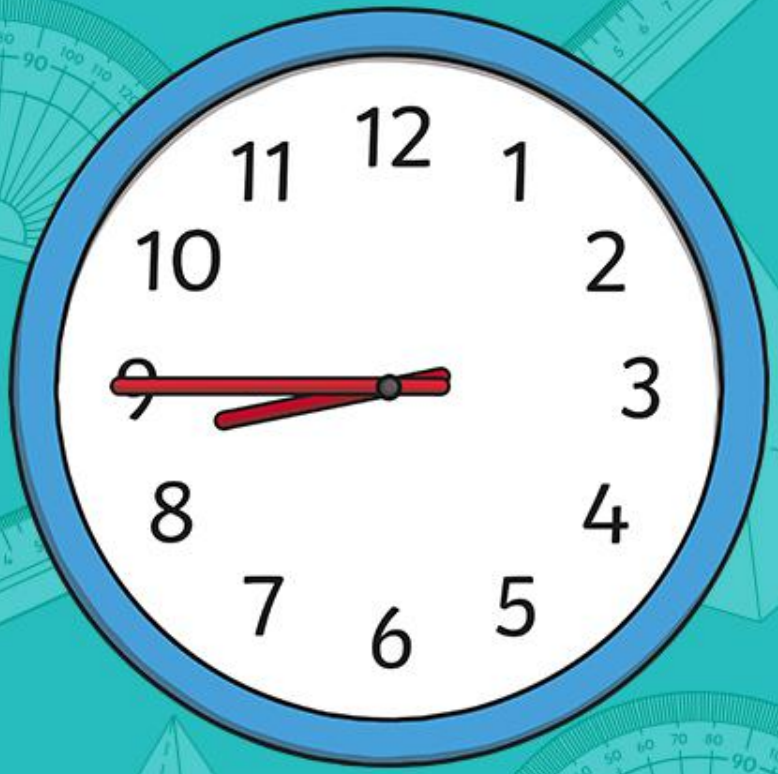

twinkl

twinkl
Quality Standard
Approved

Aim

- I can draw hands on a clock to show o'clock times and half past times.

Success Criteria

- I can tell o'clock times and half past times.
- I can draw hands on a clock to show times.

twinkl.com

One Hour Later

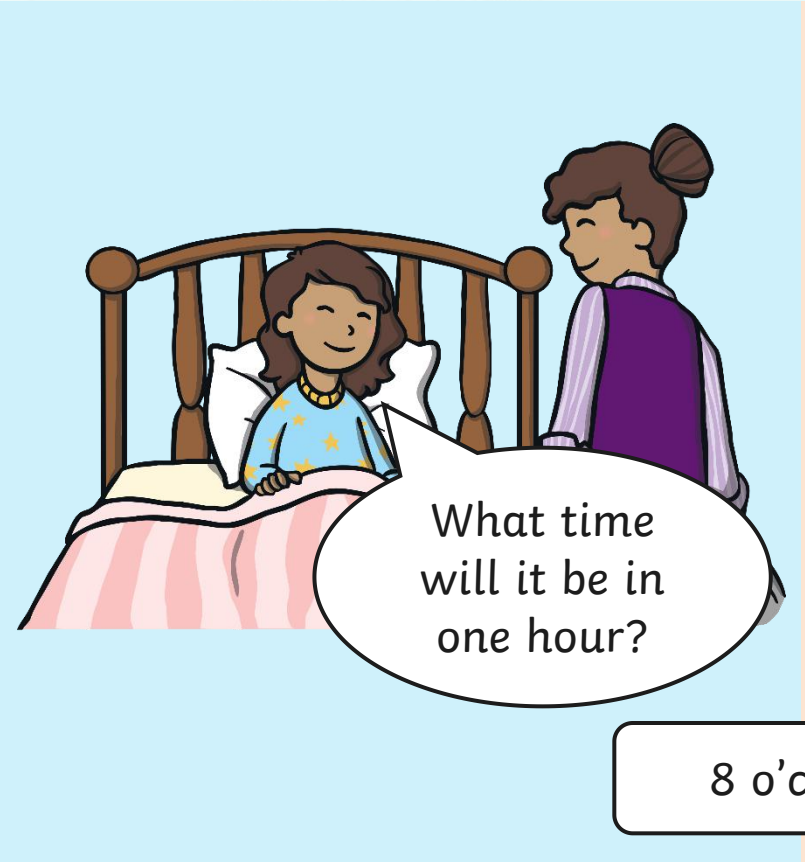

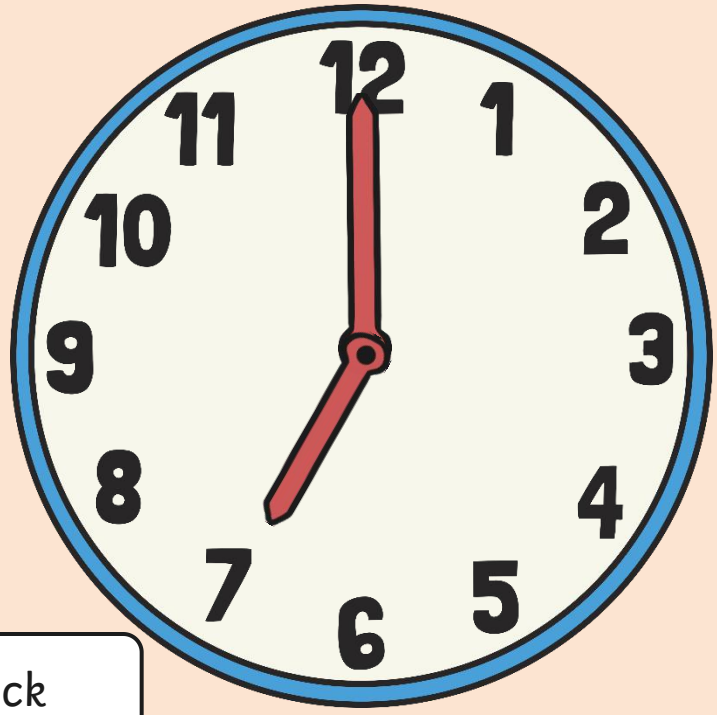

I wake up at 7 o'clock.

8 o'clock

twinkl.com

One Hour Later

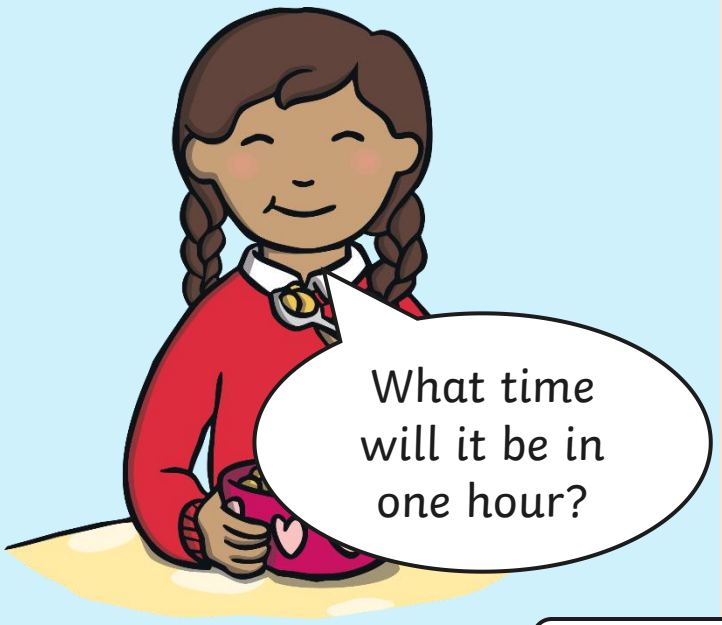

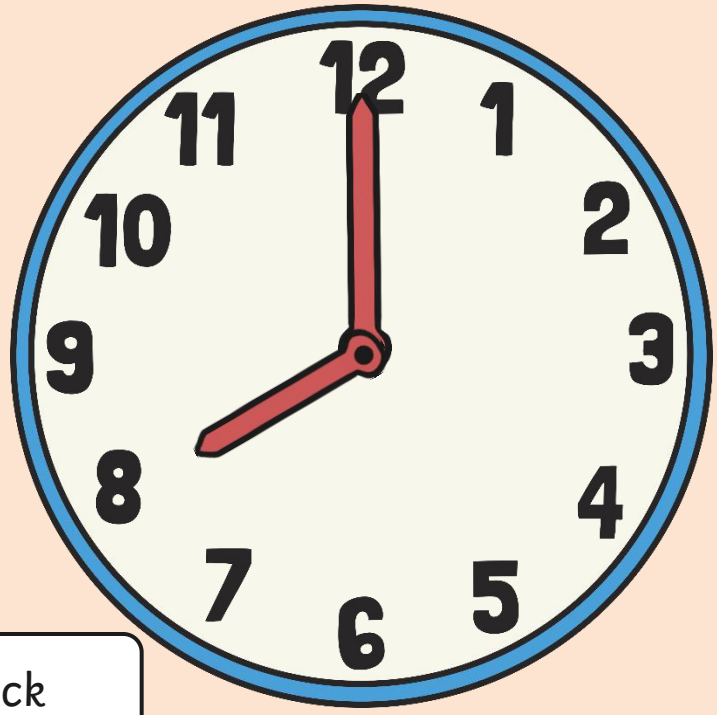

I eat my breakfast at 8 o'clock.

9 o'clock

twinkl.com

One Hour Later

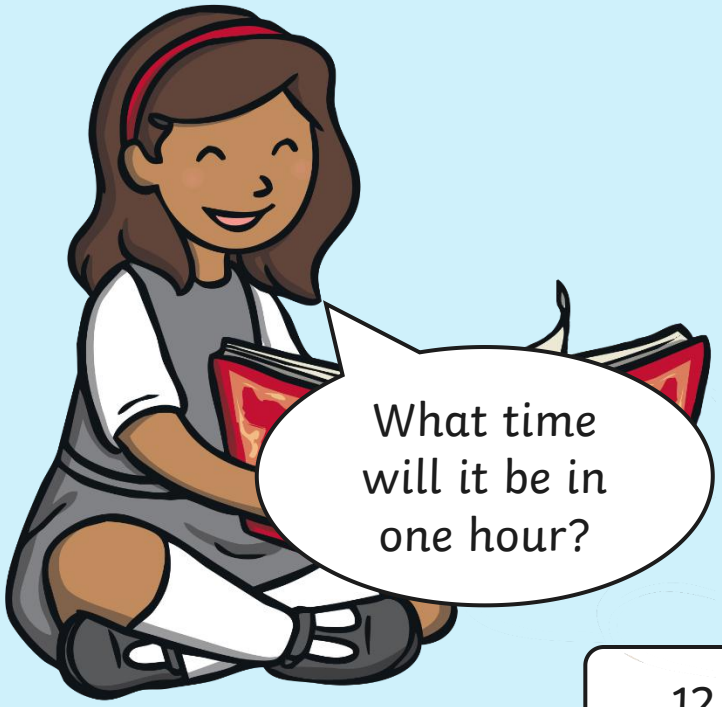

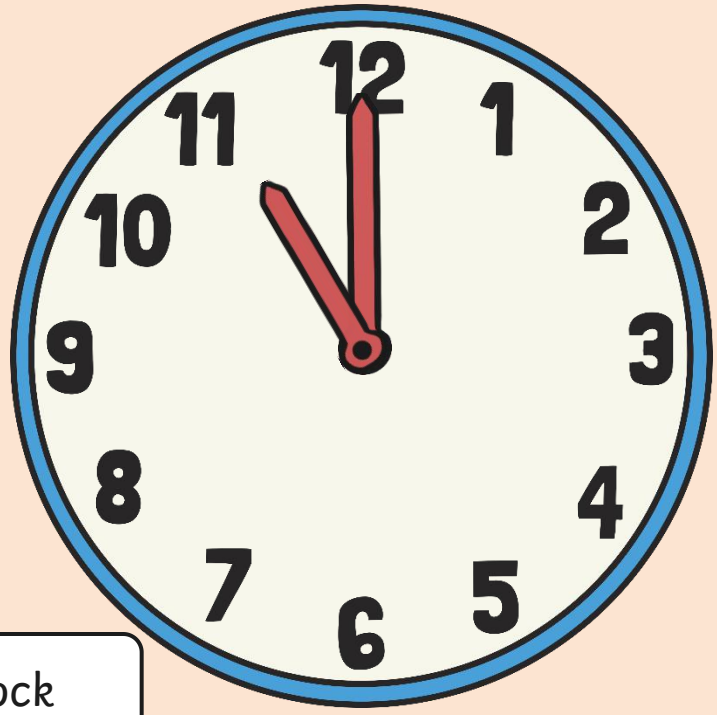

I read my book at 11 o'clock.

12 o'clock

twinkl.com

One Hour Later

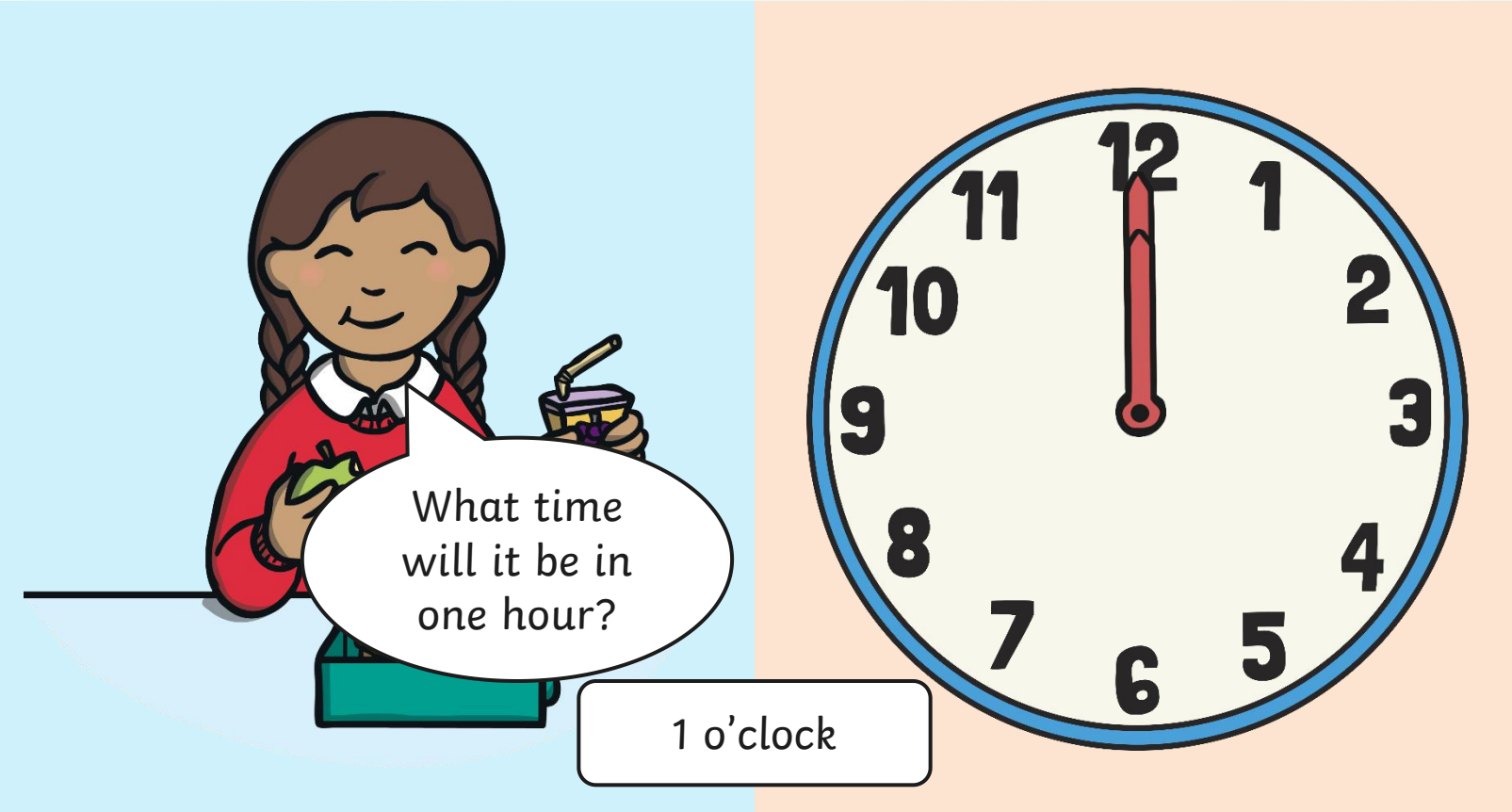

I eat my lunch at 12 o'clock.

twinkl.com

One Hour Later

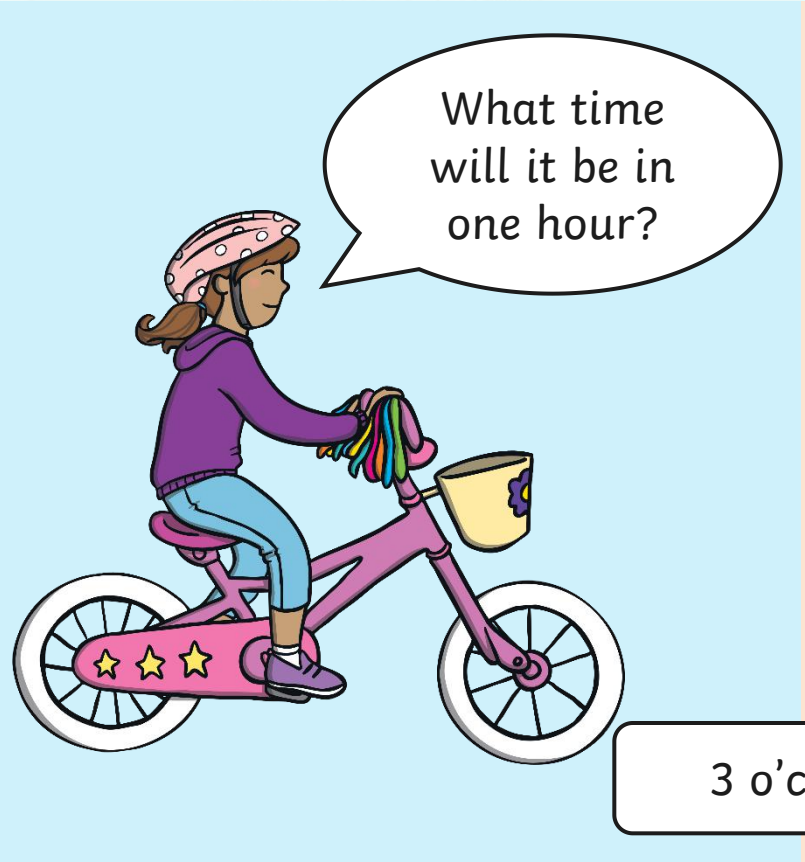

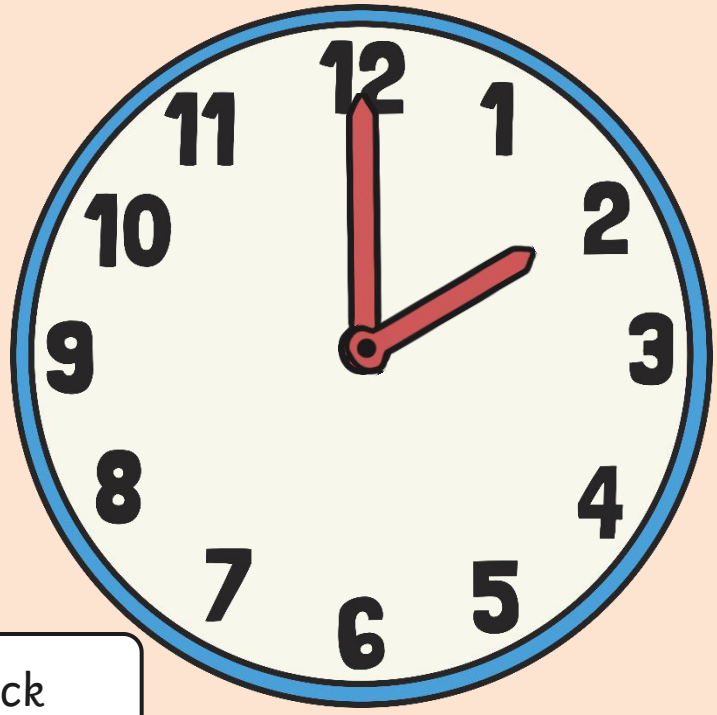

I ride my bike at 2 o’clock.

3 o’clock

twinkl.com

One Hour Later

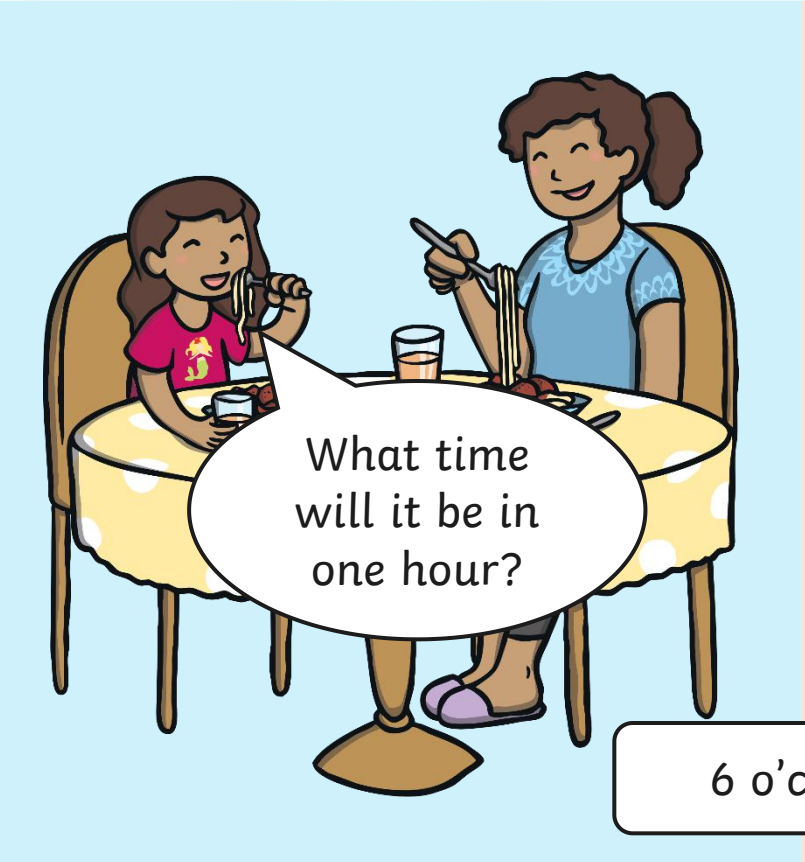

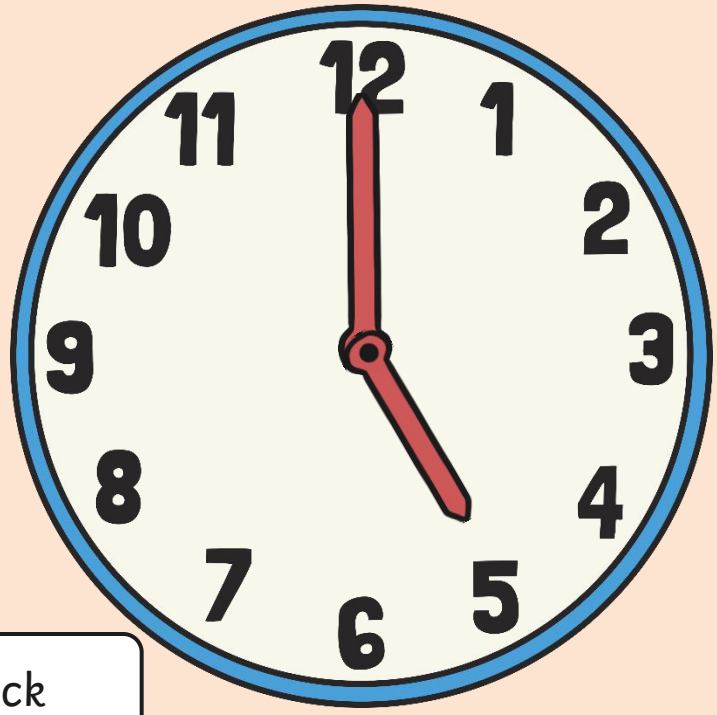

I eat my dinner at 5 o'clock.

6 o'clock

twinkl.com

One Hour Later

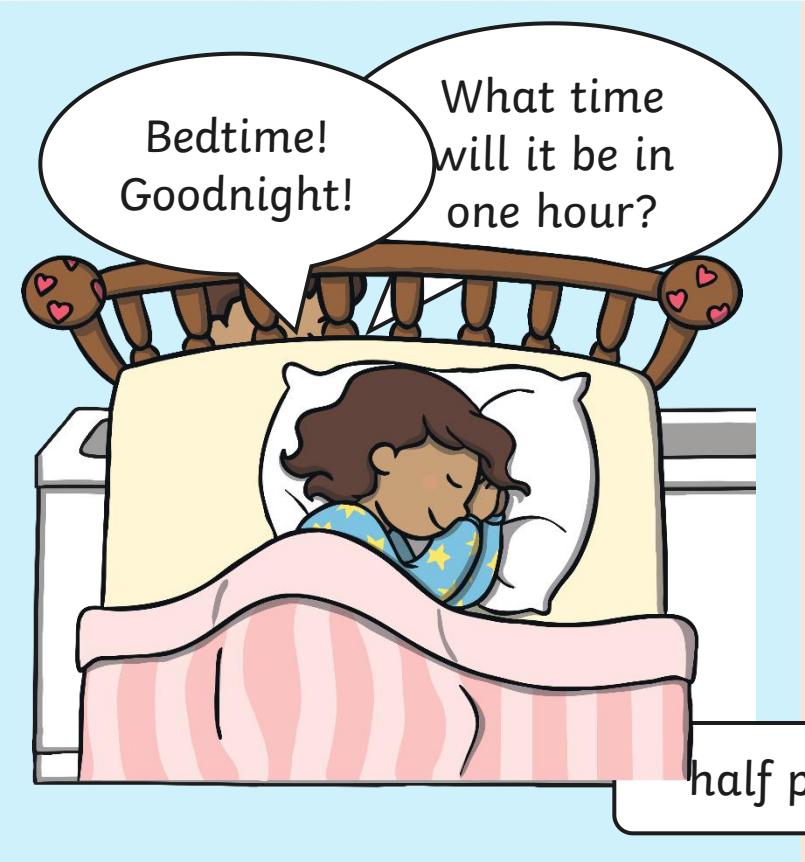

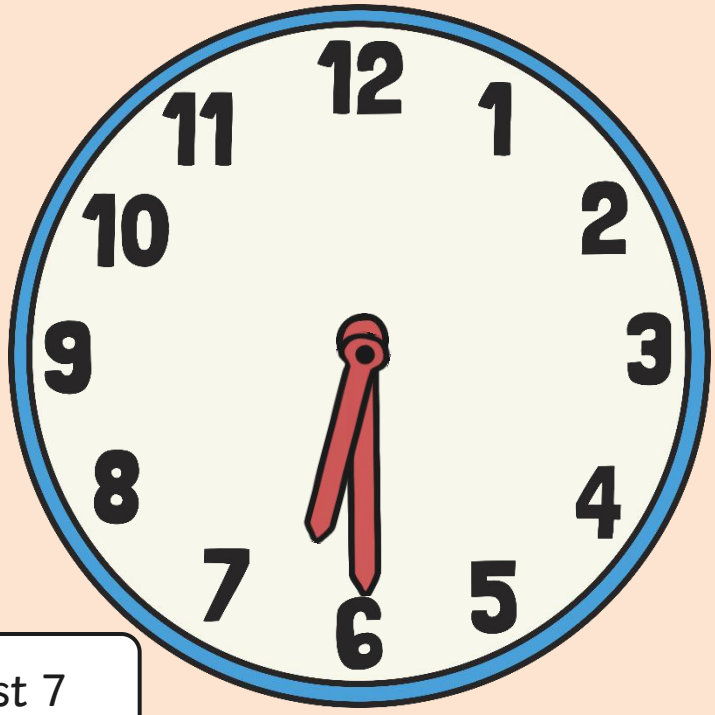

I have my bath at half past 6.

twinkl.com

Clocks

Time is measured in years, months, weeks, days, hours, minutes and seconds.

There are **24** hours in a day, which is made up of **2** lots of **12** hours; **12** hours in the morning and **12** hours in the afternoon.

1 hour is made up of **60** minutes.

We use clocks to help us tell the time.

twinkl.com

Clocks

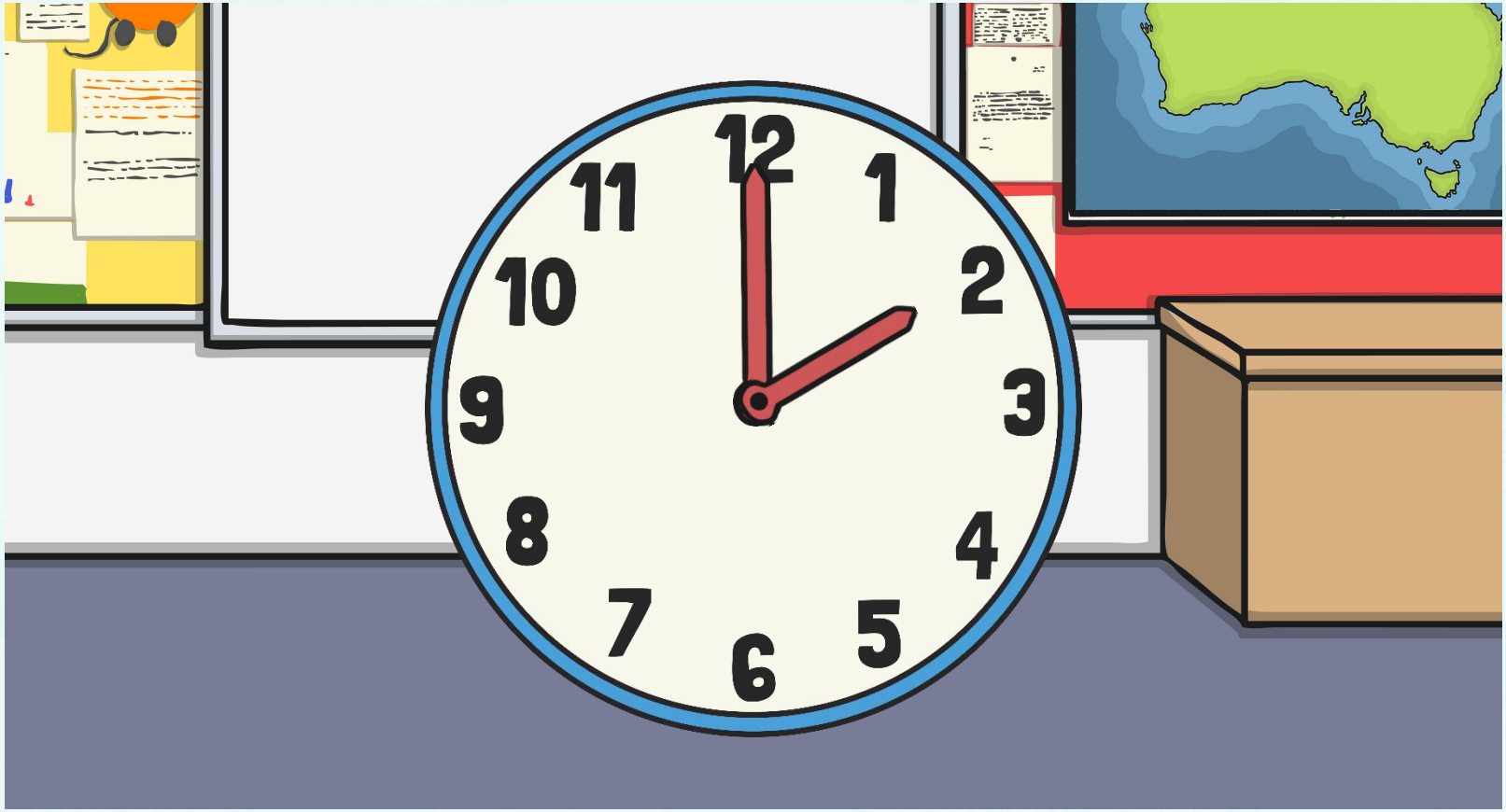

The big hand points to the minutes, this is called the minute hand.
The small hand points to the hour, this is called the hour hand.

twinkl.com

Clocks

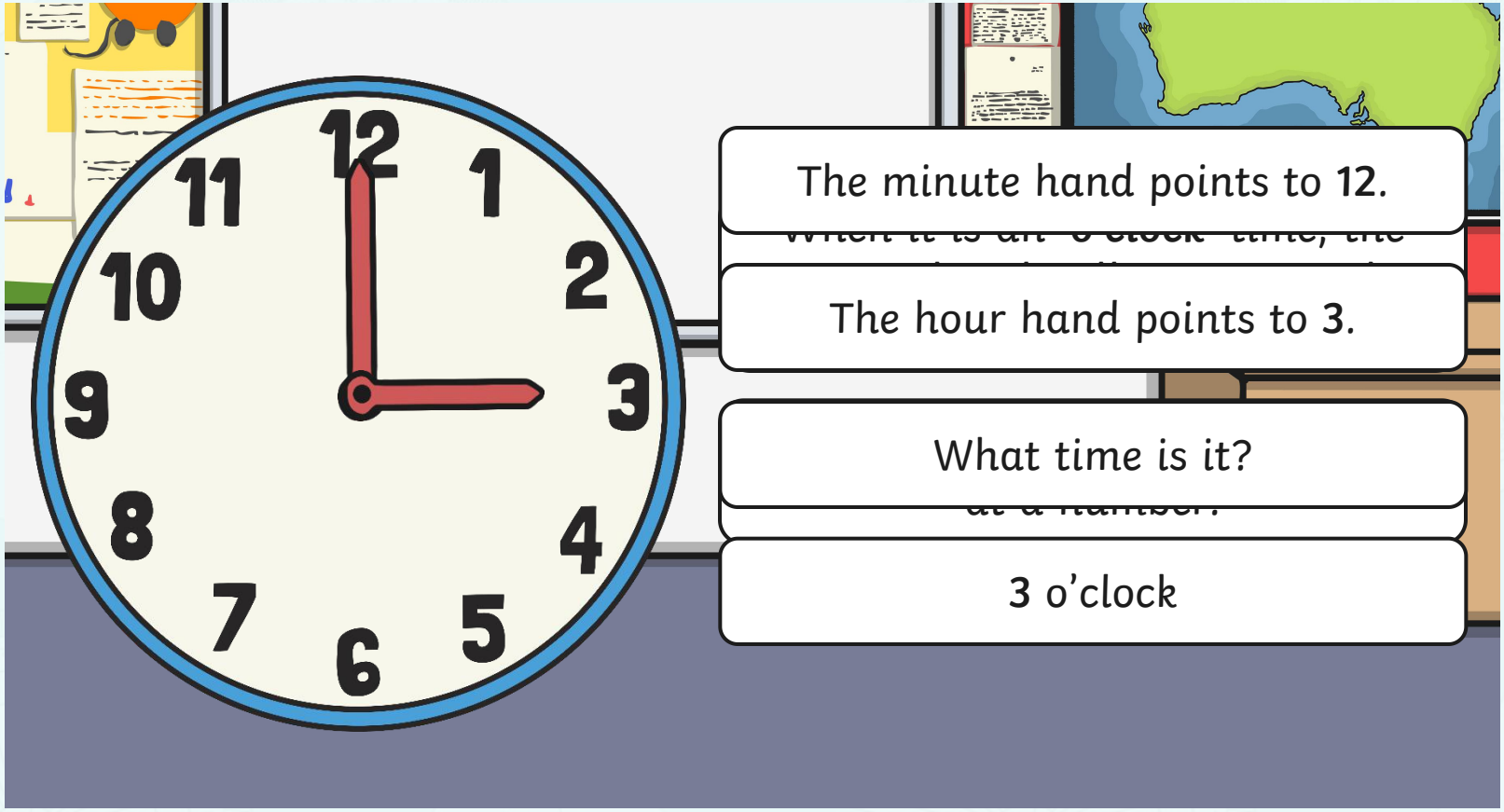

The minute hand points to 12.

The hour hand points to 3.

What time is it?

3 o'clock

twinkl.com

Clocks

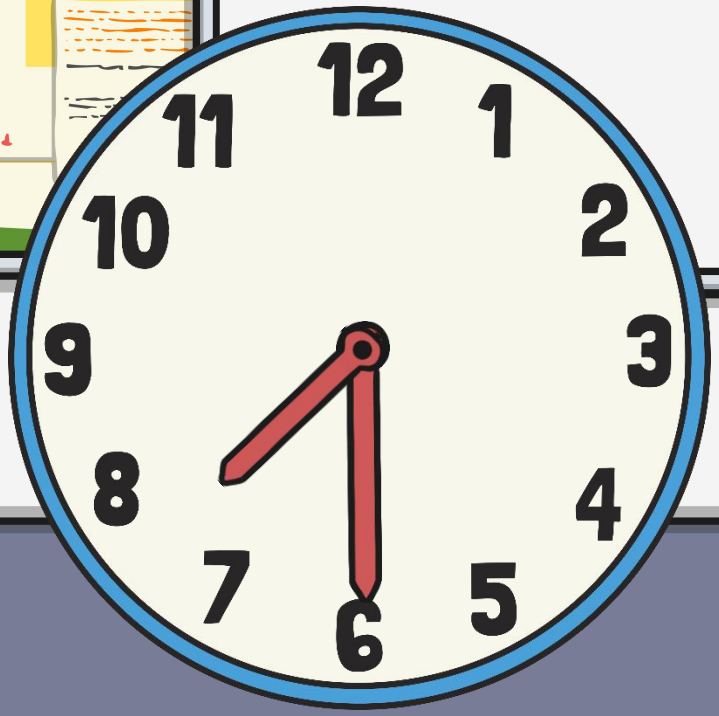

The minute hand points to 6.

When the time is **half past** the

The hour hand is halfway between the 7 and the 8.

What time is it?

half past 7

twinkl.com

Which Clock?

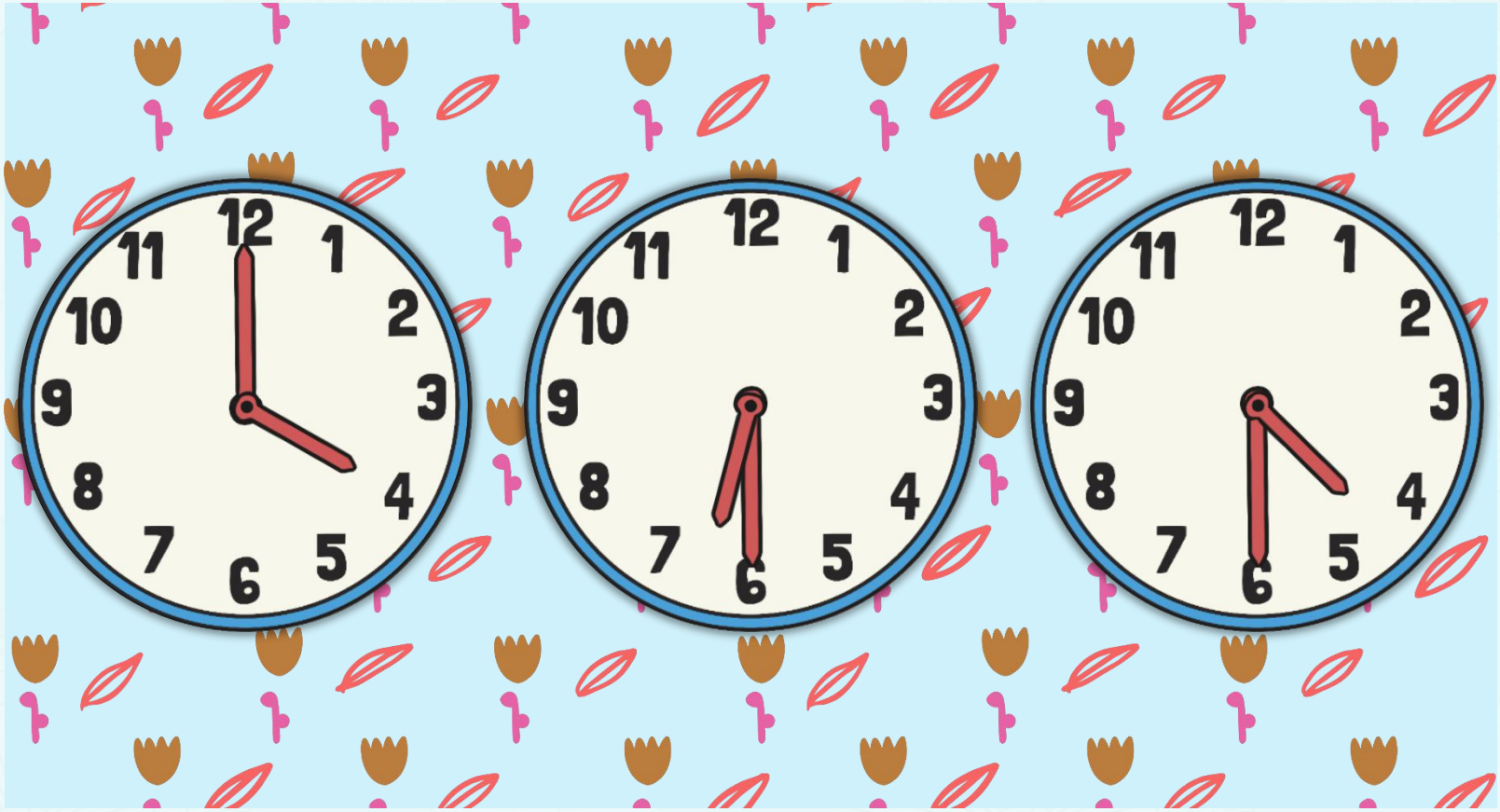

Which clock says half past 4? Click the correct face.

twinkl.com

Which Clock?

Oops!
Try again

twinkl.com

Which Clock?

Well done!

twinkl.com

Which Clock?

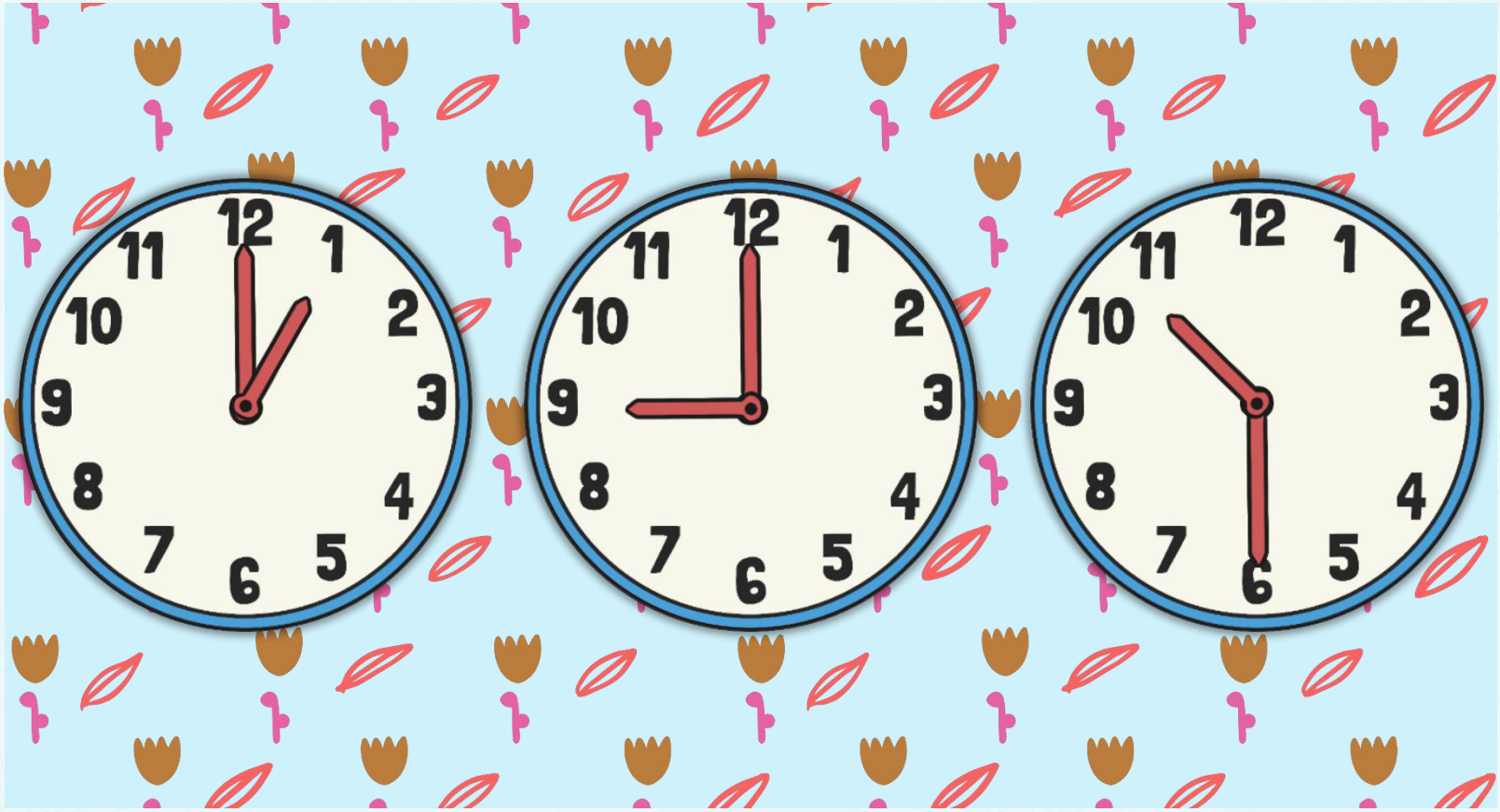

Which clock says 9 o'clock? Click the correct face.

twinkl.com

Which Clock?

Oops!
Try again

twinkl.com

Which Clock?

Well done!

twinkl.com

Which Clock?

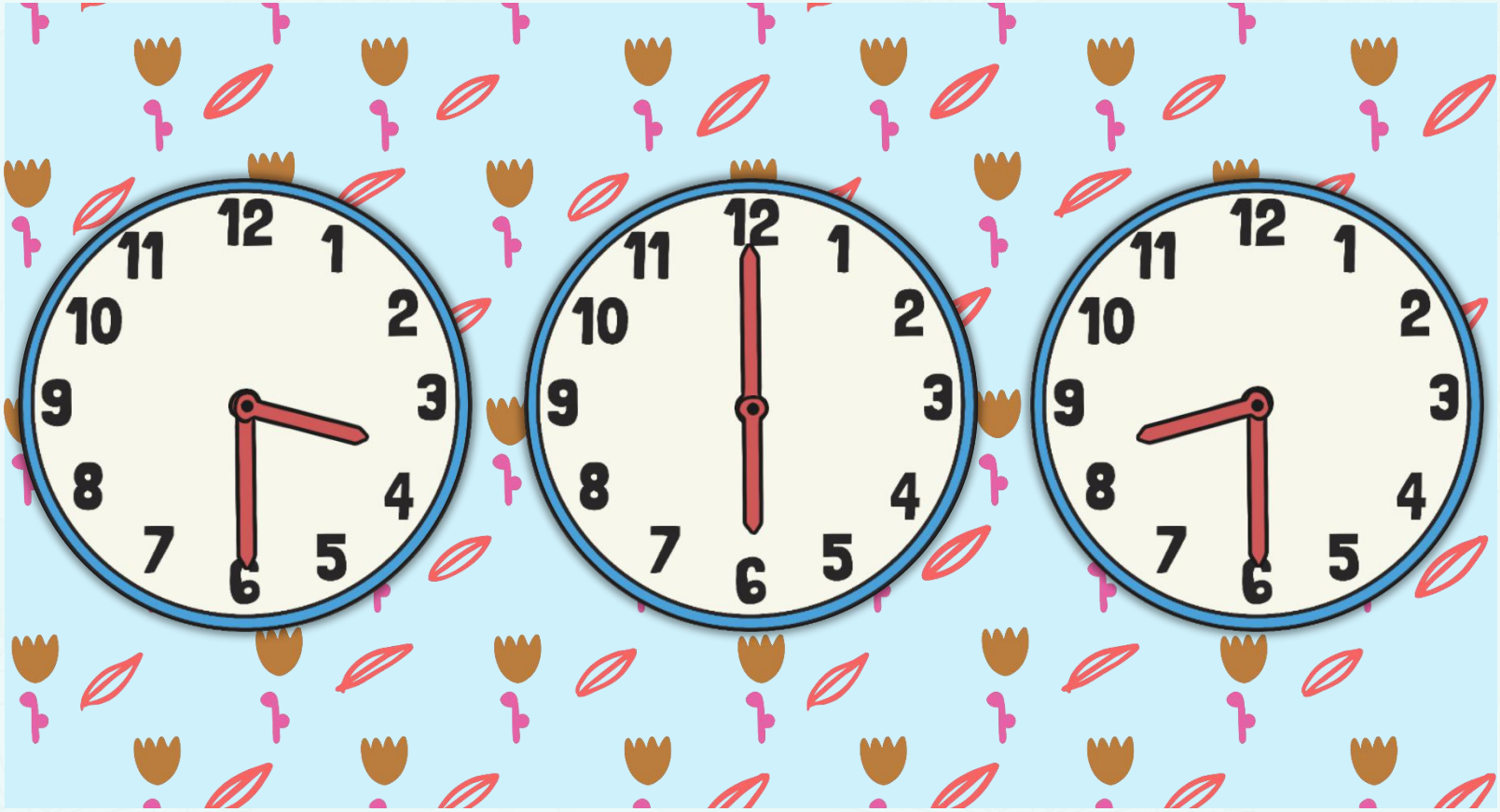

Which clock says half past 3? Click the correct face.

twinkl.com

Which Clock?

Oops!
Try again

twinkl.com

Which Clock?

Well done!

twinkl.com

Which Clock?

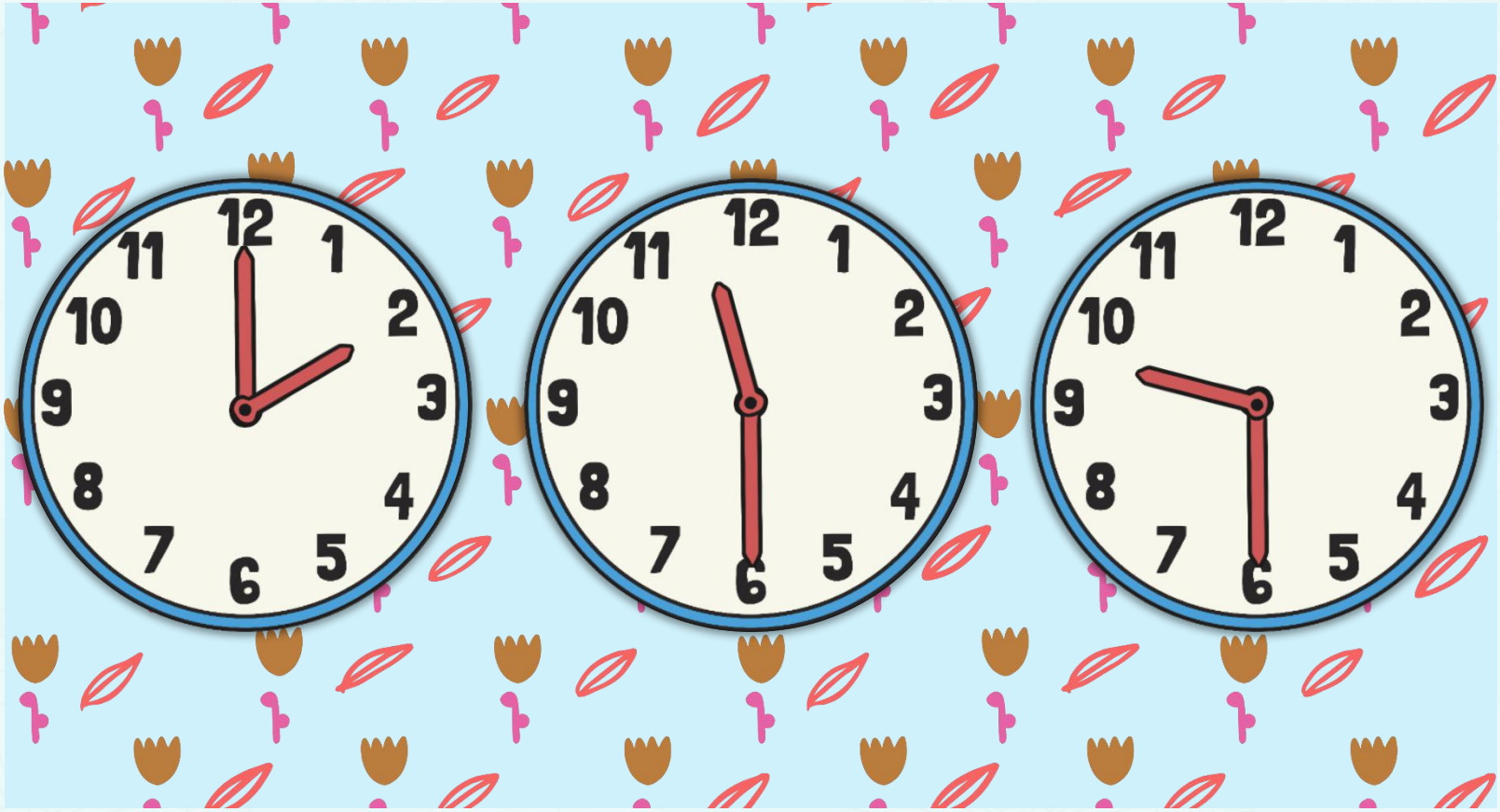

Which clock says half past 9? Click the correct face.

twinkl.com

Which Clock?

Oops!
Try again

twinkl.com

Which Clock?

Well done!

twinkl.com

Which Clock?

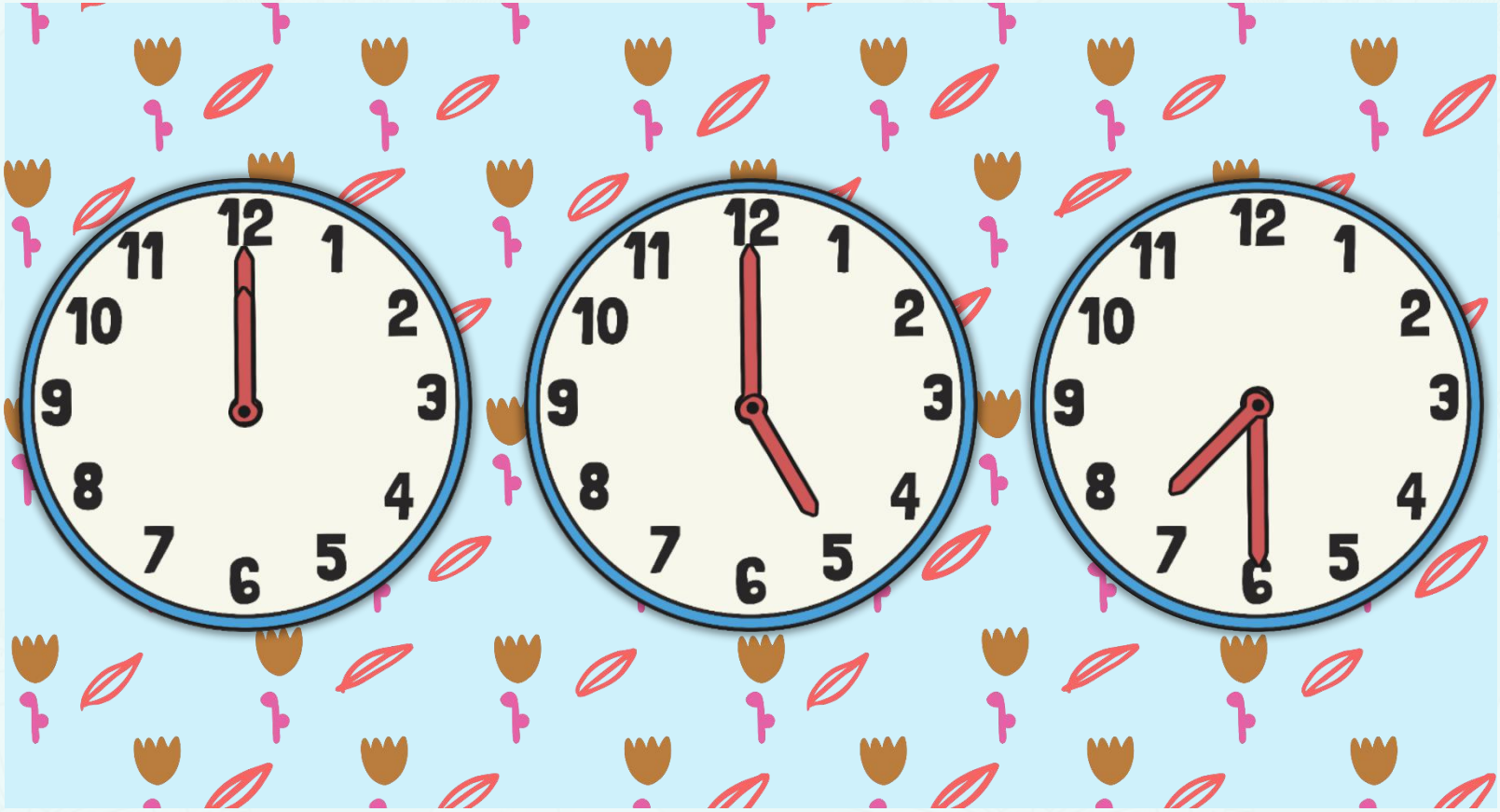

Which clock says 12 o'clock? Click the correct face.

twinkl.com

Which Clock?

Oops!
Try again

twinkl.com

Which Clock?

Well done!

twinkl.com

Which Clock?

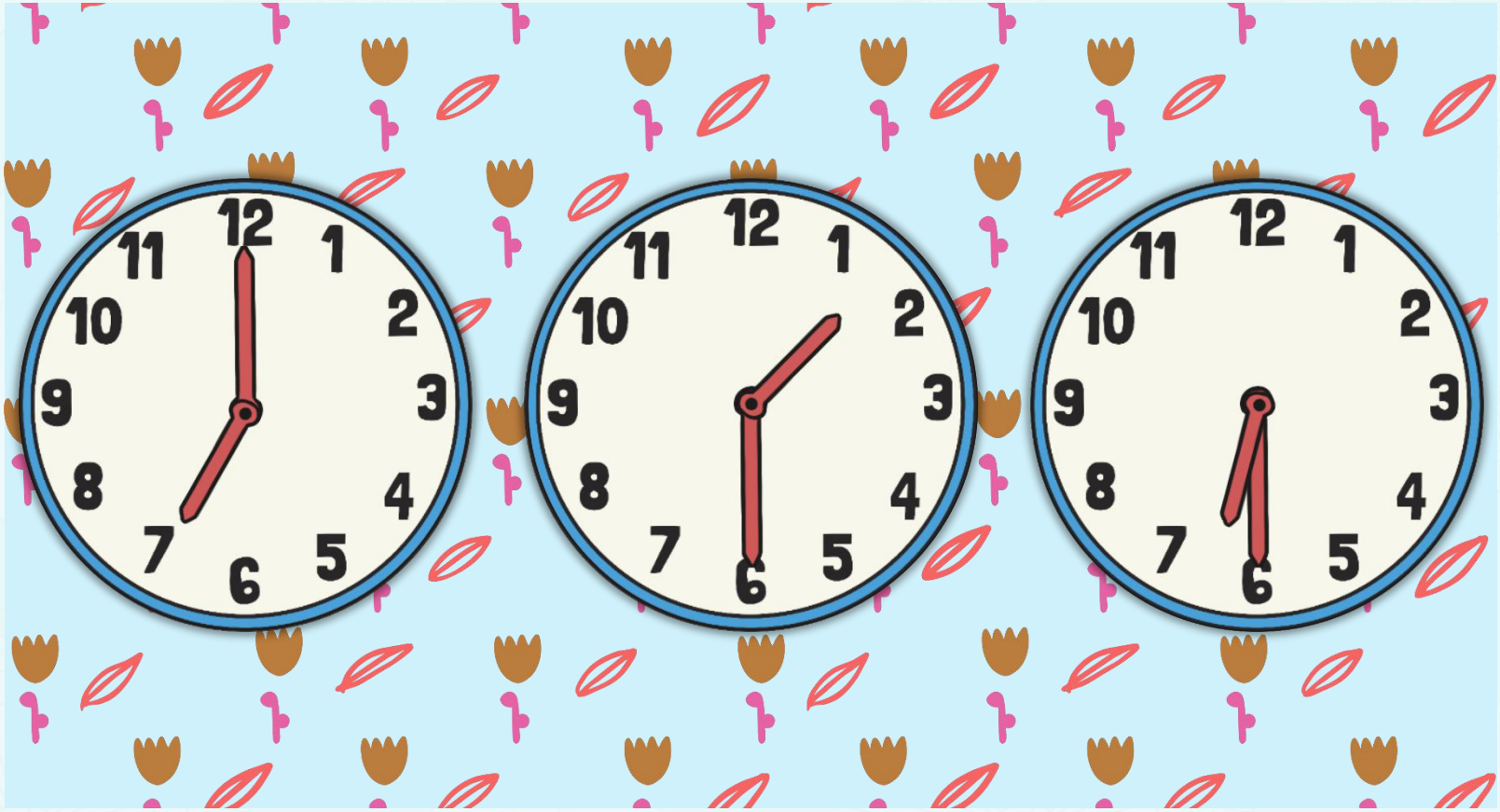

Which clock says half past 1? Click the correct face.

twinkl.com

Which Clock?

Oops!
Try again

twinkl.com

Which Clock?

Well done!

twinkl.com

Which Clock?

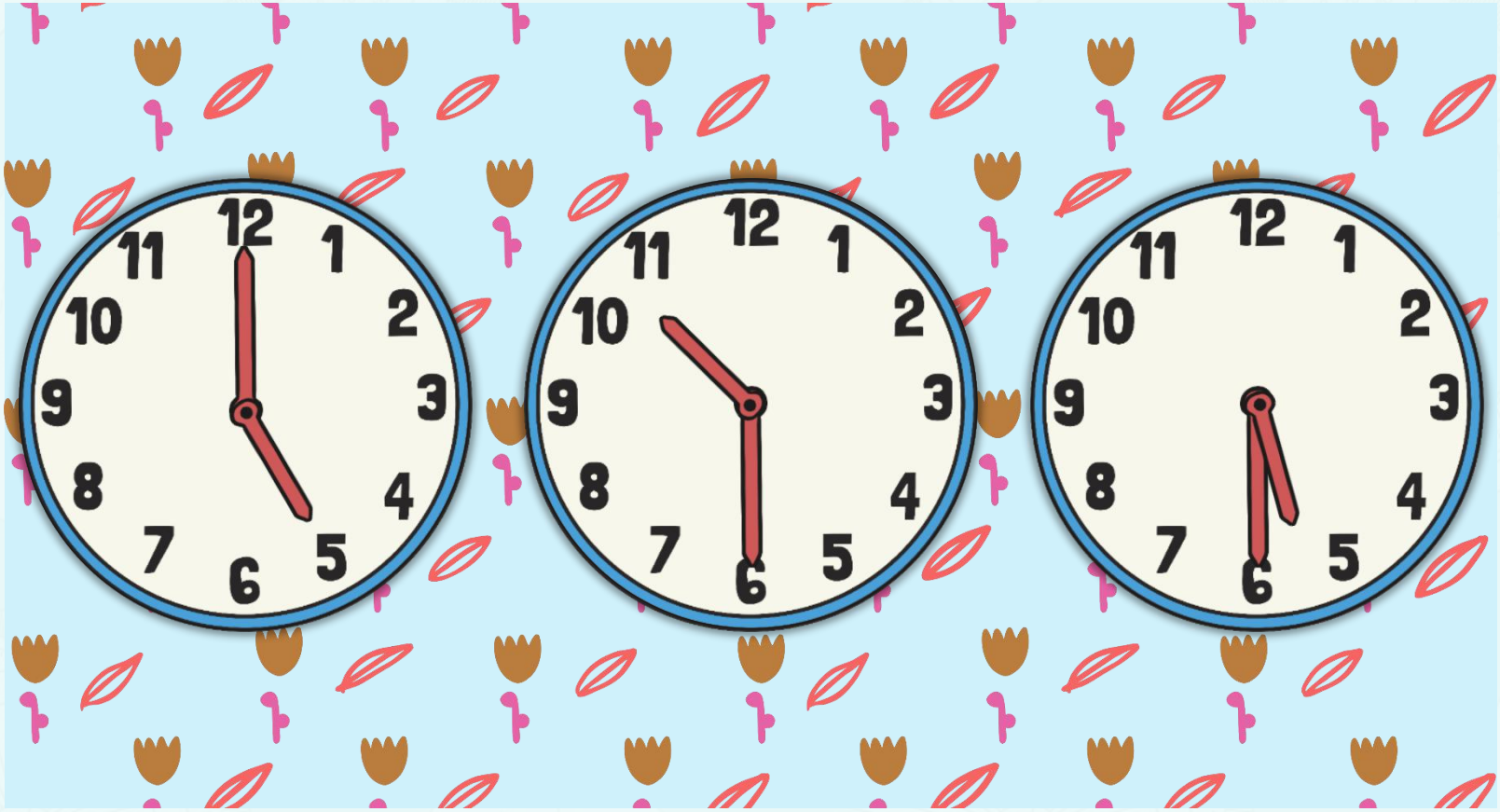

Which clock says half past 5? Click the correct face.

twinkl.com

Which Clock?

Oops!
Try again

twinkl.com

Which Clock?

Well done!

twinkl.com

Which Clock?

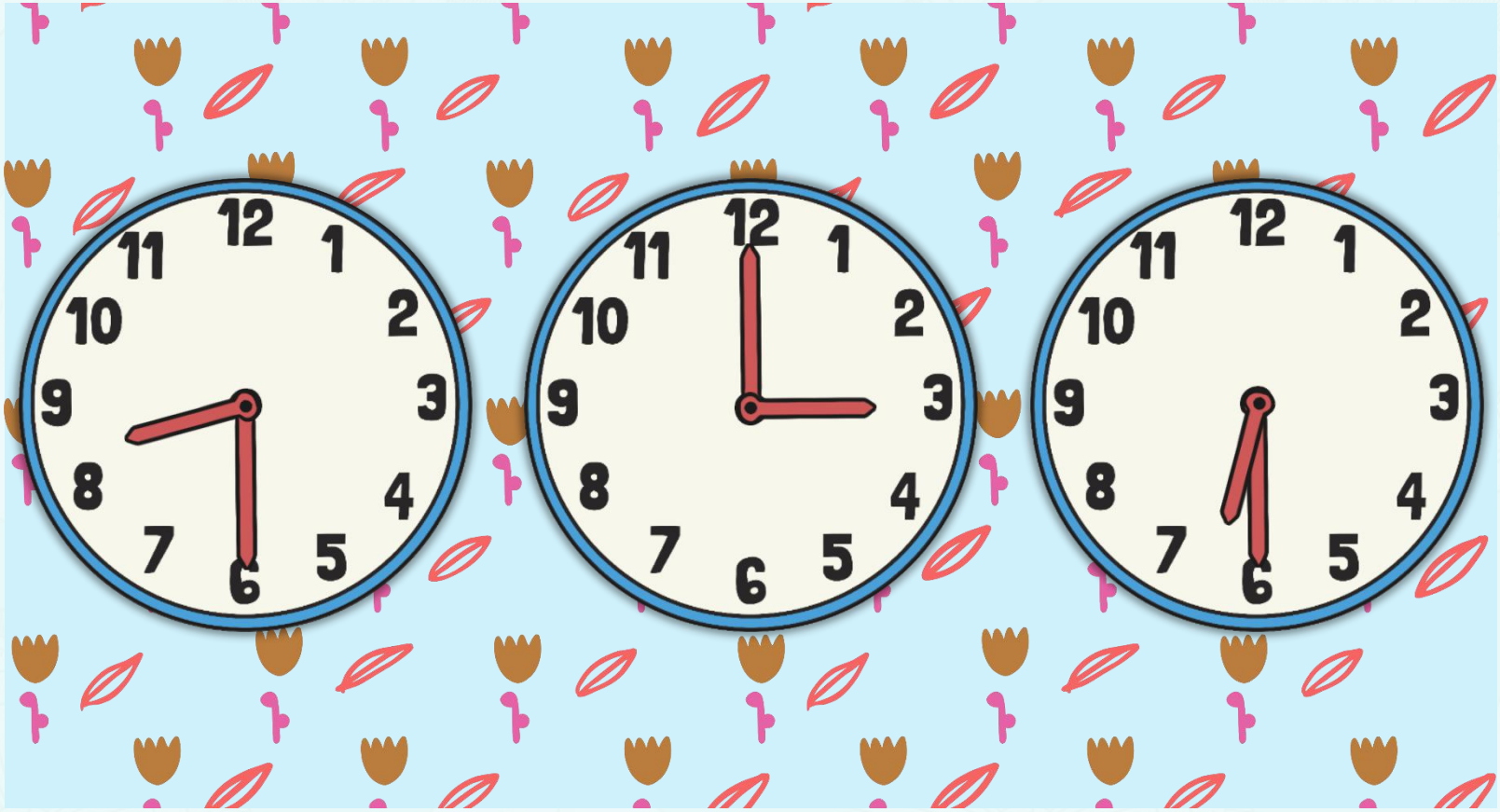

Which clock says half past 8? Click the correct face.

twinkl.com

Which Clock?

Oops!
Try again

twinkl.com

Which Clock?

Well done!

twinkl.com

Clock Hands Activities

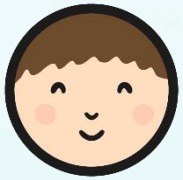

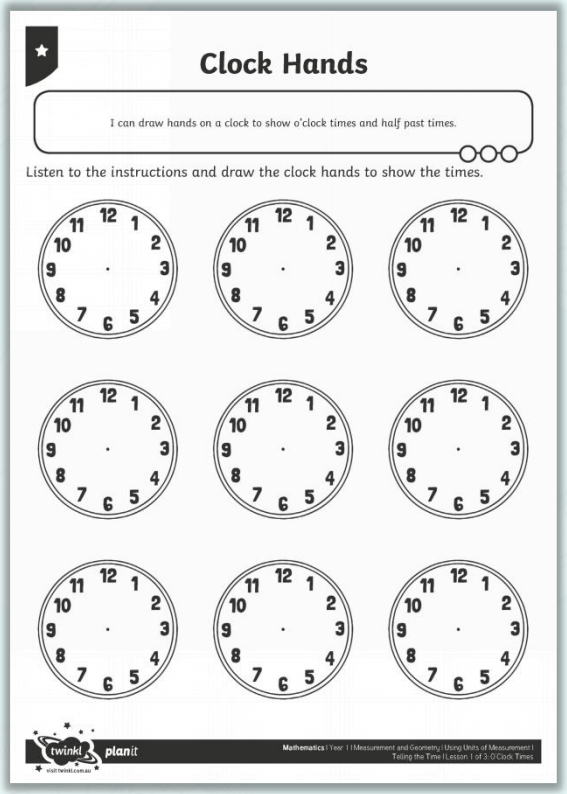

Clock Hands

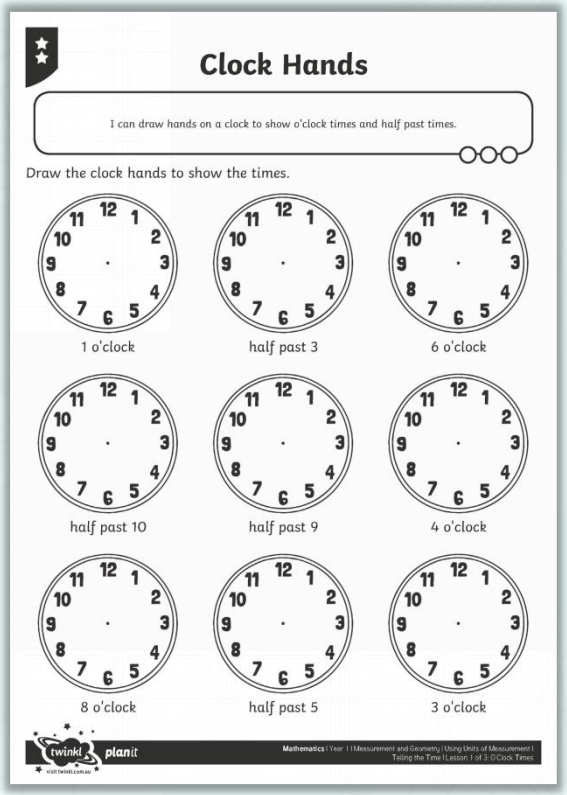

I can draw hands on a clock to show o'clock times and half past times.

Listen to the instructions and draw the clock hands to show the times.

Clock Hands

I can draw hands on a clock to show o'clock times and half past times.

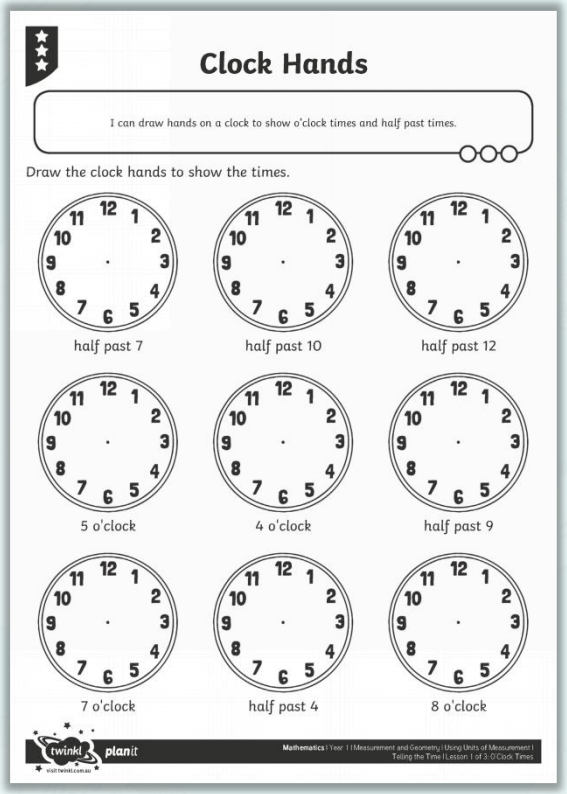

Draw the clock hands to show the times.

1 o'clock
half past 3
6 o'clock
half past 10
half past 9
4 o'clock
8 o'clock
half past 5
3 o'clock

Clock Hands

I can draw hands on a clock to show o'clock times and half past times.

Draw the clock hands to show the times.

half past 7
half past 10
half past 12
5 o'clock
4 o'clock
half past 9
7 o'clock
half past 4
8 o'clock

twinkl.com

Question Time

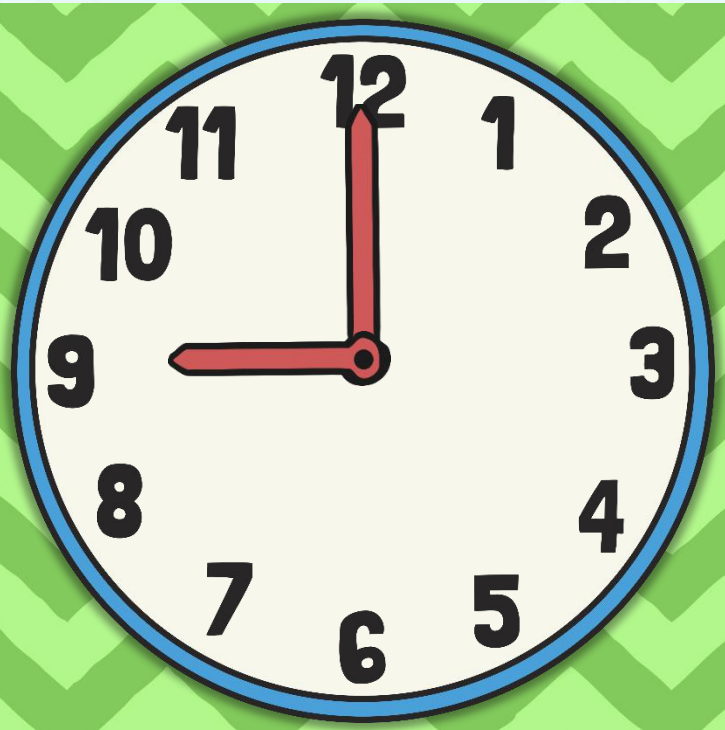

The minute hand has fallen off my clock! Look carefully at the hour hand. Can you tell what time it is?

The hour hand is pointing straight at the **9** so it must be **9** o'clock.

twinkl.com

Question Time

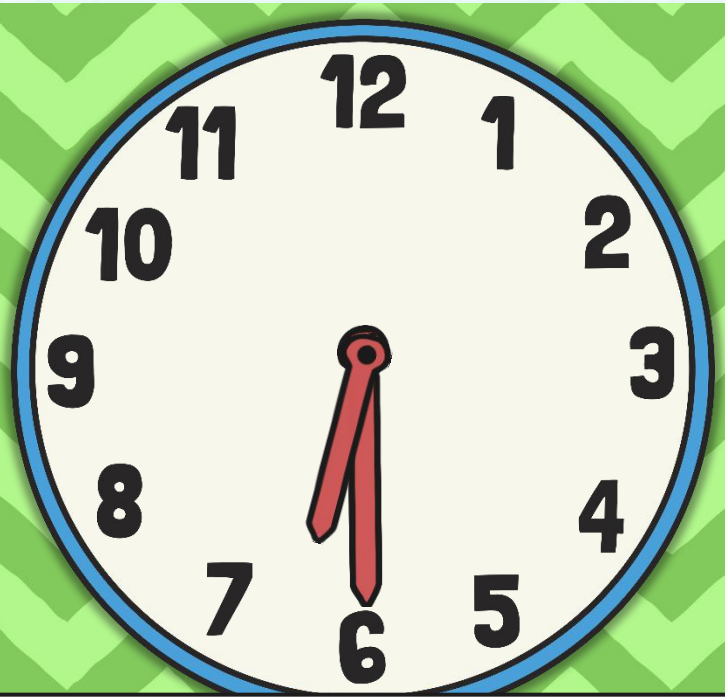

The minute hand has fallen off my clock! Look carefully at the hour hand. Can you tell what time it is?

The hour hand is pointing halfway between the **6** and the **7** so it must be half past **6**.

twinkl.com

Aim

- I can draw hands on a clock to show o'clock times and half past times.

Success Criteria

- I can tell o'clock times and half past times.
- I can draw hands on a clock to show times.

twinkl.com

twinkl

twinkl
Quality Standard
Approved