Half Past - Match It

I can use a clock to tell the time to half past the hour.

Draw a line to match the times to the correct clocks.

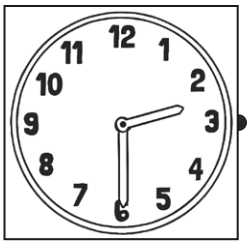

half past 9

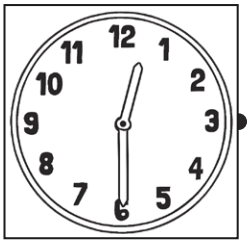

half past 7

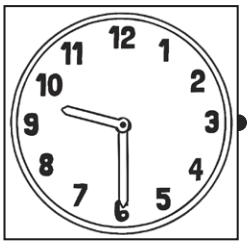

half past 2

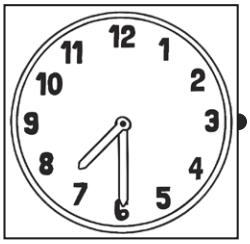

half past 4

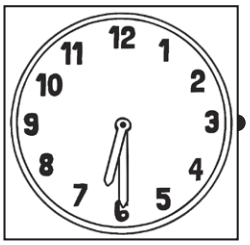

half past 6

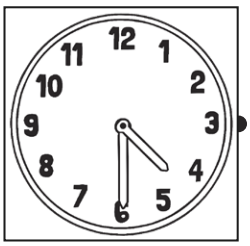

half past 12

Half Past - Match It Answers

I can use a clock to tell the time to half past the hour.

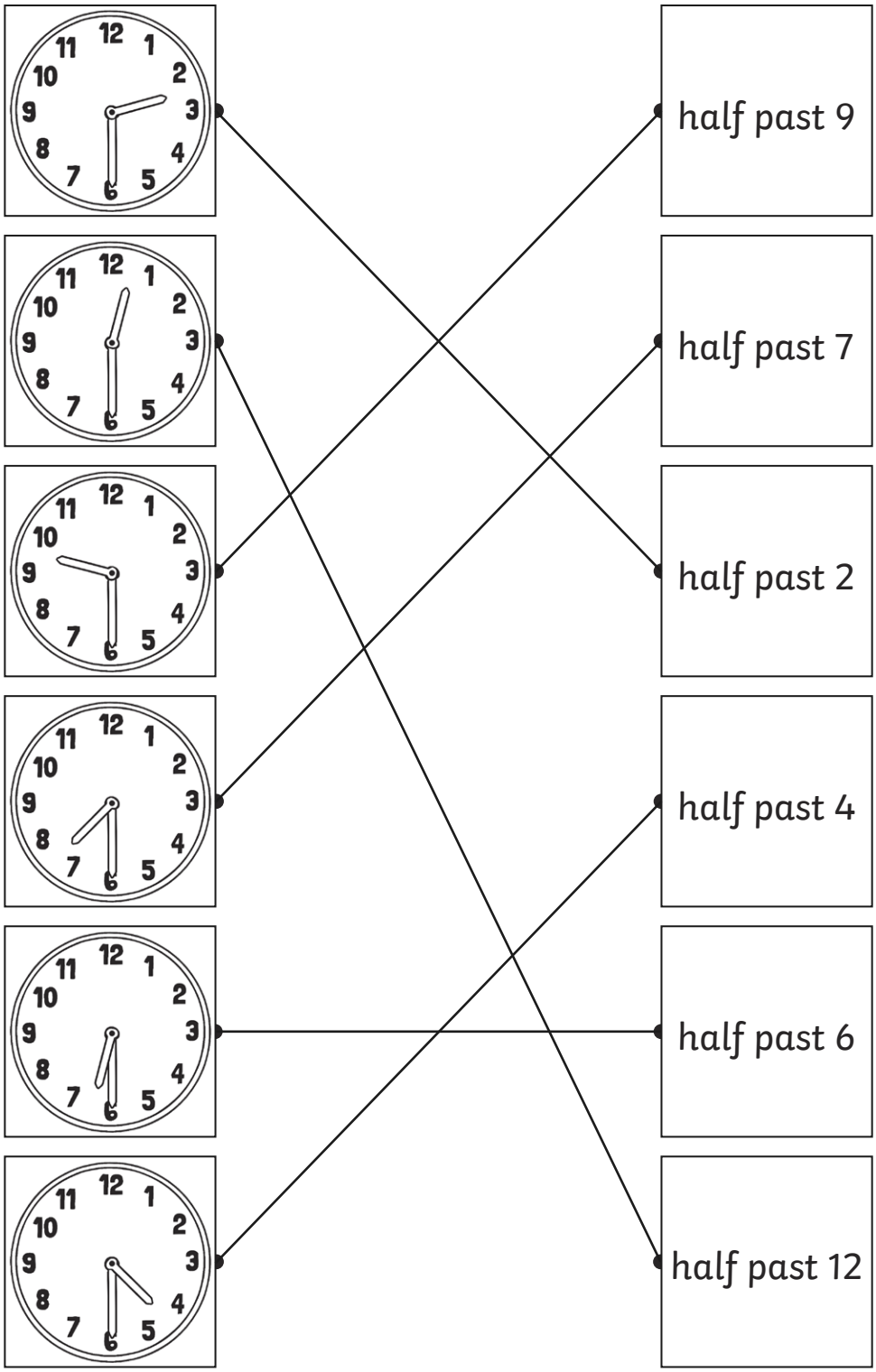

Draw a line to match the times to the correct clocks.