Telling Time to the Hour

I can use a clock to tell the time to the hour.

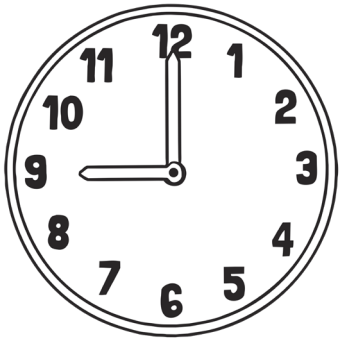
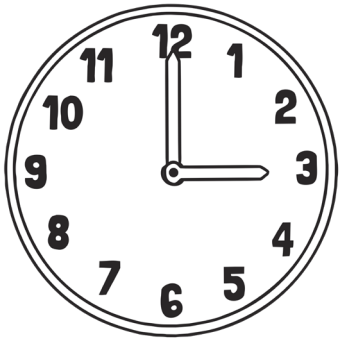
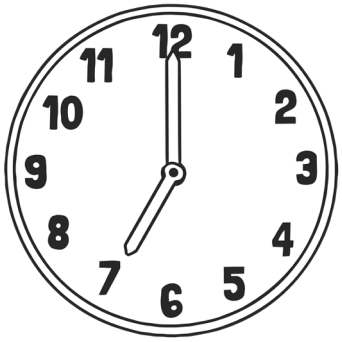
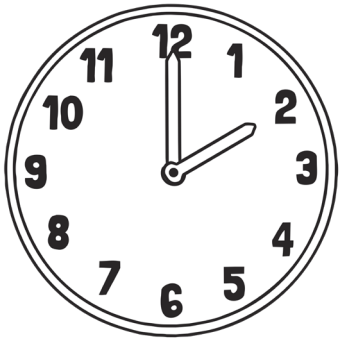

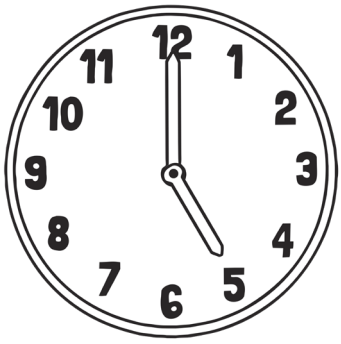
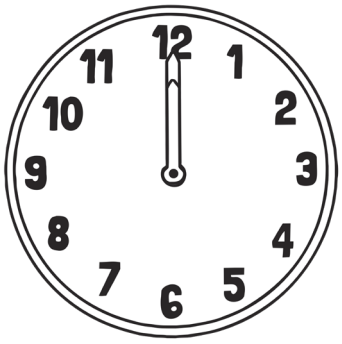
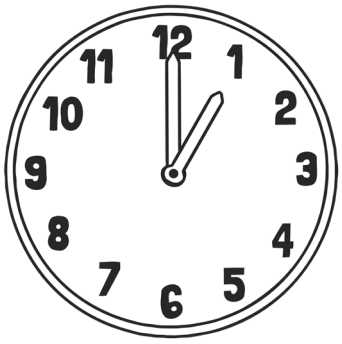
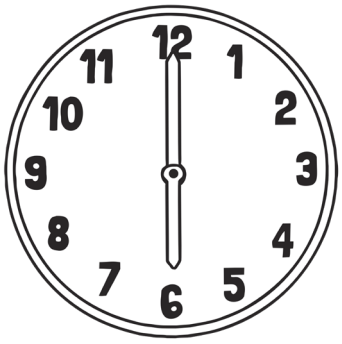

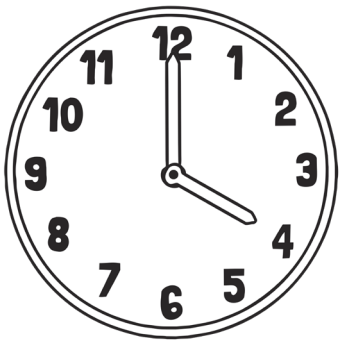
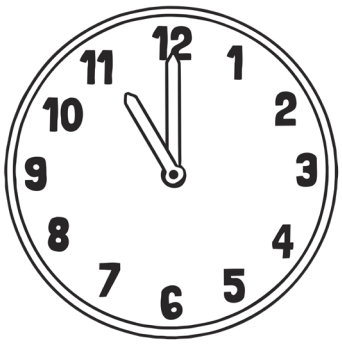
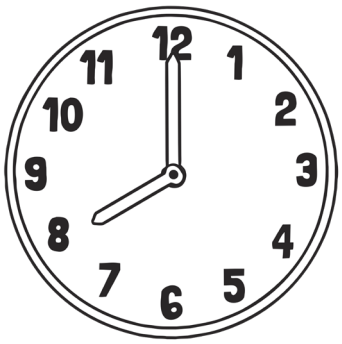
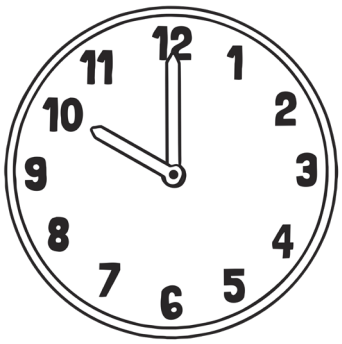

3 o'clock	9 o'clock	5 o'clock	12 o'clock
8 o'clock	10 o'clock	7 o'clock	2 o'clock
4 o'clock	11 o'clock	6 o'clock	1 o'clock

twinkl.com

Telling Time to the Hour **Answers**

I can use a clock to tell the time to the hour.

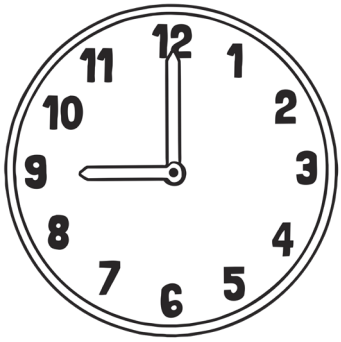

9 o'clock

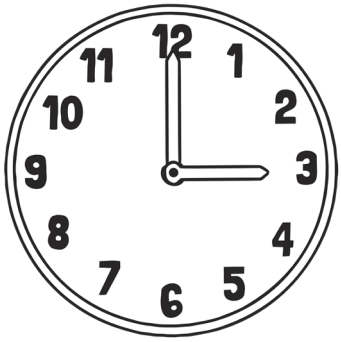

3 o'clock

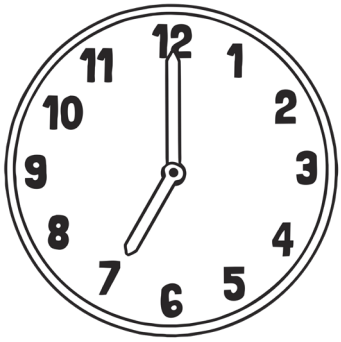

7 o'clock

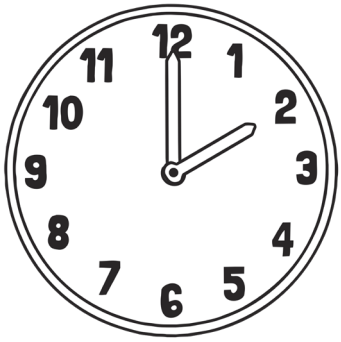

2 o'clock

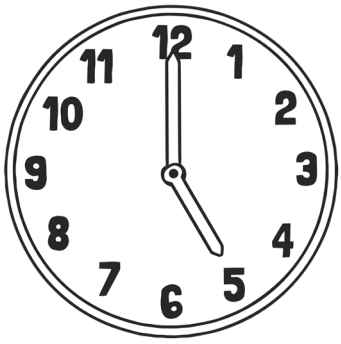

5 o'clock

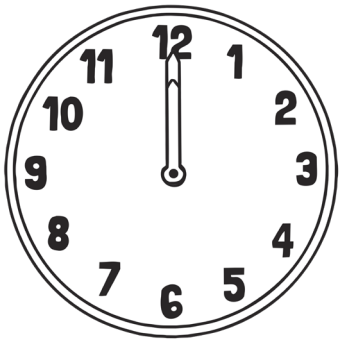

12 o'clock

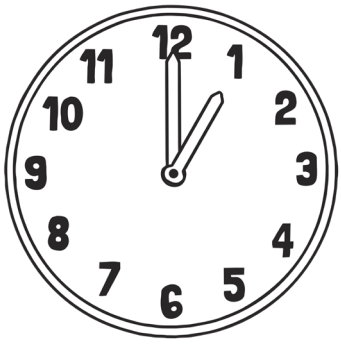

1 o'clock

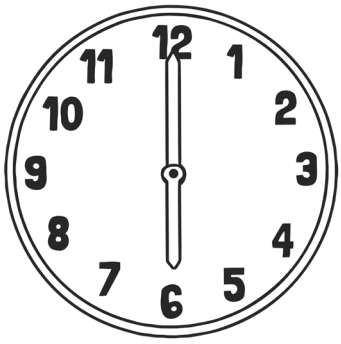

6 o'clock

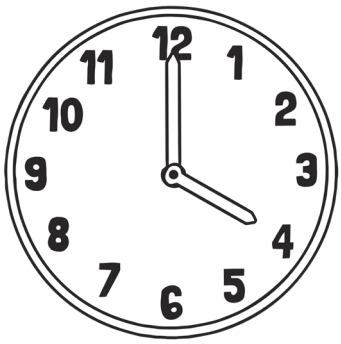

4 o'clock

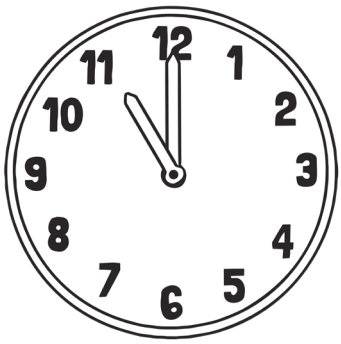

11 o'clock

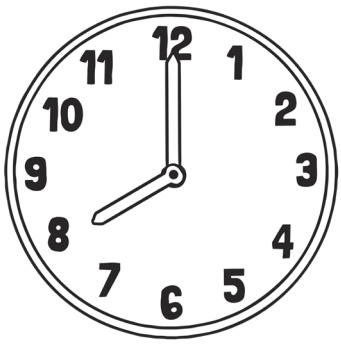

8 o'clock

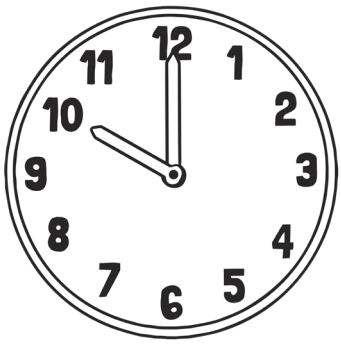

10 o'clock